WORKSHOP CALCULATION & SCIENCE

(NSQF)

(As per Revised Syllabus July 2022)

Marine Engine Fitter

© NIMI NOT TO BE REPUBLISHED

Directorate General of Training

DIRECTORATE GENERAL OF TRAINING
MINISTRY OF SKILL DEVELOPMENT & ENTREPRENEURSHIP
GOVERNMENTOF INDIA

NATIONAL INSTRUCTIONAL MEDIA INSTITUTE, CHENNAI

Post Box No. 3142, CTI Campus, Guindy, Chennai - 600 032

Workshop Calculation & Science

Marine Engine Fitter - 1 Year NSQF

As per Revised Syllabus July 2022

Developed & Published by

National Instructional Media Institute
Post Box No.3142
Guindy, Chennai - 600032
INDIA
Email: chennai-nimi@nic.in
Website: www.nimi.gov.in

Copyright © 2023 National Instructional Media Institute, Chennai

First Edition : January 2023 Copies: 1000

Rs: /-

All rights reserved.

No part of this publication can be reproduced or transmitted in any form or by any means, electronic or mechanical, including photocopy, recording or any information storage and retrieval system, without permission in writing from the National Instructional Media Institute, Chennai.

© NIMI NOT TO BE REPUBLISHED

FOREWORD

The Government of India has set an ambitious target of imparting skills one out of every four Indians, to help them secure jobs as part of the National Skills Development Policy. Industrial Training Institutes (ITIs) play a vital role in this process especially in terms of providing skilled manpower. Keeping this in mind, and for providing the current industry relevant skill training to Trainees, ITI syllabus has been recently updated with the help of comprising various stakeholder's viz. Industries, Entrepreneurs, Academicians and representatives from ITIs.

The National Instructional Media Institute (NIMI), Chennai, has now come up with instructional material to suit the revised curriculum for **Workshop Calculation & Science - Marine Engine Fitter** NSQF (Revised 2022) under CTS will help the trainees to get an international equivalency standard where their skill proficiency and competency will be duly recognized across the globe and this will also increase the scope of recognition of prior learning. NSQF trainees will also get the opportunities to promote life long learning and skill development. I have no doubt that with NSQF the trainers and trainees of ITIs, and all stakeholders will derive maximum benefits from these IMPs and that NIMI's effort will go a long way in improving the quality of Vocational training in the country.

The Executive Director & Staff of NIMI and members of Media Development Committee deserve appreciation for their contribution in bringing out this publication.

Jai Hind

© NIMI
NOT TO BE REPUBLISHED

Ms. TRISHALJIT SETHI,
Additional Secretary / Director General (Training),
Ministry of Skill Development & Entrepreneurship,
Government of India.

New Delhi - 110 001

PREFACE

The National Instructional Media Institute(NIMI) was set up at Chennai, by the Directorate General of Training, Ministry of skill Development and Entrepreneurship, Government of India, with the technical assistance from the Govt of the Federal Republic of Germany with the prime objective of developing and disseminating instructional Material for various trades as per prescribed syllabus and Craftsman Training Programme(CTS) under NSQF levels.

The Instructional materials are developed and produced in the form of Instructional Media Packages (IMPs), consisting of Trade Theory, Trade Practical, Test and Assignment Book, Instructor Guide. The above material will enable to achieve overall improvement in the standard of training in ITIs.

A national multi-skill programme called SKILL INDIA, was launched by the Government of India, through a Gazette Notification from the Ministry of Finance (Dept of Economic Affairs), Govt of India, dated 27th December 2013, with a view to create opportunities, space and scope for the development of talents of Indian Youth, and to develop those sectors under Skill Development.

The emphasis is to skill the Youth in such a manner to enable them to get employment and also improve Entrepreneurship by providing training, support and guidance for all occupation that were of traditional types. The training programme would be in the lines of International level, so that youths of our Country can get employed within the Country or Overseas employment. The **National Skill Qualification Framework (NSQF)**, anchored at the National Skill Development Agency(NSDA), is a Nationally Integrated Education and competency-based framework, to organize all qualifications according to a series of **levels of Knowledge, Skill and Aptitude.** Under NSQF the learner can acquire the Certification for Competency needed at any level through formal, non-formal or informal learning.

The **Workshop Calculation & Science** - Marine Engine Fitter NSQF (Revised 2022) under CTS is one of the book developed by the core group members as per the NSQF syllabus.

The **Workshop Calculation & Science** - Marine Engine Fitter NSQF (Revised 2022) under CTS as per NSQF is the outcome of the collective efforts of experts from Field Institutes of DGT, Champion ITI's for each of the Sectors, and also Media Development Committee **(MDC)** members and Staff of **NIMI.** NIMI wishes that the above material will fulfill to satisfy the long needs of the trainees and instructors and shall help the trainees for their Employability in Vocational Training.

NIMI would like to take this opportunity to convey sincere thanks to all the Members and Media Development Committee (MDC) members.

NOT TO BE REPUBLISHED © NIMI

Chennai - 600 032 **EXECUTIVE DIRECTOR**

ACKNOWLEDGEMENT

The National Instructional Media Institute (NIMI) sincerely acknowledge with thanks the co-operation and contribution of the following Media Developers to bring this IMP for the course **Workshop Calculation & Science - Marine Engine Fitter** as per NSQF Revised 2022.

MEDIA DEVELOPMENT COMMITTEE MEMBERS

Shri. M. Sangara pandian	-	Training Officer (Retd.) CTI, Govt. of India, Guindy, Chennai - 32.
Shri. G. Sathiamoorthy	-	Jr.Training Officer - SG (Retd.) Govt I.T.I, Trichy, DET - Tamilnadu.

NIMI CO-ORDINATORS

Shri. Nirmalya Nath	-	Deputy General Manager, NIMI, Chennai - 32.
Shri. G. Michael Johny	-	Manager, NIMI, Chennai - 32.

NIMI records its appreciation of the **Data Entry, CAD, DTP Operators** for their excellent and devoted services in the process of development of this IMP.

NIMI also acknowledges with thanks, the efforts rendered by all other staff who have contributed for the development of this book.

© NIMI
NOT TO BE REPUBLISHED

INTRODUCTION

The material has been divided into independent learning units, each consisting of a summary of the topic and an assignment part. The summary explains in a clear and easily understandable fashion the essence of the mathematical and scientific principles. This must not be treated as a replacment for the instructor's explanatory information to be imparted to the trainees in the classroom, which certainly will be more elaborate. The book should enable the trainees in grasping the essentials from the elaboration made by the instructor and will help them to solve independently the assignments of the respective chapters. It will also help them to solve the various problems, they may come across on the shop floor while doing their practical exercises.

The assignments are presented through 'Graphics' to ensure communications amongst the trainees. It also assists the trainees to determine the right approach to solve the problems. The required relevent data to solve the problems are provided adjacent to the graphics either by means of symbols or by means of words. The description of the symbols indicated in the problems has its reference in the relevant summaries.

At the end of the exercise wherever necessary assignments, problems are included for further practice.

Time allotment:

Duration of 1 Year : 30 Hrs

Time allotment for each title of exercises has been given below. **Workshop Calculation & Science - Marine Engine Fitter** NSQF Revised Syllabus 2022.

S.No	Title	Exercise No.	Time in Hrs
1	Unit, Fractions	1.1.01 - 1.1.07	4
2	Square root, Ratio and Proportions, Percentage	1.2.08 - 1.2.14	6
3	Material Science	1.3.15 - 1.3.19	6
4	Mass, Weight, Volume and Density	1.4.20 & 1.4.21	4
5	Heat & Temperature and Pressure	1.5.22 & 1.5.27	6
6	Basic Electricity	1.6.28	2
7	Trigonometry	1.7.29 - 1.7.31	2
		Total	**30 Hrs**

© NIMI NOT TO BE REPUBLISHED

LEARNING / ASSESSABLE OUTCOME

On completion of this book you shall be able to

- **Demonstrate basic mathematical concept and principles to perform practical operations.**
- **Understand and explain basic science in the field of study.**

CONTENTS

Exercise No.	Title of the Exercise	Page No.
	Unit, Fractions	
1.1.01	Unit, Fractions - Classification of unit system	1
1.1.02	Unit, Fractions - Fundamental and Derived units F.P.S, C.G.S, M.K.S and SI units	2
1.1.03	Unit, Fractions - Measurement units and conversion	3
1.1.04	Unit, Fractions - Factors, HCF, LCM and problems	8
1.1.05	Unit, Fractions - Fractions - Addition, substraction, multiplication & division	9
1.1.06	Unit, Fractions - Decimal fractions - Addition, subtraction, multiplication & division	12
1.1.07	Unit, Fractions - Solving problems by using calculator	15
	Square root, Ratio and Proportions, Percentage	
1.2.08	Square root, Ratio and Proportions, Percentage - Square and square root	19
1.2.09	Square root, Ratio and Proportions, Percentage - Simple problems using calculator	20
1.2.10	Square root, Ratio and Proportions, Percentage - Applications of pythagoras theorem and related problems	21
1.2.11	Square root, Ratio and Proportions, Percentage - Ratio and proportion	23
1.2.12	Square root, Ratio and Proportions, Percentage - Ratio and proportion - Direct and indirect proportions	25
1.2.13	Square root, Ratio and Proportions, Percentage - Percentage	28
1.2.14	Square root, Ratio and Proportions, Percentage - Changing percentage to decimal and fraction	30
	Material Science	
1.3.15	Material science - Types of metal, types of ferrous and non ferrous metals	31
1.3.16	Material science - Physical and mechanical properties of metals	33
1.3.17	Material science - Introduction of iron and cast iron	36
1.3.18	Material science - Difference between iron & steel, alloy steel and carbon steel	39
1.3.19	Material science - Properties and uses of rubber and insulating materials	41
	Mass, Weight, Volume and Density	
1.4.20	Mass, Weight, Volume and Density - Mass, volume, density, weight and specific gravity	43
1.4.21	Mass, Weight, Volume and Density - Related problems for mass, volume, density, weight and specific gravity	45

© NIMI NOT TO BE REPUBLISHED

Exercise No.	Title of the Exercise	Page No.
	Heat & Temperature and Pressure	
1.5.22	Heat & Temperature and Pressure - Concept of heat and temperature, effects of heat, difference between heat and temperature, boiling point & melting point of different metals and non-metals	49
1.5.23	Heat & Temperature and Pressure - Transmission of heat - Conduction, convection and radiation	51
1.5.24	Heat & Temperature and Pressure - Co-efficient of linear expansion and related problems with assignments	52
1.5.25	Heat & Temperature and Pressure - Problem of heat loss and heat gain with assignments	54
1.5.26	Heat & Temperature and Pressure - Thermal conductivity and insulators	57
1.5.27	Heat & Temperature and Pressure - Concept of pressure - Units of pressure, gauge pressure and gauges used for measuring pressure	59
	Basic Electricity	
1.6.28	Basic electricity - Introduction and uses of electricity, electric current AC,DC their comparison, voltage, resistance and their units	65
	Trigonometry	
1.7.29	Trigonometry - Measurement of angles	69
1.7.30	Trigonometry - Trigonometrical ratios	71
1.7.31	Trigonometry - Trigonometrical tables	74

© NIMI NOT TO BE REPUBLISHED

SYLLABUS

1 Year

Workshop Calculation & Science - Marine Engine Fitter
Revised syllabus July 2022 under CTS

S.No.	Title	Time in Hrs
I	**Unit, Fractions** 1 Classification of Unit System 2 Fundamental and Derived Units F.P.S, C.G.S, M.K.S and SI Units 3 Measurement Units and Conversion 4 Factors, HCF, LCM and Problems 5 Fractions – Addition, Subtraction, Multiplication & Division 6 Decimal Fractions – Addition, Subtraction, Multiplication & Division 7 Solving Problems by using calculator	4
II	**Square root, Ratio and Proportions, Percentage** 1 Square and Square Root 2 Simple problems using calculator 3 Applications of Pythagoras Theorem and related problems 4 Ratio and Proportion 5 Ratio and Proportion - Direct and Indirect proportions 6 Percentage 7 Percentage - Changing percentage to decimal and fraction	6
III	**Material Science** 1 Types of metal, types of ferrous and non ferrous metals 2 Physical and Mechanical Properties of metals 3 Introduction of iron and cast iron 4 Difference between iron & steel, alloy steel and carbon steel 5 Properties and uses of rubber and insulating materials	6
IV	**Mass, Weight, Volume, and Density** 1 Mass, volume, density, weight and specific gravity 2 Related problems for mass, volume, density, weight and specific gravity	4

© NIMI NOT TO BE REPUBLISHED

S.No.	Title	Time in Hrs
V	**Heat & Temperature and Pressure** 1 Concept of heat and temperature, effects of heat, difference between heat and temperature, boiling point & melting point of different metals and non-metals 2 Transmission of heat - Conduction, convection and radiation 3 Co-efficient of linear expansion and related problems with assignments 4 Problem of Heat loss and heat gain with assignments 5 Thermal conductivity and insulators 6 Concept of pressure - Units of pressure, gauge pressure and gauges used for measuring pressure	6
VI	**Basic Electricity** 1 Introduction and uses of electricity, electric current AC, DC their comparison, voltage, resistance and their units	2
VII	**Trigonometry** 1 Measurement of angles 2 Trigonometrical ratios 3 Trigonometrical tables	2
	Total	**30**

© NIMI
NOT TO BE REPUBLISHED

Unit, Fractions - Classification of unit system

Necessity

All physical quantities are to be measured in terms of standard quantities.

Unit

A unit is defined as a standard or fixed quantity of one kind used to measure other quantities of the same kind.

Classification

Fundamental units and derived units are the two classifications.

Fundamental units

Units of basic quantities of length, mass and time.

Derived units

Units which are derived from basic units and bear a constant relationship with the fundamental units.E.g. area, volume, pressure, force etc.

Systems of units

- F.P.S system is the British system in which the basic units of length, mass and time are foot, pound and second respectively.
- C.G.S system is the metric system in which the basic units of length, mass and time are centimeter, gram and seconds respectively.
- M.K.S system is another metric system in which the basic units of length, mass and time are metre, kilogram and second respectively.
- S.I. units are referred to as Systems International units which is again of metric and the basic units, their names and symbols are as follows.

Fundamental units and derived units are the two classifications of units.

Length, mass and time are the fundamental units in all the systems (i.e) F.P.S, C.G.S, M.K.S and S.I. systems.

Example

Length: What is the length of copper wire in the roll , if the roll of copper wire weighs 8kg, the dia of wire is 0.9cm and the density is 8.9 gm/cm^3?

Solution

mass of copper wire in the roll = 8kg (or)8000grams
Dia of copper wire in the roll = 0.9cm
Density of copper wire = 8.9 gm/cm^3

Area of cross section of copper wire

$$= \frac{\pi d^2}{4} = \frac{\pi \times (0.9^2)}{4} = 0.636 cm^2$$

Volume of copper wire

$$= \frac{\text{Mass of copper wire}}{\text{Density of copper wire}} = \frac{8000\text{grams}}{8.9\ \text{gm/cm}^3} = 898.88\text{cm}^3$$

Length of copper wire

$$= \frac{\text{Volume of copper wire}}{\text{Area of cross section of copper wire}} = \frac{898.88\text{cm}^3}{0.636\text{cm}^2}$$

$$= 1413.33 \text{ cm}$$

Length of copper wire =1413cm.

Time: The S.I. unit of time, the second, is another base units of S.I., it is defined as the time interval occupied by a number of cycles of radiation from the calcium atom. The second is the same quantity in the S.I. in the British and in the U.S. systems of units.

Fundamental units of F.P.S, C.G.S, M.K.S and S.I

S.No.	Basic quantity	British units		Metric units				International units	
		F.P.S	Symbol	C.G.S	Symbol	M.K.S	Symbol	S.I Units	Symbol
1	Length	Foot	ft	Centimetre	cm	Metre	m	Metre	m
2	Mass	Pound	lb	Gram	g	Kilogram	kg	Kilogram	Kg
3	Time	Second	s	Second	s	Second	s	Second	s
4	Current	Ampere	A	Ampere	A	Ampere	A	Ampere	A
5	Temperature	Fahrenheit	°F	Centigrade	°C	Centigrade	°C	Kelvin	K
6	Light intensity	Candela	Cd	Candela	Cd	Candela	Cd	Candela	Cd

© TIMI NOT TO BE REPUBLISHED

Unit, Fractions - Fundamental and Derived units F.P.S, C.G.S, M.K.S and SI units

Derived units of F.P.S, C.G.S, M.K.S and SI system

S.No	Physical quantity	British units		Metric units				International units	
		FPS	Symbol	CGS	Symbol	MKS	Symbol	SI Units	Symbol
1	Area	Square foot	ft^2	Square centimetre	cm^2	Square metre	m^2	Square metre	m^2
2	Volume	Cubic foot	ft^3	Cubic centimetre	cm^3	Cubic metre	m^3	Cubic metre	m^3
3	Density	Pound per cubic foot	lb/ft^3	Gram per cubic centimetre	g/cm^3	Kilogram per cubic metre	kg/m^3	Kilogram per cubic metre	Kg/m^3
4	Speed	Foot per second	ft/s	Centimetre per second	cm/sec	Metre per second	m/sec	Metre per second	m/sec
5	Velocity (linear)	Foot per second	ft/s	Centimetre per second	cm/sec	Metre per second	m/sec	Metre per second	m/sec
6	Acceleration	Foot per square second	ft/s^2	Centimetre per square second	cm/sec^2	Metre per square second	m/sec^2	Metre per square second	m/sec^2
7	Retardation	Foot per square Second	ft/s^2	Centimetre per square second	cm/sec^2	Metre per square second	m/sec^2	Metre square second	m/sec^2
8	Angular velocity	Degree per second	Deg/sec	Radian per second	rad/sec	Radian per second	rad/sec	Radian per second	rad/sec
9	Mass	Pound (slug)	lb	Gram	g	Kilogram	kg	Kilogram	kg
10	Weight	Pound	lb	Gram	g	Kilogram weight	kg	Newton	N
11	Force	Pounds	lbf	dyne	dyn	Kilogram force	kgf	Newton	$N(kgm/sec^2)$
12	Power	Foot pound per second	ft.lb/sec	Gram.centimetre/sec	g.cm/ sec	kilogram metre per second	kg.m/ sec	-	-
		Horse power	hp	Erg per second		watt	W	watt	W(J/sec)
13	Pressure, Stress	Pound per square inch	lb/in^2	Gram per square centimetre	g/cm^2	Kilogram per square metre	kg/m^2	Newton per square metre	N/m^2
14	Energy, Work	Foot.pound	ft.lb	Gram centimetre	g.cm	Kilogram metre	kg.m	joule	J(Nm)
15	Heat	British thermal unit	BTU	calorie	Cal	joule	J	joule	J(Nm)
16	Torque	Pound force foot	lbf.ft	Newton millimetre	N mm	Kilogram metre	kg.m	Newton metre	Nm
17	Temperature	Degree Fahrenheit	°F	Degree Centigrade	°C	Kelvin	K	Kelvin	K

NOT TO BE REPUBLISHED © NIMI

Unit, Fractions - Measurement units and conversion

Units and abbreviations

Quantity	Units	Abbreviation of unit
Calorific value	kilojoules per kilogram	kJ/kg
Specific fuel consumption	kilogram per hour per newton	kg/hr/N
Length	millimetre, metre, kilometre	mm, m, km
Mass	kilogram, gram	kg, g
Time	seconds, minutes, hours	s, min, h
Speed	centimetre per second, metre per second kilometre per hour, miles per hour	cm/s, m/s km/h, mph
Acceleration	metre-per-square second	m/s^2
Force	newtons, kilonewtons	N,kN
Moment	newton-metres	Nm
Work	joules	J
Power	horsepower, watts, kilowatts	Hp, W, kW
Pressure	newton per square metre kilonewton per square metre	N/m^2 kN/m^2
Angle	radian	rad
Angular speed	radians per second radians-per-square second revolutions per minute revolutions per second	rad/s rad/s^2 Rpm rev/s

Decimal multiples and parts of unit

Decimal power	Value	Prefixes	Symbol	Stands for
10^{12}	1000000000000	tera	T	billion times
10^{9}	1000000000	giga	G	thousand millintimes
10^{6}	1000000	mega	M	million times
10^{3}	1000	kilo	K	thousand times
10^{2}	100	hecto	h	hundred times
10^{1}	10	deca	da	ten times
10^{-1}	0.1	deci	d	tenth
10^{-2}	0.01	centi	c	hundredth
10^{-3}	0.001	milli	m	thousandth
10^{-6}	0.000001	micro	µ	millionth
10^{-9}	0.000000001	nano	n	thousand millionth
10^{-12}	0.000000000001	pico	p	billionth

© NIMI NOT TO BE REPUBLISHED

SI units and the British units:

Quantity	SI unit → British unit	British unit → SI unit
Length	1 m = 3.281 ft 1 km = 0.621 mile	1 ft = 0.3048 m 1 mile = 1.609 km
Speed	1 m/s = 3.281 ft/s 1 km/h = 0.621 mph	1 ft/s = 0.305 m/s 1 mph = 1.61 km/h
Acceleration	1 m/s^2 = 3.281 ft/s^2	1 ft/s^2 = 0.305 m/s^2
Mass	1 kg = 2.205 lb	1 lb = 0.454 kg
Force	1 N = 0.225 lbf 1 MN	1 lbf = 4.448 N 1 million newtons
Torque	1 Nm = 0.738 lbf ft	1 lbf ft = 1.355 Nm
Pressure	1 N/m^2 = 0.000145 lbf/in^2 1 Pa = 1 N/m^2 1 bar = 14.5038 lbf/in^2	1 lbf/in^2 = 6.896 kN/m^2 1 lbf/in^2 = 6.895 kN/m^2
Energy, work	1 J = 0.738 ft lbf 1 J = 0.239 calorie 1 kJ = 0.948 BTU (1 therm = 100 000 BTU) 1 kJ = 0.526 CHU	1 ft lbf = 1.355 J 1 calorie = 4.186 J 1 BTU = 1.055 kJ 1 CHU = 1.9 kJ
Power	1 kW = 1.34 hp	1 hp = 0.7457 kW
Fuel consumption	1km/L = 2.82 mile/gallon	1 mpg = 0.354 km/L
Specific fuel consumption	1 kg/kWh = 1.65 lb/bhp h 1 litre/kWh=1.575 pt/bhp h	1 lb/bhp h = 0.606 kg/kWh 1 pt/bhp h = 0.631 litre/kWh
Calorific value	1 kJ/kg = 0.43 BTU/lb 1 kJ/kg = 0.239 CHU/lb	1 BTU/lb = 2.326 kJ/kg 1 CHU/lb = 4.188 kJ/kg

© NIMI NOT TO BE REPUBLISHED

Prefixes for decimal multiples and submultiples

Use		
1 Megapascal	= 1 MPa	= 1000000 Pa
1 Kilowatt	= 1 kW	= 1000 W
1 Hectolitre	= 1 hL	= 100 L
Decanewton	= 1 daN	= 10 N
Decimetre	= 1 dm	= 0.1 m
1 Centimetre	= 1 cm	= 0.01 m
1 Millimetre	= 1 mm	= 0.001 m
1 Micrometre	= 1 um	= 0.000001 m

Conversion factors

1 inch	=	25.4 mm
1 mm	=	0.03937 inch
1 metre	=	39.37 inch
1 micron	=	0.00003937"
1 kilometre	=	0.621 miles
1 pound	=	453.6 g
1 kg	=	2.205 lbs
1 metric ton	=	0.98 ton

Units of physical quantities

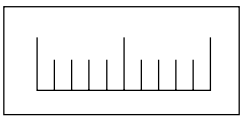

UNITS OF LENGTH

Units of length

Micron	1 μ	=	0.001 mm
Millimetre	1 mm	=	1000 μ
Centimetre	1 cm	=	10 mm
Decimetre	1 dm	=	10 cm
Metre	1 m	=	10 dm
Kilometre	1 km	=	1000 m
Inch	1"	=	25.4 mm
Foot	1"	=	0.305 m
Yard	1 Yd	=	0.914 m
Nautical mile	1 NM	=	1852 m
Geographical mile	1	=	1855.4 m

Units of area

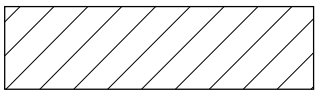

UNITS OF AREA

Square millimetre	1 mm^2	
Square centimetre	1 cm^2	= 100 mm^2
Square decimetre	1 dm^2	= 100 cm^2
Square metre	1 m^2	= 100 dm^2
Are	1 a	= 100 m^2
Hectare	1 ha	= 100 a
Square kilometre	1 km^2	= 100 ha
Square inch	1 sq.in	= 6.45 cm^2
Square foot	1 sq.ft	= 0.093 m^2
Square yard	1 sq.yd	= 0.84 m^2
Square metre	1 m^2	= 10.76 ft^2
Acre	1	= 40.5 a

1 Acre = 100 cent

1 Cent = 436 Sq. ft.
1 Ground = 2400 Sq.ft.

1 Hectare = 2.47 acres

1 acre = 0.4047 Hectare

1 Hectare = 10000 sq. metre

Units of weight

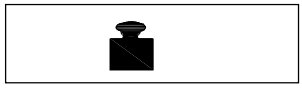

UNITS OF WEIGHT

Milligram - force	1 mgf	
Gram-force	1 gf	1000 mgf
Kilogram-force	1 kgf	= 1000 gf
Tonne	1 t	= 1000 kgf
Ounce	1	= 28.35 gf
Pound	1 lbs	= 0.454 kgf
Long ton	1	= 1016 kgf
Short ton	1	= 907 kgf

© NIMI NOT TO BE REPUBLISHED

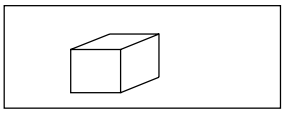

UNITS OF VOLUME AND CAPACITY

Units of volume and capacity

Cubic millimetre	1 mm^3	
Cubic centimetre	1 cm^3	= 1000 mm^3
Cubic decimetre	1 dm^3	= 1000 cm^3
Cubic metre	1 m^3	= 1000 dm^3
Litre	1 l	= 1 dm^3
Hectolitre	1 hl	= 100 l
Cubic inch	1 cu. in	= 16.387 cm^3
Cubic foot	1 cu. ft	= 28317 cm^3
Gallon (British)	1 gal	= 4.54 l
1cubic metre	1 m^3	= 1000 litres
1000 Cu.cm	1000 cm^3	= 1 litre
1 cubic foot	1 ft^3	= 6.25 Gallon
1 litre	1lt	= 0.22 Gallon

Circular unit

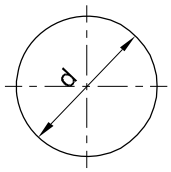

CIRCULAR OF UNIT

Radian

Relationship between Radian and Degree

1 Radian $= \frac{180^\circ}{\pi}$

$180^0 = \pi$ Radian;

1 Degree $= \frac{\pi}{180}$ Radian

Work

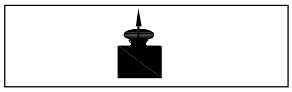

WORK

Kilogram-force	1 kgfm	= 9.80665 J
Metre	1 kgfm	= 9.80665 Ws
Joule	1 J	= 1 Nm
Watt-second	1 Ws	= 0.102 kgfm
Kilowatt hour	1 kWh	= 3.6 x 10^6 J
		= 859.8456 $kcal_{IT}$
I.T.Kilocalorie	1 $kcal_{IT}$	= 426.kgfm

Power

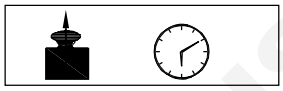

POWER

Kilogram-force metre/second

1 kgfm/s	= 9.80665 W
Kilowatt	1 kW = 1000 W = 1000 J/s
	= 102 kgfm/s (approx.)
Metric horse power	1 HP = 75 kgfm/s
	= 0.736 kW
1 Calorie	= 4.187J

I.T.Kilocalorie/hour = 1 $kcal_{IT/h}$ = 1.163 W

Pressure

Pascal	1 Pa	= 1 N/m^2	1 atm	= 101325 Pa
Bar	1 bar = 10N/cm^2	= 100000 Pa–Torr	1 torr	$= \frac{101325}{760} \approx 133.32$ pa
Atmosphere	1 atm	= 1 kgf/cm^2	1 kgf/cm^2 = 735.6 mm of mercury	

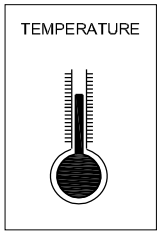

TEMPERATURE

Scale	Freezing point	Boiling point
Centigrade (°C)	0°C	100°C
Fahrenheit (°F)	32°F	212°F
Kelvin (K)	273K	373K
Reaumur (°R)	0°R	80°R

$$\frac{°R}{80} = \frac{°C}{100} = \frac{K-273}{100} = \frac{°F-32}{180}$$

© NIMI NOT TO BE REPUBLISHED

FORCE

Force	In C.G.S. System : Force (Dyne)	= Mass (gm)XAcceleration (cm/sec^2)
	In F.P.S. System : Force (Poundal)	= Mass (lb) X Acceleration (ft./sec^2)
	In M.K.S System : Force (Newton)	= Mass (Kg) x Acceleration (mtr./sec^2)
	1 Dyne	= 1 gm x1 cm/sec^2
	1 Poundal	= 1 lb x 1 ft/sec^2
	1 Newton	= 1 kg x 1 mtr/sec^2 = 10^5 dynes
	1gm weight	= 981 Dynes
	1 lb weight	= 32 Poundals
	1 kg weight	= 9.81 Newtons

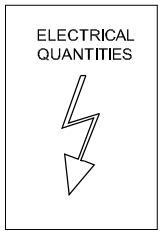

ELECTRICAL QUANTITIES

V	Electric potential	V	Volt	V(W/A)
E	Electromotive force	V	Volt	V(W/A)
I	Electric current	A	Ampere	A
R	Electric resistance	Ω	Ohm	Ω (V/A)
e	Specific resistance	Ω m	Ohm metre	Vm/A
G	Conductance	Ω^{-1}	Siemens	S

Assignment - Answer the following question.

1 Convert 320 kilometres into miles _____

2 Convert 16 tons into kilograms _____

3 Convert 40 inches into centimetres _____

4 Convert 8 metres into feet _____

5 Convert 2.5 gallons into litres _____

6 Convert 5 litres into gallons _____

7 120°C = _____ °F.

8 Expand the abbreviations of the following

a N/m^2

b RPM

9 Convert the following S.I. units as required.

a Length

i 3.4 m = _____ mm

ii 10.2 km = _____ mile

b Mass

i 650 g = _____ kg

ii 120 mg = _____ g

c Force

i 1.2 N = _____ kg

ii 25 kg = _____ N

d Work, energy, amount of heat

i 120 KJ = _____ J

ii 300 wh = _____ kwh

e Power

i 0.2 kW = _____ W

ii 350 W = _____ kW

f Convert as required.

i 5 N = _____ KN

© NIMI NOT TO BE REPUBLISHED

Unit, Fractions - Factors, HCF, LCM and problems

Prime Numbers and whole Numbers

Factor

A factor is a small number which divides exactly into a bigger number.e.g.

To find the factors of 24, 72, 100 numbers

24 = 2 x 2 x 2 x 3

72 = 2 x 2 x 2 x 3 x 3

100 = 2 x 2 x 5 x 5

The numbers 2,3,5 are called factors.

Definition of a prime factor

Prime factor is a number which divides a prime number into factors.e.g.

57 = 3 x 19

The numbers 3 and 19 are prime factors.

They are called as such, since 3 & 19 also belong to prime number category.

Definition of H.C.F

The Highest Common Factor

The H.C.F of a given group of numbers is the highest number which will exactly divide all the numbers of that group.e.g.

To find the H.C.F of the numbers 24, 72, 100

24 = 2 x 2 x 2 x 3

72 = 2 x 2 x 2 x 3 x 3

100 = 2 x 2 x 5 x 5

The factors common to all the three numbers are

2 x 2 = 4. So HCF = 4.

Definition of L.C.M

Lowest common multiple

The lowest common multiple of a group of numbers is the smallest number that will contain each number of the given group without a remainder.e.g.

- Factorise the following numbers

  7,17,20,66,128

  7,17 - These two belong to Prime numbers. Hence no factor except unity and itself.

2	20
2	10
	5

Factors of 20 = 2 x 2 x 5

2	66
3	33
	11

Factors of 66 = 2 x 3 x 11

2	128
2	64
2	32
2	16
2	8
2	4
	2

Factors of 128 = 2 x 2 x 2 x 2 x 2 x 2 x 2

- Select prime numbers from 3 to 29

  3,5,7,11,13,17,19,23,29

- Find the HCF of the following group of numbers HCF of 78, 128, 196

2	78
3	39
	13

78 = 2 x 3 x 13

2	128
2	64
2	32
2	16
2	8
2	4
	2

128 = 2 x 2 x 2 x 2 x 2 x 2 x 2

2	196
2	98
	49

196 = 2 x 2 x 49

HCF = 2

- Find LCM of 84,92,76

LCM =

2	84, 92, 76
2	42, 46, 38
3	21, 23, 19
	7, 23, 19

LCM = 2 x 2 x 3 x 7 x 23 x 19 = 36708

- To find out the LCM of 36, 108, 60

2	36, 108, 60
2	18, 54, 30
3	9, 27, 15
3	3, 9, 5
	1, 3, 5

LCM of the number

36, 108, 60 = 2 x 2 x 3 x 3 x 3 x 5 = 540

The necessity of finding LCM and HCF arises in subtraction and addition of fractions.

© NIMI NOT TO BE REPUBLISHED

Unit, Fractions - Fractions - Addition, subtraction, multiplication & division

Description

A minimal quantity that is not a whole number. For e.g. .

$\frac{1}{5}$ a vulgur fraction consists of a numerator and denominator.

Numerator/Denominator

The number above the line in a vulgar fraction showing how many of the parts indicated by the denominator are taken is the numerator. The total number of parts into which the whole quantity is divided and written below the line in a vulgar fraction is the denominator. e.g.

$\frac{1}{4}, \frac{3}{4}, \frac{7}{12}$

1,3,7 - numerators 4,12 - denominators

Fraction: Concept

Every number can be represented as a fraction.e.g.

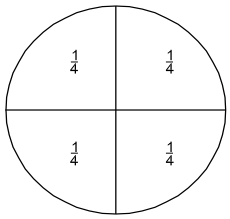

Fig 1

$1\frac{1}{4} = \frac{5}{4}$, A full number can be represented as an apparent fraction.e.g. (Fig 1)

WSNME110511

Fraction: Value

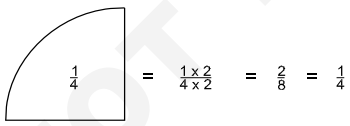

Fig 2

The value of a fraction remains the same if the numerator and denominator of the fraction are multiplied or divided by the same number.(Fig 2)

WSNME110512

Multiplication

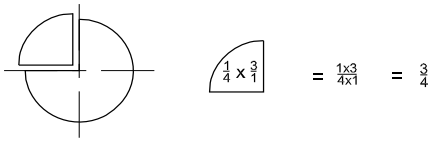

Fig 3

When fractions are to be multiplied, multiply all the numerators to get the numerator of the product and multiply all the denominators to form the denominator of the product. (Fig 3)

WSNME110513

Division

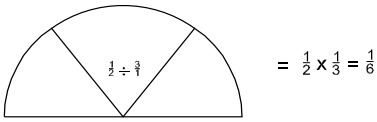

Fig 4

When a fraction is divided by another fraction the dividend is multiplied by the reciprocal of the divisor. (Fig 4)

WSNME110514

Addition and Subtraction

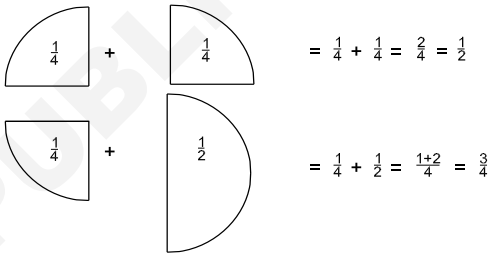

Fig 5

The denominators of the fractions should be the same when adding or subtracting the fractions. Unequal denominators must first be formed into a common denominator. It is the lowest common denominator and it is equal to the product of the most common prime numbers of the denominators of the fractions in question.(Fig 5)

WSNME110515

Examples

- Multiply $\frac{3}{4}$ by $\frac{2}{3}$,

$$\frac{3}{4} \times \frac{2}{3} = \frac{6}{12} = \frac{1}{2}$$

- Divide $\frac{3}{8}$ by $\frac{3}{4}$,

$$\frac{3}{8} \div \frac{3}{4} = \frac{3}{8} \text{x} \frac{4}{3} = \frac{1}{2}$$

- Add $\frac{3}{4}$ and $\frac{2}{3}$,

$$\frac{3}{4} + \frac{2}{3} = \frac{9}{12} + \frac{8}{12} = \frac{17}{12} = 1\frac{5}{12}$$

- sub $\frac{7}{16}$ from $\frac{17}{32}$

$$\frac{17}{32} - \frac{7}{16} = \frac{17}{32} - \frac{14}{32} = \frac{(17-14)}{32} = \frac{3}{32}$$

© NIMI NOT TO BE REPUBLISHED

Types of fractions

- Proper fractions are less than unity. Improper fractions have their numerators greater than the denominators.
- A mixed number has a full number and a fraction.

Addition of fraction

Add $\frac{1}{2}+\frac{1}{8}+\frac{5}{12}$

To add these fractions we have to find out L.C.M of denominators 2,8,12.

Find L.C.M of 2,8,12

Step 1 L.C.M

2	2,8,12
2	1,4,6
	1,2,3

Factors are 2,2,2,3

Hence L.C.M = 2 x 2 x 2 x 3 = 24

Step 2

$$\frac{1}{2}+\frac{1}{8}+\frac{5}{12}=\frac{12}{24}+\frac{3}{24}+\frac{10}{24}$$

$$=\frac{12+3+10}{24}=\frac{25}{24}=1\frac{1}{24}.$$

Subtraction of fraction

subtract $9\frac{15}{32}$ from $17\frac{9}{16}$ or $(17\frac{9}{16}-9\frac{15}{32})$

Step 1: Subtract whole number first 17 - 9 = 8

Step 2: L.C.M of 16,32 = 32

Since number 16 divides the number 32

Subtracting fractions = $\frac{3}{32}$

Adding with whole number from Step 1

we get $8+\frac{3}{32}=8\frac{3}{32}$

Common fractions

Problems with plus and minus sign

Example

solve $3\frac{3}{4}+6\frac{7}{8}-4\frac{5}{16}-\frac{9}{32}$

Rule to be followed

1 Add all whole numbers

2 add all + Numbers

3 Add all - Numbers

4 Find L.C.M of all denominators

Solution

Step 1: Add whole numbers = 3 + 6 - 4 = 5

Step 2: Add fractions = $\frac{3}{4}+\frac{7}{8}-\frac{5}{16}-\frac{9}{32}$

L.C.M of 4,8,16,32 is 32

$$\frac{24+28-10-9}{32}$$

$$=\frac{52-19}{32}$$

$$=\frac{33}{32}=1\frac{1}{32}$$

Step 3: Adding again with the whole number

we get $5+1\frac{3}{32}=6\frac{3}{32}$

Examples

Common fractions

- Multiply

a $\frac{3}{8}$ by $\frac{4}{7}=\frac{3}{8}\text{x}\frac{4}{7}=\frac{3}{14}$ b $\frac{2}{3}\text{x}\frac{3}{4}\text{x}\frac{5}{8}=\frac{5}{16}$

- Division

a $\frac{5}{16}\div\frac{5}{32}=\frac{5}{16}\text{x}\frac{32}{5}=2$

b $4\frac{2}{3}\div3\frac{1}{7}=\frac{14}{3}\div\frac{22}{7}=\frac{14}{3}\text{x}\frac{7}{22}=\frac{49}{33}=1\frac{16}{33}$

- Addition

$$\frac{1}{2}+\frac{1}{4}+\frac{1}{8}$$

L..C.M $=2,4,8=8$

$$\frac{1}{2}+\frac{1}{4}+\frac{1}{8}=\frac{4+2+1}{8}=\frac{7}{8}$$

- Subtraction

$$5\frac{1}{4}-3\frac{3}{4}=5-3+\frac{1}{4}-\frac{3}{4}$$

$$=2+\frac{1}{4}-\frac{3}{4}=2\frac{1}{4}-\frac{3}{4}$$

$$=\frac{9}{4}-\frac{3}{4}=\frac{9-3}{4}$$

$$=\frac{6}{4}=\frac{3}{2}=1\frac{1}{2}$$

© NIMI NOT TO BE REPUBLISHED

Assignment

1 Convert the following into improper fractions.

a $1\frac{2}{7} =$ _____

b $4\frac{3}{5} =$ _____

c $3\frac{3}{5} =$ _____

2 Convert the following into mixed numbers.

a $\frac{12}{11} =$ _____

b $\frac{36}{14} =$ _____

c $\frac{18}{10} =$ _____

3 Place the missing numbers.

a $\frac{11}{13} = \frac{x}{91}$ _____

b $\frac{3}{5} = \frac{42}{x}$ _____

c $\frac{9}{14} = \frac{x}{98}$ _____

4 Simplify.

a $\frac{45}{60} =$ _____

b $\frac{8}{12} =$ _____

5 Multiply.

a $5 \times \frac{2}{3} =$ _____

b $\frac{3}{4} \times 2 =$ _____

c $\frac{3}{4} \times \frac{5}{6} =$ _____

6 Divide

a $\frac{1}{4} \div \frac{3}{4} =$ _____

b $6 \div \frac{3}{4} =$ _____

c $\frac{3}{4} \div \frac{2}{7} =$ _____

7 Place the missing numbers.

a $\frac{2}{3} = \frac{1}{12} \times$ _____

b $\frac{14}{24} = \frac{1}{12} \times$ _____

c $\frac{7}{8} = \frac{1}{12} \times$ _____

8 Add the followings:

a $\frac{3}{4} + \frac{7}{12} =$ _____

b $\frac{7}{8} + \frac{3}{4} =$ _____

9 Subtract

a $\frac{4}{5} - \frac{2}{5} =$ _____

b $\frac{5}{6} - \frac{3}{4} =$ _____

10 Simplify

a $2\frac{6}{7} - \frac{3}{8} - \frac{1}{3} - 1\frac{1}{16} =$ _____

b $2\frac{2}{7} - \frac{5}{6} + 8 =$ _____

11 Express as improper fractions

a $5\frac{3}{4}$

b $3\frac{5}{64}$

c $1\frac{5}{12}$

© NIMI NOT TO BE REPUBLISHED

Unit, Fractions - Decimal fractions - Addition, subtraction, multiplication & division

Description

Decimal fraction is a fraction whose denominator is 10 or powers of 10 or multiples of 10 (i.e.) 10, 100, 1000, 10000 etc. Meaning of a decimal number:-

12.3256 means

$$(1 \text{ X } 10) + (2 \text{ X } 1) + \frac{3}{10} + \frac{2}{100} + \frac{5}{1000} + \frac{6}{10000}$$

Representation

The denominator is omitted. A decimal point is placed at different positions of the number corresponding to the magnitude of the denominator

$$Ex. \frac{5}{10} = 0.5, \frac{35}{100} = 0.35 \frac{127}{10000} = 0.0127, \frac{3648}{1000} = 3.648$$

Addition and subtraction

Arrange the decimal fractions in a vertical order, placing the decimal point of each fraction to be added or subtracted, in succession one below the other, so that all the decimal points are arranged in a straight line. Add or subtract as you would do for a whole number and place the decimal point in the answer below the column of decimal points.

Decimal fractions less than 1 are written with a zero before the decimal point. Example: 45/100 = 0.45 (and not simply .45)

Add 0.375 + 3.686

```
 0.375
 3.686
 -----
 4.061
```

Subtract 18.72 from 22.61

```
 22.61
 18.72
 -----
  3.89
```

Multiplication

Ignore the decimal points and multiply as whole numbers. Find the total number of digits to the right of the decimal point. Insert the decimal point in the answer such that the number of digits to the right of the decimal point equals to the sum of the digits found to the right of the decimal points in the problem.

Multiply 2.5 by 1.25

= 25 x 125 = 3125. The sum of the figures to the right of decimal point is 3. Hence the answer is 3.125.

Division

Move the decimal point of the divisor to the right to make it a full number. Move the decimal point in the dividend to the same number of places, adding zeroes if necessary. Then divide.

Divide 0.75 by 0.25

$$0.25\overline{)0.75}$$

$$\frac{0.75}{0.25} \text{ x } \frac{100}{100} = \frac{75}{25}$$

$$25\overline{)75} = 3$$

Move the decimal point in the multiplicand to the right to one place if the multiplier is 10, and to two places if the multiplier is 100 and so on. When dividing by 10 move the decimal point one place to the left, and, if it is by 100, move them point by two places and so on.

Example

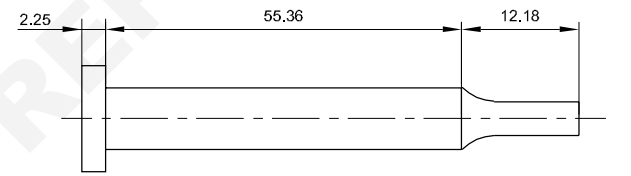

Fig 1

Allowance allowing 3 mm for cutting off each pin, how many pins can be made from a 900 mm long bar and how much material will be left out?

Total Length of pin = 2.25 + 55.36 + 12.18

= 69.79 mm

Cutting allowance = 3 mm

Total Length = length of pin + cutting allowance

= 69.79 mm + 3 mm

= 72.79 mm

Length of the bar = 900 mm

No.of pins to be cut $= \frac{900}{72.79} = 12.394$

= 12 pins

Left out material = Total length - length of pin + cutting allowance

= 900 - 12 x 69.79 + 12 x 3

= 900 - 837.48 + 36

= 900 - 873.48

Left out length = 26.52 mm

© NIMI NOT TO BE REPUBLISHED

Conversion of Decimals into fractions and vice-versa

- Convert decimal into fractions

Example

Convert 0.375 to a fraction

Now place 1 under the decimal point followed by as many zeros as there are numbers

$$0.375 = \frac{375}{1000} = \frac{15}{40} = \frac{3}{8}$$

$$0.375 = \frac{3}{8}$$

- Convert fraction into decimal

Example

- Convert $\frac{9}{16}$ to a decimal

Proceed to divide $\frac{9}{16}$ in the normal way of division but put zeros (as required) after the number 9 (Numerator)

```
     0.5625
16 )90000
    80
    ----
     100
      96
     ----
       40
       32
      ----
        80
        80
       ----
         0
```

$$\frac{9}{16} = 0.5625$$

Recurring decimals

While converting from fraction to decimals, some fractions can be divided exactly into a decimal. In some fractions the quotient will not stop. It will continue and keep recurring. These are called recurring decimals.

Examples

- convert $\frac{1}{3}, \frac{2}{3}, \frac{1}{7}$

a $\frac{1}{3} = \frac{10000}{3} = 0.3333 - \text{Recurring}$

b $\frac{2}{3} = \frac{20000}{3} = 0.666 - \text{Recurring}$

c $\left(\frac{1}{7} = \frac{10000}{7} = 0.142857142 - \text{Recurring}\right)$

Method of writing approximations in decimals

1.73556	= 1.7356	Correct to 4 decimal places
5.7343	= 5.734	Correct to 3 decimal places
0.9345	= 0.94	Correct to 2 decimal places

Multiplication and division by 10,100,1000

Multiplying decimals by 10

A decimal fraction can be multiplied by 10,100,1000 and so on by moving the decimal point to the right by as many places as there are zeros in the multiplier.

- 4.645 x 10 = 46.45 (one place)
- 4.645 x 100 = 464.5 (two places)
- 4.645 x 1000 = 4645 (three places)

Dividing decimals by 10

A decimal fraction can be divided by 10,100,1000 and so on, by moving the decimal point to the left by as many places as required in the divisor by putting zeros

Examples

- 3.732 ÷ 10 = 0.3732 (one place)
- 3.732 ÷ 100 = 0.03732 (two places)
- 3.732 ÷ 1000 = 0.003732 (three places)

Examples

- Rewrite the following number as a fraction

  453.273

$$= (4 \times 100) + (5 \times 10) + (3 \times 1) + \frac{2}{10} + \frac{7}{100} + \frac{3}{100}$$

$$= 453\frac{273}{1000}$$

- Write the representation of decimal places in the given number 0.386

  3 - Ist decimal place
  8 - IInd decimal place
  6 - IIIrd decimal place

- Write approximations in the following decimals to 3 places.

  a 6.9453 ——> 6.945
  b 8.7456 ——> 8.746

- Convert fraction to decimal

$$\frac{21}{24} = \frac{7}{8} = 0.875$$

- Convert decimal to fraction

$$0.0625 = \frac{625}{10000} = \frac{5}{80} = \frac{1}{16}$$

© NIMI NOT TO BE REPUBLISHED

Assignment

1 Write down the following decimal numbers in the expanded form.

a 514.726

b 902.524

2 Write the following decimal numbers from the expansion.

a $500 + 70 + 5 + \frac{3}{10} + \frac{2}{100} + \frac{9}{1000}$

b $200 + 9 + \frac{1}{10} + \frac{3}{100} + \frac{5}{1000}$

3 Convert the following decimals into fractions in the simplest form.

a 0.72

b 5.45

c 3.64

d 2.05

4 Convert the following fraction into decimals

a $\frac{3}{5}$

b $\frac{10}{4}$

c $24\frac{54}{1000}$

d $\frac{12}{25}$

e $\frac{8}{25}$

f $1\frac{3}{25}$

5 Addition of decimals

a 4.56 + 32.075 + 256.6245 + 15.0358

b 462.492 + 725.526 + 309.345 + 626.602

6 Subtract the following decimals

a 612.5200 – 9.6479

b 573.9246 – 215.6000

7 Add and subtract the following

a 56.725 + 48.258 – 32.564

b 16.45 + 124.56 + 62.7 - 3.243

8 Multiply the following

a By 10,100,1000

i 3.754 x 10

ii 8.964 x 100

iii 2.3786 x 1000

iv 0.005 x 1000

b By whole numbers

i 8.4 x 7

ii 56.72 x 8

c By another decimal figure (use calculator)

i 15.64 x 7.68

ii 2.642 x 1.562

9 Divide the following

a $\frac{62.5}{25}$

b $\frac{64.56}{10}$

c $\frac{0.42}{100}$

d $\frac{48.356}{1000}$

10 Division

a $\frac{16.8}{1.2}$

b $\frac{1.54}{1.1}$

11 Change the fraction into a decimal

i $1\frac{5}{8}$

ii $\frac{12}{25}$

12 Find the value

20.5 x 40 ÷ 10.25 + 18.50

© NIMI NOT TO BE REPUBLISHED

Unit, Fractions - Solving problems by using calculator

A pocket calculator allows to spend less time in doing tedious calculations. A simple pocket calculator enables to do the arithmetical calculations of addition, subtraction, multiplication and division, while a scientific type of calculator can be used for scientific and technical calculations also.

No special training is required to use a calculator. But it is suggested that a careful study of the operation manual of the type of the calculator is essential to become familiar with its capabilities. A calculator does not think and do. It is left to the operator to understand the problem, interpret the information and key it into the calculator correctly.

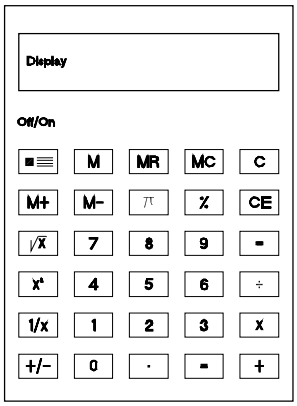

Fig 1

Constructional Details (Fig 1)

The key board is divided into five clear and easily recognizable areas and the display.

- **Data entry keys**

The entry keys are from 0 .....to 9

and a key for the decimal point . .

- **Clearing keys**

These keys have the letter 'C'

C CLR Clear totally

CE Clear entry only

CM , MC Clear memory

+ Addition key

- Subtraction key

x Multiplication key

÷ Division key

= Equals key to display the result

- **Function keys**

π Pi key

$\sqrt{x}$ Square root key

% Percentage key

+/- Sign change key

x^2 Square key

$\frac{1}{X}$ Reciprocal key

- **Memory keys**

M Store the display number

M+ The displayed value is added to the memory

M- The displayed value is subtracted from the memory

MR RCL The stored value is recalled on to the display

© NIMI NOT TO BE REPUBLISHED

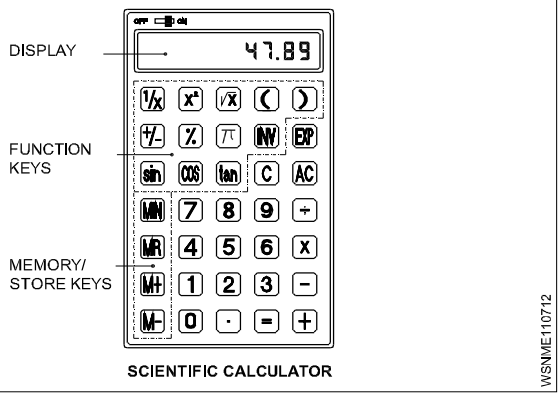

Fig 2

Further functional keys included in Scientific calculators are as shown in Fig 2.

Sin Cos Tan ( ) For trigonometric functions and for brackets

Exp Exponent key

INV Some of the keys have coloured lettering above or below them. To use a function in coloured lettering, press INV key. INV will appear on the display. Then press the key that the coloured lettering identifies. INV will disappear from the display.

log , INV 10^x to obtain the logarithm of the displayed number and the antilogarithm of the displayed value.

INV R–P to convert displayed rectangular coordinates into polar coordinates.

INV P–R to convert displayed polar coordinates into rectangular coordinates.

- **The display**

The display shows the input data, interim results and answers to the calculations.

The arrangement of the areas can differ from one make to another. Keying in of the numbers is done via. an internationally agreed upon set of ten keys in the order that the numbers are written.

Rules and Examples:

- **Addition:** Example 18.2 + 5.7

Sequence	Input	Display
Input of the 1st term of the sum	1 8 . 2	18.2
Press + key	+	18.2
Input 2nd term of the sum. the first term goes into the register	5 . 7	5.7
Press the = key	=	23.9

- **Subtraction:** Example 128.8 - 92.9

Sequence	Input	Display
Enter the subtrahend	1 2 8 . 8	128.8
Press - key	-	128.8
Enter the minuend. The subtrahend goes into the register	9 2 . 9	92.9
Press the = key	=	35.9

- **Multiplication:** Example 0.47 x 2.47

Sequence	Input	Display
Enter multiplicand	. 4 7	0.47
Press x key	x	0.47
Enter multiplier, multiplicand goes to register	2 . 4 7	2.47
Press = key	=	1.1609

- **Division:** Example 18.5/2.5

Sequence	Input	Display
Enter the dividend	1 8 . 5	18.5
Press ÷ Key	÷	18.5
Enter the divisor goes to the register	2 . 5	2.5
Press = key	=	7.4

© NIMI NOT TO BE REPUBLISHED

- **Multiplication & Division:**
  Example : 2.5 x 7.2 / 4.8 x 1.25

Sequence	Input	Display
Enter 2.5	2 . 5	2.5
Press x key	x	2.5
Enter 7.2	7 . 2	7.2
Press ÷ key	÷	18
Enter Open bracket	(	
Enter 4.8	4 . 8	4.8
Press x key	x	4.8
Enter 1.25	1 . 2 5	1.25
Enter Close bracket	)	6
Press = key	=	3.0

- Store in memory Example (2+6) (4+3)

Sequence	Input	Display
Workout for the first bracket	2	2
	+	2
	6	6
	=	8
Store the first result in x	STO , M or M+	8
Workout for the 2nd bracket	4	4
	+	4
	3	3
	=	7
Press x key	x	7
Recall memory	RCL or MR	8
Press = key	=	56

- **Percentage:** Example 12% of 1500

Sequence	Input	Display
Enter 1500	1 5 0 0	1500
Press x key	x	1500
Enter 12	1 2	12
Press INV %	INV %	12
Press = key	=	180

- **Square root:** Example $\sqrt{2}+\sqrt{3\times5}$

Sequence	Input	Display
Enter 2	2	2
Press $\sqrt{a}$ key	$\sqrt{a}$	1.414
Press + key	+	1.414
Press bracket key	(	1.414
Enter 3	3	3
Press $\sqrt{a}$ key	$\sqrt{a}$	1.732
Press x key	x	1.732
Enter 5	5	5
Press $\sqrt{a}$ key	$\sqrt{a}$	2.236
Press bracket close key	)	3.873
Press = key	=	5.2871969
2 $\sqrt{}$ + (3 $\sqrt{}$ x 5 $\sqrt{}$) =		5.2871969

$\sqrt{2}+\sqrt{3\times5}$ = 5.287

- **Common logarithm:** Example log 1.23

Sequence	Input	Display
1 . 2 3 log	=	0.0899051

- **Power:** Example 123 + 30^2

Sequence	Input	Display
1 2 3 + 3 0 INV X^2	=	1023

NOT TO BE REPUBLISHED © NIMI

- **Before starting the calculations be sure to press the 'ON' key and confirm that '0' is shown on the display.**
- **Do not touch the inside portion of the calculator. Avoid hard knocks and unduly hard pressing of the keys.**
- **Maintain and use the calculator in between the two extreme temperatures of 0° and 40° C.**

- **Never use volatile fluids such as lacquer, thinner, benzine while cleaning the unit.**
- **Take special care not to damage the unit by bending or dropping.**
- **Do not carry the calculator in your hip pocket.**

Assignment

1 Using calculator solve the following

a 625 + 3467 + 20 + 341 + 6278 = _____

b 367.4 + 805 + 0.7 + 7.86 + 13.49 = _____

c 0.043 + 1.065 + 13.0 + 34.76 + 42.1 = _____

d 47160 + 1368.4 + 0.1 + 1.6901 + 134.267 = _____

2 Using calculator simplify the following

a 24367 - 4385 = _____

b 9.643 - 0.7983 = _____

c 4382.01 - 381.3401 = _____

d 693.42 - 0.0254 = _____

3 Using calculator find the values of the following

a 23 x 87 = _____

b 1376 x 0.81 = _____

c 678 x 243 = _____

d 0.75 x 0.24 = _____

4 Using calculator solve the following

a 22434 ÷ 3 = _____

b 4131 ÷ 243 = _____

c 469890 ÷ 230 = _____

d 3.026 ÷ 0.89 = _____

5 Solve the following

a $\dfrac{1170 \times 537.5}{13 \times 215}$ = _____

b $\dfrac{28.2 \times 18 \times 3500}{1000 \times 3 \times 0.8}$ = _____

6 Solve the following

a $\dfrac{(634 + 128) \times (384 - 0.52)}{8 \times 0.3}$ = _____

b $\dfrac{(389 - 12.2) \times (842 - 0.05 - 2.6)}{(3.89 - 0.021) \times (28.1 + 17.04)}$ = _____

7

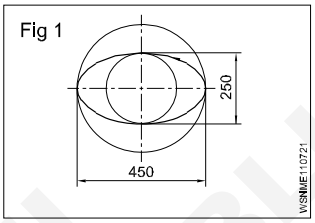

2a = 450 mm(major axis)

2b = 250mm(minor axis)

Perimeter of the ellipse

A = _____metre^2

Hint A = π x a x b unit^2

8

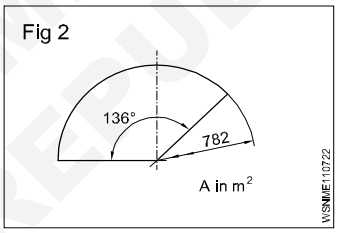

ø = 782 mm

α = 136°

Area of the sector

A = _____

Hint $A = \dfrac{\pi \times d^2}{4} \times \dfrac{\alpha}{360°}$

9

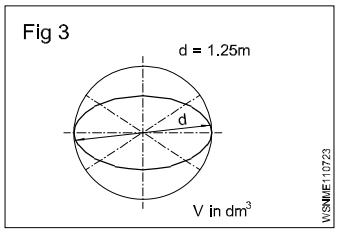

d = 1.25 metre

V = _____ dm^3

Volume of sphere

Hint $V = \dfrac{4}{3}\pi r^3$

10

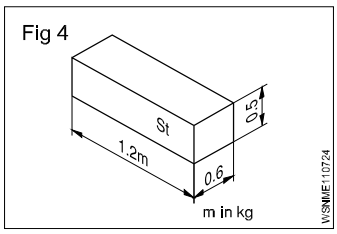

L = 1.2 metres

B = 0.6 metre

H = 0.5 metre

'ρ' (rho) density of steel = 7.85 kg/dm$^{3'}$

m = _____ kg

(mass 'm = V x ρ)

© NIMI NOT TO BE REPUBLISHED

Square root, Ratio and Proportions, Percentage - Square and square root

a basic number
2 exponent

$\sqrt{\ }$ radial sign indicating the square root.

$\sqrt{a^2}$ square root of 'a' square

a^2 radicand

Square number

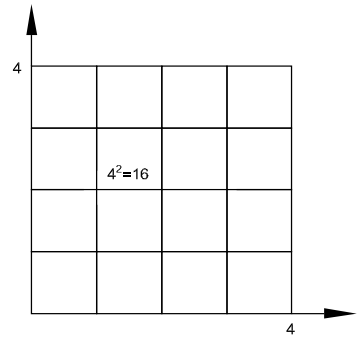

Fig 1

The square of a number is the number multiplied by itself.

Basic number x basic number = Square number

$a \times a = a^2$

$4 \times 4 = 4^2 = 16$

Splitting up

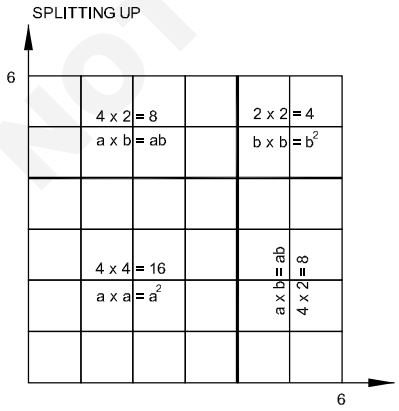

Fig 2

A square area can be split up into sub-areas. The largest square of 36 is made up of a large square 16, a small square 4 and two rectangles 8 each.

Large square 4 x 4 = 16 a^2

Two rectangles 2 x 4 x 2 = 16 2ab

Small square 2 x 2 = 4 b^2

Sum of sub-areas = 36 = $a^2 + 2ab + b^2$

$$\sqrt{36} = \sqrt{a^2 + 2ab + b^2}$$

Result: In order to find the square root, we split up the square numbers.

Extracting the square root procedure

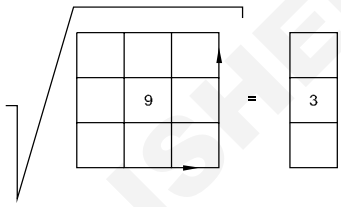

Fig 3

- Starting from the decimal point form groups of two figures towards right and left. Indicate by a prime symbol. $\sqrt{4624.00}$
- Find the root of the first group, calculate the difference, bring down the next group.
- Multiply the root by 2 and divide the partial radicand.
- Enter the number thus calculated in the divisor for the multiplication.

If there is a remainder, repeat the procedure.

```
        68
   6 | 46,24
     |  36
 128 | 1024
     | 1024
     |    0
```

$\sqrt{4624} = 68$

Basic number x basic number = Square

$\sqrt{\text{Square number}}$ = basic number

Example

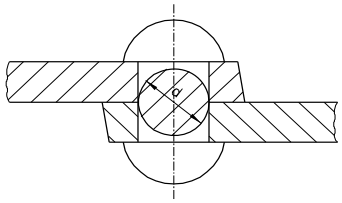

Fig 4

The cross-section of a rivet is 3.46 cm^2. Calculate the diameter of the hole.

Rivet cross-section is the hole cross-section.

To find 'd',

Given that Area = 3.46 cm^2

Area = 0.785 x d^2 (formula)

3.46 cm^2 = d^2 x 0.785

$$d^2 = \frac{3.46\ cm^2}{0.785}$$

$$d = \sqrt{\frac{3.46}{0.785}}\ cm$$

$$d = 2.1\,cm\ (or)\ 21mm$$

© NIMI NOT TO BE REPUBLISHED

Square root, Ratio and Proportions, Percentage - Simple problems using calculator

1 a $\sqrt{2916}$ = _____.

b $\sqrt{45796}$ = _____.

c $\sqrt{8.2944}$ = _____.

d $\sqrt{63.845}$ = _____.

2

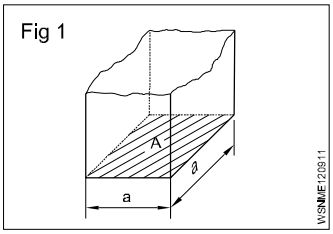

A = 2025 mm²

a = _____mm

3

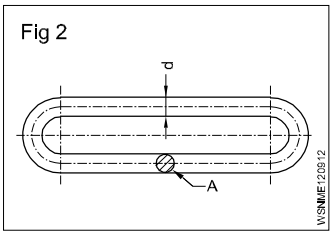

A = 176.715 mm²

d = _____mm

4

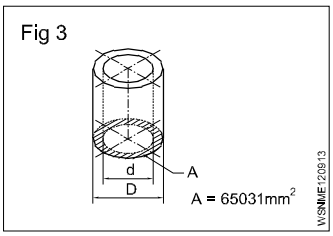

A = 65031 mm²

d = 140 mm

D = _____mm

5

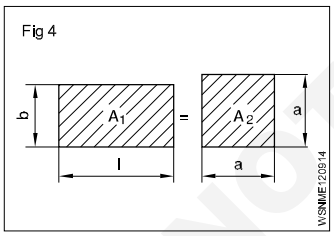

l = 58 cm

b = 45 cm

$A_1 = A_2$

a = _____cm

6

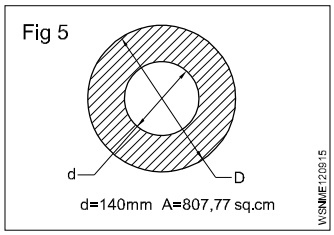

A = 807.77 cm²

d = 140 mm

D = _____mm

7

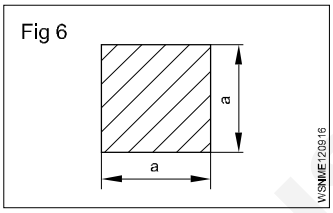

a x a = 543169 mm²

a = _____mm

8

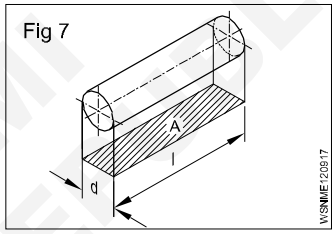

d : l = 1:1.5

A = 73.5 mm²

d = _____mm

9

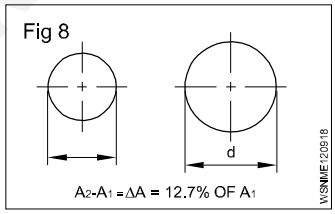

increase in area

A = 12.7%

A = 360 mm²

d = _____mm

(d = diameter after the increase in area)

© NIMI NOT TO BE REPUBLISHED

Square root, Ratio and Proportions, Percentage - Applications of pythagoras theorem and related problems

Applications of Pythagoras Theorem

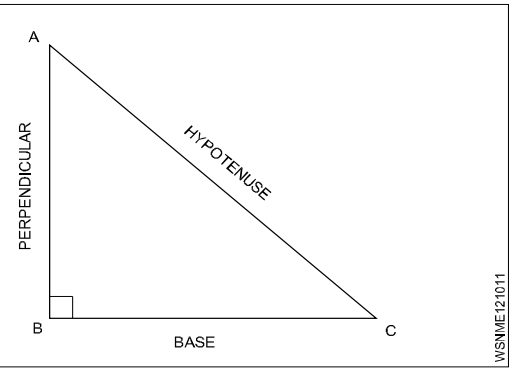

Fig 1

Some of the applications of the Pythagoras theorem are; (Fig 1)

1 The Pythagoras theorem is commonly used to find the lengths of sides of a right-angled triangle.

2 It is used to find the length of the diagonal of a square.

3 Pythagoras theorem is used in trigonometry to find the trigonometric ratios like sin, cos, tan, cosec, sec and cot.

4 Pythagoras theorem is used in security cameras for face recognition.

5 Architects use the technique of the Pythagoras theorem for engineering and construction fields.

6 The Pythagoras theorem is applied in surveying the mountains.

7 It is also used in navigation to find the shortest route.

8 By using the Pythagoras theorem, we can derive the formula for base, perpendicular and hypotenuse.

9 Painters use ladders to paint on high buildings with the help of the Pythagoras theorem.

10 Pythagoras theorem is used to calculate the steepness of slopes of hills or mountains.

11 The converse of the Pythagoras theorem is used to check whether a triangle is a right triangle or not.

Application of pythagoras theorem in real life

Pythagoras theorem states that

"In a right-angled triangle, the square of the hypotenuse side is equal to the sum of squares of the other two sides".

1 The sides of this triangle have been named Perpendicular, Base and Hypotenuse.

2 The hypotenuse is the longest side, as it is opposite to the angle 90°.

3 The sides of a right triangle (say AB, BC and CA) which have positive integer values, when squared, are put into an equation, also called a Pythagorean triplet.

4 To calculate the length of staircase required to reach a window

5 To find the length of the longest item can be kept in your room.

6 To find the steepness of the hills or mountains.

7 To find the original height of a tree broken due to heavy rain and lying on itself

8 To determine heights and measurements in the construction sites.

Examples

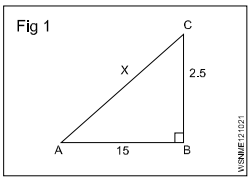

Fig 1

1 What is the side AC if AB = 15 cm, BC = 25 cm.

$AC^2 = AB^2 + BC^2$

$= 15^2 + 25^2$

$= 225 + 625 = 850$

$AC = \sqrt{850} = 29.155$ cm

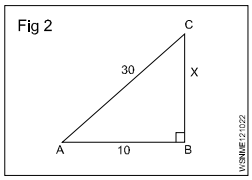

Fig 2

2 What is the side BC if AB = 10 cm, AC = 30 cm.

$AC^2 = AB^2 + BC^2$

$30^2 = 10^2 + BC^2$

$900 = 100 + BC^2$

$BC^2 = 900 - 100 = 800$

$BC = 28.284$ cm

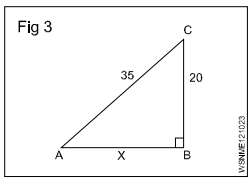

Fig 3

3 What is the side AB if BC = 20 cm, AC = 35 cm.

$AC^2 = AB^2 + BC^2$

$35^2 = AB^2 + 20^2$

$1225 = AB + 400$

$AB^2 = 1225 - 400 = 825$

$AB = 28.72$ cm

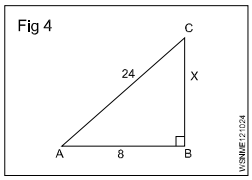

Fig 4

4 What is the value of side BC if AB = 8 cm, AC = 24 cm.

$AC^2 = AB^2 + BC^2$

$24^2 = 8^2 + BC^2$

$576 = 64 + BC^2$

$BC^2 = 576 - 64 = 512$

$BC = \sqrt{572} = 22.63$ cm

© NIMI NOT TO BE REPUBLISHED

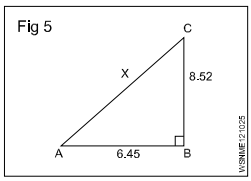

5 What is the value side AC if AB = 6.45 cm, BC = 8.52 cm.

$AC^2 = AB^2 + BC^2$

$AC^2 = 6.45^2 + 8.52^2$

$AC^2 = 41.60 + 72.59$

$= 114.19$

$AC = \sqrt{114.19} = 10.69$ cm

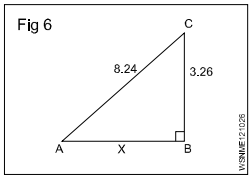

6 What is the value of side AB if BC = 3.26 cm, AC = 8.24 cm.

$AC^2 = AB^2 + BC^2$

$8.24^2 = AB^2 + 3.26^2$

$67.9 = AB + 10.63$

$AB^2 = 67.9 - 10.63$

$= 57.27$

$AB = \sqrt{57.27} = 7.57$ cm

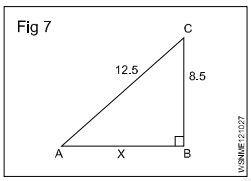

7 What is the value of side AB if AC = 12.5 cm, BC = 8.5 cm.

$AC^2 = AB^2 + BC^2$

$12.5^2 = AB^2 + 8.5^2$

$156.25 = AB + 72.25$

$AB^2 = 156.25 - 72.25$

$= 84$

$AB = \sqrt{84} = 9.17$ cm

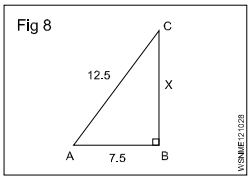

8 A ladder of 12.5 metre long is placed with upper end against a wall. The lower end being 7.5 metres from the wall. What height is the upper end above the ground.

$AC^2 = AB^2 + BC^2$

$BC^2 = AC^2 - AB^2$

$BC^2 = x^2$

$AC^2 = AB^2 + BC^2$

$12.5^2 = x^2 + 7.5^2$

$x^2 = (12.5)^2 - (7.5)^2$

$= (12.5 + 7.5)\ (12.5 - 7.5)^2$

$= 20 \times 5$

$= \sqrt{100} = 10$

$x = 10$ m

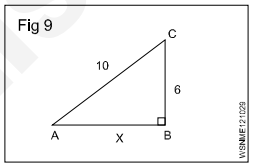

9 What is the value of AB.

$AC^2 = AB^2 + BC^2$

$AB^2 = AC^2 - BC^2$

$AB^2 = x^2$

$AC^2 = AB^2 + BC^2$

$10^2 = x^2 + 6^2$

$x^2 = 10^2 - 6^2$

$= 100 - 36 = 64$

$x = \sqrt{64}$

$= 8$

$AB = 8$

© NIMI NOT TO BE REPUBLISHED

Assignment

1 What is the value of side AB, in a right angled triangle of side AC = 10 cm and BC = 5 cm.

2 What is the value of side AC, in a right angled triangle of side AB = 6.5 cm and BC = 4.5 cm.

3 What is the value of side BC, in a right angled triangle of side AC = 14.5 cm and AB = 10.5 cm.

4 What is the value of side AC, in a right angled triangle of side AB = 7 cm and BC = 5 cm.

5 What is the value of side BC, in a right angled triangle of side AC = 13.25 cm and AB = 8.75 cm.

Square root, Ratio and Proportions, Percentage - Ratio and proportion

Ratio

Introduction

It is the relation between two quantities of the same kind and is expressed as a fraction.

Expression

a, b two quantities of the same kind. $\frac{a}{b}$ or a:b or a $\div$ b or a in b is the ratio.

Ratio is always reduced to the lowest terms.

Example

$$7:14 = \frac{7}{14} = \frac{1}{2} = 1:2$$

Proportion

It is the equality between the ratios, a : b is a ratio and c : d is another ratio. Both ratios are equal. Then

a :b :: c : d or $\frac{a}{b} = \frac{c}{d}$

Example

250 : 2000 :: 1 : 8

Proportion fundamentals

If $\frac{a}{b} = \frac{c}{d}$ then

- ad = bc
- $\frac{a}{c} = \frac{b}{d}$
- $\frac{b}{a} = \frac{d}{c}$
- $\frac{a+b}{b} = \frac{c+d}{c}$ and $\frac{a+b}{a} = \frac{c+d}{c}$
- $\frac{a-b}{b} = \frac{c-d}{d}$
- $\frac{a+b}{b+d} = \frac{a}{c} = \frac{c}{d}$

  3:4::6:8 or $\frac{3}{4} = \frac{6}{8}$
- 3 x 8 = 6 x 4
- $\frac{3}{6} = \frac{4}{8}$
- $\frac{4}{3} = \frac{8}{6}$
- $\frac{3+4}{4} = \frac{6+8}{8}$
- $\frac{3-4}{4} = \frac{6-8}{8}$
- $\frac{3+6}{4+8} = \frac{9}{12} = \frac{3}{4}$

Ratio - relation of two quantities of the same kind.
Proportion - equality between two ratios.

Example

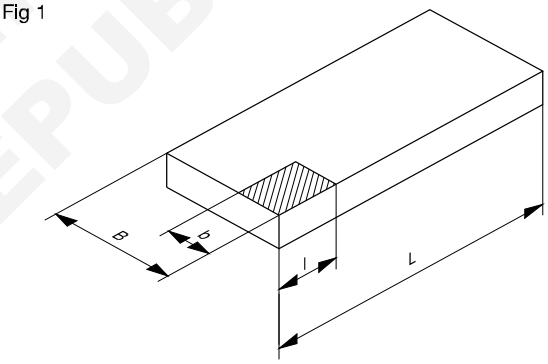

Fig 1

- A steel plate of 800 x 1400 mm is to be drawn to a scale of 1:20. What will be the lengths in the Fig 1.

The reduction ratio is $\frac{1}{20}$.

B is reduced from 800 to 800 x $\frac{1}{20}$ = 40 mm.

L is reduced from 1400 x $\frac{1}{20}$ = 70 mm.

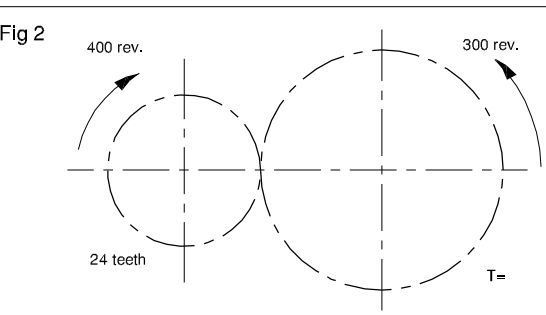

Fig 2

- Find the number of teeth of the larger gear in the gear transmission shown in the Fig 2.

© NIMI NOT TO BE REPUBLISHED

Speed ratio = 400 : 300

Teeth ratio = 24:T

$$\frac{400}{300} = \frac{T}{24}$$

$$\therefore T = \frac{24 \times 400}{300} = 32 \text{ Teeth}$$

Find the ratio of A:B:C

If A:B= 2:3 and B:C=4:5

A:B = 2:3

B:C = 4:5

A:B = 8 :12 (Ratio 2:3 multiply by 4)

B:C = 12:15 (Ratio 4:5 multiply by 3)

∴ A:B:C = 8:12:15

Assignment

1

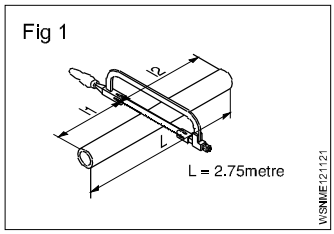

$l_1 : l_2$ = 2:3

L = 2.75 metres

l_1 = _____ metres

l_2 = _____ metres

2

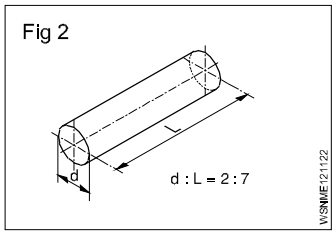

d: L of shaft = 2:7

d = 40 mm

L = _____ mm

3

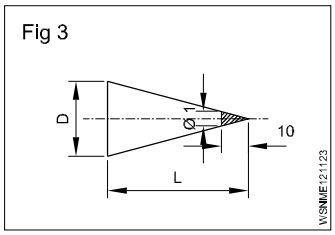

D : L=1:10

L=150mm

D=_____mm

4

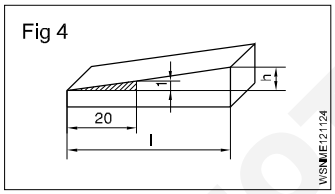

$$\frac{\Delta h}{l} = \frac{1}{20}$$

l = 140 mm

Δh = _____ mm

5

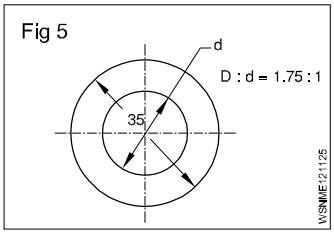

D : d = 1.75: 1

D = 35 mm

d = _____ mm

6

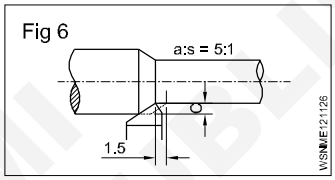

a:s = 5:1

s = 1.5mm

a = _____ mm

7 A:B=9:12

B:C=8:10

Then A:B:C=_____

8 A:B=5:6

B:C=3:4

Then A:B:C= _____

9 A:55=9:11

A = _____

10 15:9.3=40:x

x = _____

© NIMI NOT TO BE REPUBLISHED

Square root, Ratio and Proportions, Percentage - Ratio and Proportion - Direct and indirect proportions

Proportion

Description

It is the equality between the ratios, a:b is a ratio and c:d is another ratio. Both ratios are equal. Then

a : b::c : d or e.g. 250 : 2000::1 : 8

Rule of three

A three step calculation

statement

single

multiple.

Direct proportion

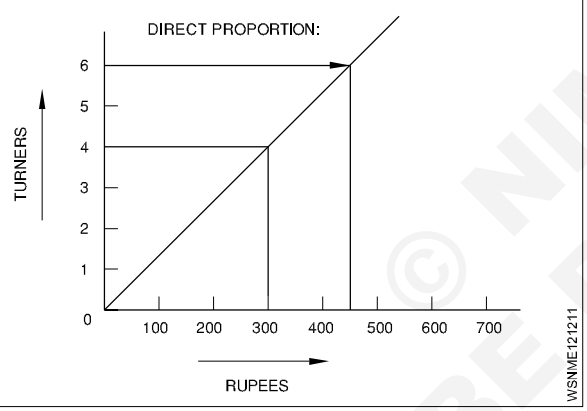

Fig 1

The more in one the more in the other - An increase in one denomination produces an increase in the other. (Fig 1)

Examples

1 4 turners earn 300 Rupees. How much will 6 Turners earn?

Statement

4 turners = 300 Rupees

Single

1 Turner = 75 Rupees

Multiple

6 Turners = 6 x 75 = 450 Rupees

2 One vehicle consumes 30 litres of petrol per day how much petrol is used by 6 Vehicles operating under similar condition.

One vehicle uses petrol = 30 litres per day.

Then six vehicles will use = 6 Times as much

= 6 x 30 = 180 litres/day.

3 4 vehicles consumes 120 gallons of petrol per day how much petrol will be used by 12 vehicles operating under the same condition.

4 vehicles use 120 gallons per day

1 Vehicle will use $\frac{120}{4}$ = 30 gallons/day

12 vehicles will use 12 x 30 = 360 gallons/day

Both examples are called simple proportion because only two quantities were used and the day is common for both ratios.

4 If 2 litres of petrol costs Rs 60. Find the cost of 50 litres.

Quantity of Petrol	Cost of Petrol
2 litres	Rs.60
50 litres	x

1 litre petrol = $\frac{60}{2}$ = Rs.30

50 litres petrol = 30 x 50 = Rs 1500

5 A 150mm dia gear meshes with 50mm dia gear. If the larger gear has 30 teeth. How many teeth will have the smaller gear have?

Gear dia	No. of Teeth
150 mm	30
50 mm	x

$$x = \frac{50}{150} \times 30 = 10 \text{ teeth.}$$

6 A mechanic assembles 7 machines in 2½ days. How long will it take time to assemble 70 machines at the same rate.

Machines	Days
7	2½
70	x

$$x = \frac{70 \times 2.5}{7} = 25 \text{ days}$$

Assemble for 70 machines will take 25 days.

7 A roll of wire weighs 1.24 kg from this roll a piece of 3.7cm long is cut and it is found to weigh 2.93 gm. What is the length of the wire in the roll?

Weight of wire	Length of wire
2.93 gm	3.7 cm
1.24 kg (1240 gm)	x

© NIMI NOT TO BE REPUBLISHED

$$x = \frac{1240}{2.93} \times 3.7 = 1566 \text{ cm}$$

Length of wire = 1566 cm.

Indirect or inverse proportion

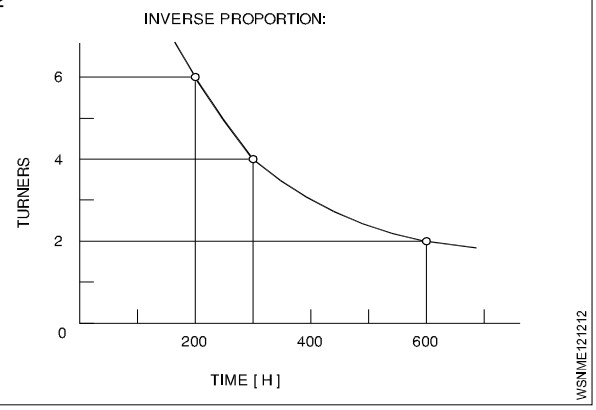

Fig 2

The more in one the lesser other - Increase in one quantity will produce a decrease in the other. (Fig 2)

Example

1 4 turners finish a job in 300 hours. How much time will 6 turners take to do the same job?

Solution procedure in three steps:

Statement 4 turners taken = 300 hours

The time will reduce if 6 turners to do the same job. Therefore this is inverse proportion.

Multiple fraction $\frac{4 \text{ Turners}}{6 \text{ Turners}} \times 300 \text{ hours}$

6 Turners = 200 hours

Result - The more the less.

2 8 workman take 6 days to complete a job. How many days it will take for 4 workman to complete the same job?

Workman	Days
8	6
4	x

$$x = \frac{8}{4} \times 6 = 12 \text{ days}$$

4 workers complete the work = 12 days.

3 5 men working on a job finished it in 32 days. Find out in how many days 8 men will finish the same job?

Men	Days
5	32
8	x

$$x = \frac{5 \times 32}{8} = 4 \times 5 = 20 \text{ days}$$

8 men will complete the job = 20 days.

4 An engine running at 150 rpm drives a shaft by pulley diameter is 55cm and that of the driven shaft pulley is 33 cm. Find the speed of the shaft?

Dia of pulley	Rpm of shaft
55 cm	150
33 cm	x

$$x = \frac{55 \times 150}{33} = 250 \text{ rpm.}$$

Speed of the 33cm diameter will run 250 rpm.

5 A pulley of 80 cm diameter is rotating at 100 rpm and drives another pulley of 40 cm diameter. Find the rpm of driven pulley. If slip is 2.5% find the rpm?

Dia of pulley	Rpm of pulley
80 cm	100
40 cm	x

40 cm diameter = 200 rpm.

Slip is 2.5% = 195 rpm.

Problems involving both

Example

2 turners need 3 days to produce 20 pieces. How long will it take for 6 turners to produce 30 such pieces?

Statement

2 turners, 20 pieces = 3 days

6 turners, 30 pieces = how many days.

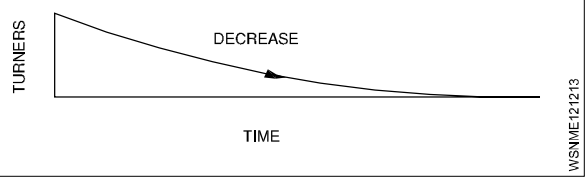

Fig 3

First step (Fig 3)

Statement 2 turners for 20 pieces = 3 days

1 turner for 20 pieces = 3 x 2 = 6 days

Multiple 6 turners for 20 pieces $= \frac{6}{6} = 1$ day

Statement 6 turners for 20 pieces = 1 day

Single 6 turners for 1 piece $= \frac{1}{20}$ days

Multiple 6 turners for 30 pieces $= \frac{1}{20} \times 30 = 1.5$ days

Inverse proportion - More the less.

© NIMI NOT TO BE REPUBLISHED

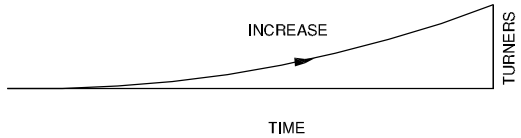

Fig 4

Second step (Fig 4)

Direct proportion - More the more.

Solve the problem by first writing the statement and proceed to single and then to the multiple according to the type of proportion that is involved.

Introduction

Proportional fundamentals, as applicable to motor vehicle calculations are discussed below.

Simple Proportion

- Proportion

This is an equality between two ratios

Compound and Inverse proportions

- Compound proportions

Example

5 Fitter take 21 days to complete overhauling of 6 vehicles how long 7 Fitters will take to over haul 8 vehicles (Assume time of overhauling each vehicle is constant)

In this both direct and indirect proportions are used.

- 1 Fitter will overhauling 1 vehicle in days (shorter time).
- Quantities (No. of days) are taken in last as that is the answer required in this case.

Fitters	Vehicle	Days
5	6	21
7	8	x

$$\left(\frac{21\times5}{6\times7}\times8\right)=20 \text{ days}$$

Ans: 7 Fitters will overhaul 8 vehicles in 20 days.

Inverse proportion

Some times proportions are taken inversely.

Examples

- If one water pump fills the fuel tank in 12 minutes, two pumps will take half the time taken.

The time should not be doubled.

- 2 pumps will take 30 minutes to fill up a tank how long will 6 similar pumps take this to fill this tank.

Pump	Time
2	30
6	x

Ans: Time taken by 6 pumps = $\frac{30\times2}{6}=10$ minutes

© NIMI NOT TO BE REPUBLISHED

Assignment

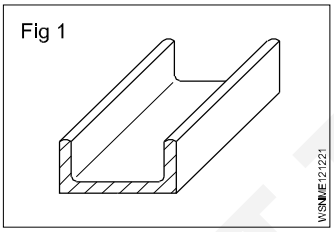

1 Fig 1

Length = 6.1 metre

Weight = 32 kgf

Weight of 1 metre of the same channel = _____ kgf

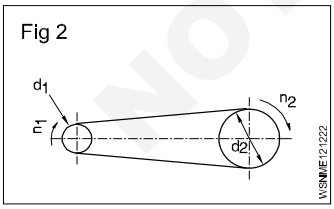

2 Fig 2

d_1 = 120 mm

d_2 = 720 mm

n_1 = 1200 rpm

n_2 = _____ rpm

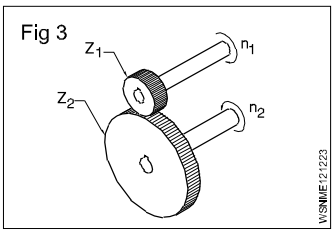

3 Fig 3

Z_1 = 42 T

n_2 = 96 rpm

n_1 = 224 rpm

Z_2 = _____ T

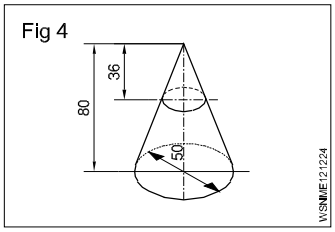

4 Fig 4

D = 50 mm

H = 80 mm

h = 36 mm

d = _____ mm

5 If a mechanic assembles 8 machines in 3 days, how long he will take to assemble 60 machines.

6 In an auto shop the grinding wheel makes 1000 rpm and the driven pulley is 200 mm dia. If the driving pulley is 150 mm dia. Find out the rpm of the driving pulley.

7 In a gearing of a vehicle the following facts are found.

A 180 mm dia of gear meshes with 60mm dia gear. If the bigger gear makes 60 rpm. What will be the rpm of smaller gear.

8 A vehicular job is completed by 5 mechanics in 4 days. If only 3 mechanics are available, in how many days the work can be completed.

Square root, Ratio and Proportions, Percentage - Percentage

Percentage

Percentage is a kind of fraction whose denominator is always 100. The symbol for percent is %, written after the number. e.g. 16%.

Ex. $\frac{16}{100} = 0.16$

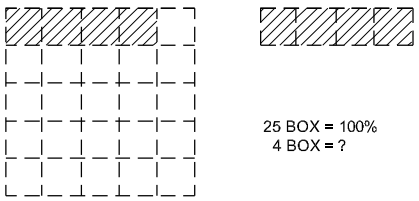

Fig 1

In decimal form, it is 0.16. Percentage calculation also involves rule of three. The statement (the given data), for unit, and then to multiple which is for calculating the answer. (Fig 1)

Example

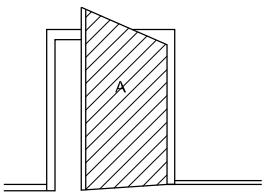

Fig 2

The amount of total raw sheet metal to make a door was 3.6 metre^2 and wastage was 0.18 metre^2. Calculate the % of wastage. (Fig 2)

Solution procedure in three steps.

Statement:

Area of door (A) =3.6 m^2 = 100 %.

Wastage = 0.18 m^2

Single: $\frac{100}{3.6}$ x 1 m^2

Multiple: for 0.18 m^2= $\frac{100}{3.6}$ x 0.18.

Wastage = 5%.

Analyse the given data and proceed to arrive at the answer through the unit.

Example

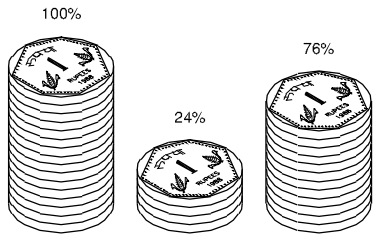

Fig 3

A fitter receives a take-home salary of 984.50 rupees.

If the deduction amounts to 24%, what is his total salary? (Fig 3)

Total pay 100%

Deduction 24%

Take home salary 76%

If the take home pay is Rs.76, his salary is 100.

For 1% it is $\frac{1}{76}$

For Rs.984.50, it is $\frac{1}{76}$ x 984.50.

For 100% it is $\frac{984.50}{76} X100 = 1295.39$

100% i.e. gross pay = Rs.1295.40.

Example 1

75 litres of oil is taken out from a oil barrel of 200 litres capacity. Find out the percentage taken in this.

Solution

% of oil taken = Oil taken out (litres) / Capacity of Barrel (litres) x 100

$= \frac{75}{200} \text{ x } 100 = 37\frac{1}{2}\%$

Example 2

A spare part is sold with 15%. Profit to a customer, to a price of Rs.15000/-. Find out the following (a) What is the purchase price (b) What is the profit.

Solution: CP = x,

CP = cost price

SP = sale price

SP=CP+15%of CP

$15000 = x + \frac{15\,x}{100} = \frac{100\,x + 15\,x}{100}$

$x = \frac{1500000}{115} = 13043.47$

Profit = SP-CP = 15000-13043.47 = 1956.53

Purchase price = Rs.13,043/,Profit = Rs. 1957

© NIMI NOT TO BE REPUBLISHED

Example 3

Out of 80000 cars, which were tested on road, only 16000 cars had no fault. What is the percentage in this acceptance.

$$= \frac{16000}{80000} \times 100 = \frac{100}{5} = 20\%$$

Example 4

The price of a motor cycle dropped to 92% of original price and now sold at Rs.18000/- What was the original price.

Solution

Present price of Motor cycle Rs.18000

This is the value of 92% of original price

$$\text{Original Price} = 18000 \times \frac{100}{92} = \frac{1800000}{92}$$

= Rs.19565

Example 5

A Motor vehicle uses 100 litres of Petrol per day when travelling at 30 kmph. After top overhauling the consumption falls to 90 litres per day. Calculate percentage of saving.

Solution

Percentage of saving = Decrease in consumption/Original consumption x 100

$$= (100 - 90)\frac{\text{litres}}{100} \times 100$$

$$= \frac{10}{100} \times 100$$

= 10% Saving in fuel.

Assignment

1 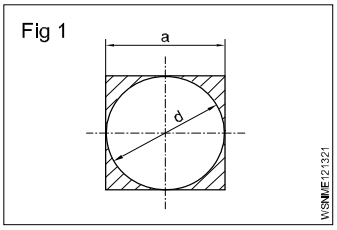

a = 400mm (side of square)

d = 400 mm

Wastage = _____ %.

2 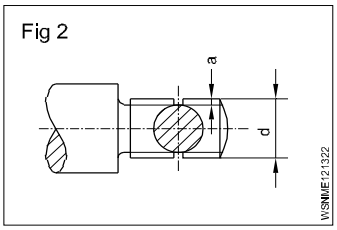

d = 26mm

'a' depth of u/cut = 2.4mm

reduction of area at cross-section

= _____ %

3 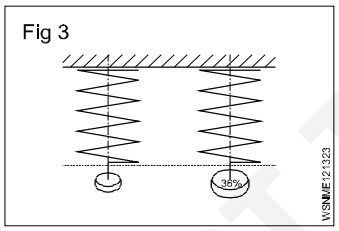

Percentage of increase = 36%

Value of increase = 611.2 N/mm²

Original tensile strength = _____ N/mm².

4 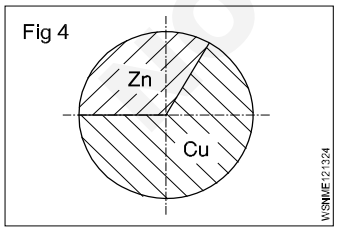

Copper in alloy = 27 kg

Zinc in alloy = 18 kg

% of Copper

= _____ %

% of Zinc = _____%.

5 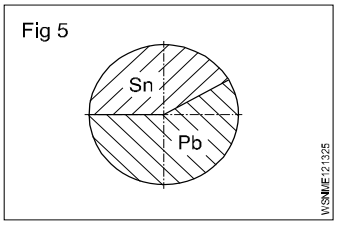

Weight of alloy = 140 Kgf

Weight of Sn 40%

Pb = _____ Kgf

Sn = _____ Kgf.

6 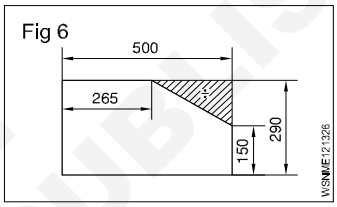

Shaded portion = _____ %.

7 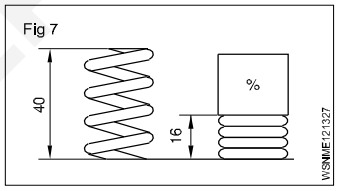

Compression length = _____ %.

8 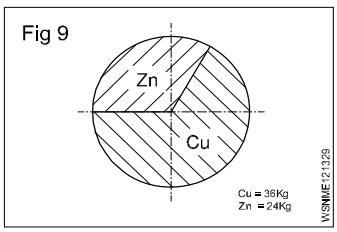

d = 360 mm

a = 0.707 x d

Wastage = _____ %.

9 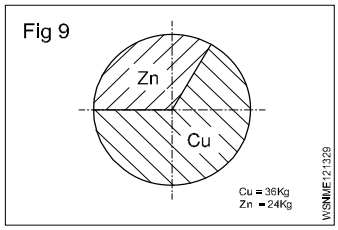

Cu = 36 Kg

Zn = 24 Kg

Cu = _____ %

Zn = _____ %

10 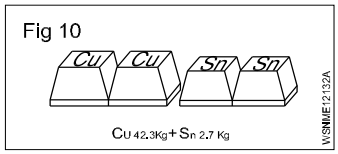

Cu = 42.3 Kg

Sn = 2.7 Kg

Cu _____ %

Sn = _____ %.

© NIMI NOT TO BE REPUBLISHED

Square root, Ratio and Proportions, Percentage - Changing percentage to decimal and fraction

Conversion of Fraction into Percentage

1 Convert $\frac{1}{2}$ into percentage.

Solution: $\frac{1}{2}$ x 100
= 50%

2 Convert $\frac{1}{11}$ into percentage

Solution: $\frac{1}{11}$ x 100 = $\frac{100}{11}$
= 9.01%

Convert the following fraction into percentage.

1 $\frac{1}{4}$

2 $\frac{1}{5}$

3 $\frac{2}{3}$

4 $\frac{3}{8}$

Conversion of Percentage into Fraction

1 Convert 24% into fraction.

Solution: $\frac{24}{100} = \frac{6}{25}$

2 Convert $33\frac{1}{3}$% into fraction.

Solution: $\frac{33\frac{1}{3}}{100} = \frac{\frac{100}{3}}{100} = \frac{100}{3} \times \frac{1}{100}$

$= \frac{1}{3}$

Convert the following percentage into fraction

1 15%

2 $87\frac{1}{2}$%

3 80%

4 12.5%

Conversion of Decimal Fraction into Percentage

1 Convert 0.35 into percentage.

Solution: 0.35 x 100
= 35%

2 Convert 0.375 into percentage.

Solution: 0.375 x 100
= 37.5%

Convert the following Decimal Fraction into Percentage

1 0.2

2 0.004

3 0.875

4 0.052

Conversion of Percentage into Decimal fraction

1 Convert 30% into decimal fraction.

Solution: $\frac{30}{100}$ = 0.3

2 Convert $33\frac{1}{3}$% into decimal fraction.

Solution: $\frac{33\frac{1}{3}}{100} = \frac{\frac{100}{3}}{100} = \frac{100}{3} \times \frac{1}{100}$

$= \frac{1}{3}$ = 0.333

Convert the following percentage into decimal fraction

1 15%

2 7%

3 $12\frac{1}{2}$%

4 90%

© NIMI NOT TO BE REPUBLISHED

Material science - Types of metal, types of ferrous and non ferrous metals

Types of metals

The metals is of two types:

1 Ferrous metal 2 Non-ferrous metal

1 Ferrous metals : The metals that contains major part of iron and contain carbon are called ferrous metals such as pig iron, mild steel, nickel etc., they have iron properties such as rusting, magnetisations etc.

2 Non-ferrous metals : The metals that do not contains iron or carbon and do not have the property of iron are called non-ferrous metals such as copper, aluminum etc.

Ferrous and Non ferrous alloys

Alloying metals and ferrous alloys

An alloy is formed by mixing two or more metals together by melting.

For ferrous metals and alloys, iron is the main constituent metal. Depending on the type and percentage of the alloying metal added, the property of the alloy steel will vary.

Metals commonly used for making alloy steels

Nickel (Ni)

This is a hard metal and is resistant to many types of corrosion rust.

It is used in industrial applications like nickel, cadmium batteries, boiler tubes, valves of internal combustion engines, engine spark plugs etc. The melting point of nickel is 1450°C. Nickel can be magnetised. In the manufacture of permanent magnets a special nickel steel alloy is used. Nickel is also used for electroplating. Invar steel contains about 36% nickel. It is tough and corrosion resistant. Precision instruments are made of Invar steel because it has the least coefficient of expansion.

Nickel-steel alloys are available containing nickel from 2% to 50%.

Chromium (Cr)

Chromium, when added to steel, improves the corrosion resistance, toughness and hardenability of steel. Chromium steels are available which may contain chromium up to 30%.

Chromium, nickel, tungsten and molybdenum are alloyed for making automobile components and cutting tools.

Chromium is also used for electroplating components. Cylinder liners are chrome-plated inside so as to have wear resistance properties. Stainless steel contains about 13% chromium. Chromium-nickel steel is used for bearings. Chrome-vanadium steel is used for making hand tools like spanners and wrenches.

Manganese (Mn)

Addition of manganese to steel increases hardness and strength but decreases the cooling rate.

Manganese steel can be used to harden the outer surface for providing a wear resisting surface with a tough core. Manganese steel containing about 14% manganese is used for making agricultural equipment like ploughs and blades.

Silicon (Si)

Addition of silicon for alloying with steel improves resistance to high temperature oxidation.

This also improves elasticity, and resistance against corrosion. Silicon alloyed steels are used in manufacturing springs and certain types of steel, due to its resistance to corrosion. Cast iron contains silicon about 2.5%. It helps in the formation of free graphite which promotes the machinability of cast iron.

Tungsten (W)

The melting temperature of tungsten is 3380° C. This can be drawn into thin wires.

Due to this reason it is used to make filaments of electric lamps.

Tungsten is used as an alloying metal for the production of high speed cutting tools. High speed steel is an alloy of 18% tungsten, 4% chromium and 1% vanadium.

Stellite is an alloy of 30% chromium, 20% tungsten, 1 to 4% carbon and the balance cobalt.

Vanadium (Va)

This improves the toughness of steel. Vanadium steel is used in the manufacture of gears, tools etc. Vanadium helps in providing a fine grain structure in tool steels.

Chrome-vanadium steel contains 0.5% to 1.5% chromium, 0.15% to 0.3% vanadium, 0.13% to 1.10% carbon.

This alloy has high tensile strength, elastic limit and ductility. It is used in the manufacture of springs, gears, shafts and drop forged components.

Vanadium high speed steel contains 0.70% carbon and about 10% vanadium. This is considered as a superior high speed steel.

Cobalt (Co)

The melting point of cobalt is 1495°C. This can retain magnetic properties and wear- resistance at very high temperatures. Cobalt is used in the manufacture of magnets, ball bearings, cutting tools etc. Cobalt high speed steel (sometimes known as super H.S.S.) contains about 5 to 8% cobalt. This has better hardness and wear resistance properties than the 18% tungsten H.S.S.

Molybdenum (Mo)

The melting point of molybdenum is 2620°C. This gives high resistance against softening when heated. Molybdenum high speed steel contains 6% of molybdenum, 6% tungsten, 4% chromium and 2% vanadium. This high speed steel is very tough and has good cutting ability.

NOT TO BE REPUBLISHED

Cadmium (cd)

The melting point of cadmium is 320°C. This is used for coating steel components.

Alloying Metals and Non Ferrous Alloys

Non-ferrous Metals And Alloys

Copper and its alloys

Metals without iron are called non-ferrous metals. Eg. Copper, Aluminium, Zinc, Lead and Tin.

Copper

This is extracted from its ores 'MALACHITE' which contains about 55% copper and 'PYRITES' which contains about 32% copper.

Properties

Reddish in colour. Copper is easily distinguishable because of its colour.

The structure when fractured is granular, but when forged or rolled it is fibrous.

It is very malleable and ductile and can be made into sheets or wires.

It is a good conductor of electricity. Copper is extensively used as electrical cables and parts of electrical apparatus which conduct electric current.

Copper is a good conductor of heat and also highly resistant to corrosion. For this reason it is used for boiler fire boxes, water heating apparatus, water pipes and vessels in brewery and chemical plants. Also used for making soldering iron.

The melting temperature of copper is 1083° C.

The tensile strength of copper can be increased by hammering or rolling.

Copper Alloys

Brass

It is an alloy of copper and zinc. For certain types of brass small quantities of tin or lead are added. The colour of brass depends on the percentage of the alloying elements. The colour is yellow or light yellow, or nearly white. It can be easily machined. Brass is also corrosion-resistant.

Brass is widely used for making motor car radiator core and water taps etc. It is also used in gas welding for hard soldering/brazing. The melting point of brass ranges from 880 to 930°C.

Brasses of different composition are made for various applications.

Bronze

Bronze is basically an alloy of copper and tin. Sometimes zinc is also added for achieving certain special properties. Its colour ranges from red to yellow. The melting point of bronze is about 1005°C. It is harder than brass. It can be easily machined with sharp tools. The chip produced is granular. Special bronze alloys are used as brazing rods.

Bronze of different compositions are available for various applications.

Lead and its alloys

Lead is a very commonly used non-ferrous metal and has a variety of industrial applications.

Lead is produced from its ore 'GALENA'. Lead is a heavy metal that is silvery in colour when molten. It is soft and malleable and has good resistance to corrosion. It is a good insulator against nuclear radiation. Lead is resistant to many acids like sulphuric acid and hydrochloric acid.

It is used in car batteries, in the preparation of solders etc. It is also used in the preparation of paints.

Lead Alloys

Babbitt metal

Babbitt metal is an alloy of lead, tin, copper and antimony. It is a soft, anti-friction alloy, often used as bearings.

An alloy of lead and tin is used as 'soft solder'.

Zinc and its alloys

Zinc is a commonly used metal for coating on steel to prevent corrosion. Examples are steel buckets, galvanized roofing sheets, etc.

Zinc is obtained from the ore-calamine or blende.

Its melting point is 420° C.

It is brittle and softens on heating; it is also corrosion-resistant. Due to this reason it is used for battery containers and is coated on roofing sheets etc.

Galvanized iron sheets are coated with zinc.

Tin and tin alloys

Tin

Tin is produced from cassiterite or tinstone. It is silvery white in appearance, and the melting point is 231° C. It is soft and highly corrosion-resistant.

It is mainly used as a coating on steel sheets for the production of food containers. It is also used with other metals, to form alloys.

Example: Tin with copper to form bronze. Tin with lead to form solder. Tin with copper, lead and antimony to form Babbitt metal.

Aluminium

Aluminium is a non-ferrous metal which is extracted from 'BAUXITE'. Aluminium is white or whitish grey in colour. It has a melting point of 660° C. Aluminium has high electrical and thermal conductivity. It is soft and ductile, and has low tensile strength. Aluminium is very widely used in aircraft industry and fabrication work because of its lightness. Its application in the electrical industry is also on the increase. It is also very much in use in household heating appliances.

© NIMI NOT TO BE REPUBLISHED

Material science - Physical and mechanical properties of metals

Metal:

Metal is a mineral used in all types of engineering works such as machineries, bridges, aero planes etc., so we must have basic knowledge about the metals.

Understanding the physical and mechanical properties of metals has become increasingly important for a machinist since he has to make various components to meet the designed service requirements against factors, such as the raise of temperature, tensile, compressive and impact loads etc. A knowledge of different properties of materials will help him to do his job successfully. If proper material/ metal is not used it may cause fracture or other forms of failures, and endanger the life of the component when it is put into function.

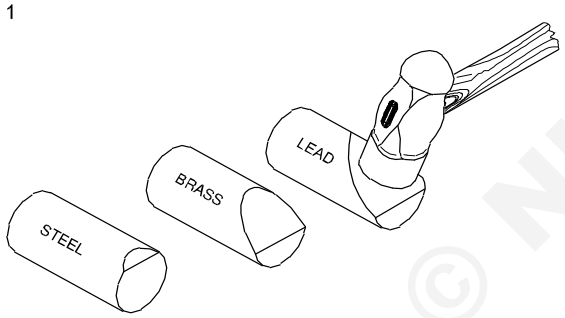

Fig 1

Fig 1 shows the way in which the metals get deformed when acted upon by the same load.

Note the difference in the amount of deformation.

Physical properties of metals

- Colour
- Weight/specific gravity
- Structure
- Conductivity
- Magnetic property
- Fusibility

Colour

Different metals have different colours. For example, copper is distinctive red colour. Mild steel is blue/black sheen.

Weight

Metals may be distinguished, based on their weights for given volume. Metals like aluminium lighter weight (Specific gravity 2.7) and metals like lead have a higher weight. (Specific gravity 11.34)

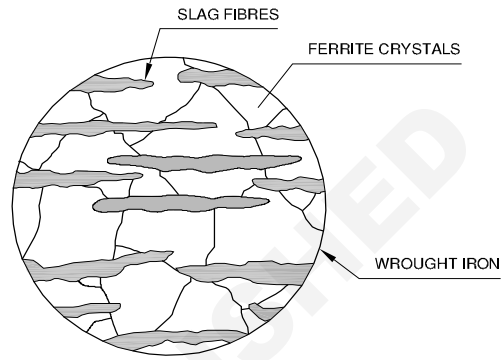

Fig 2

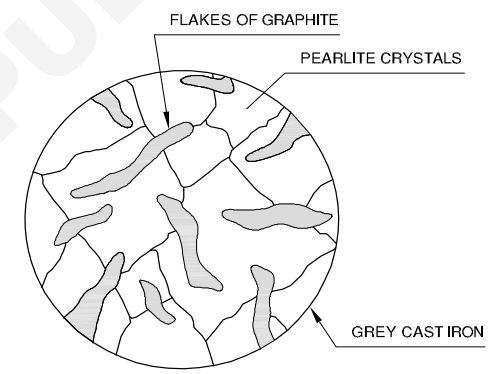

Fig 3

Structure (Figs 2&3)

Generally metals can also be differentiated by their internal structures while seeing the cross-section of the bar through a microscope. Metals like wrought iron and aluminium have a fibrous structure and metals like cast Iron and bronze have a granular structure.

FERRITE GIVES DUCTILITY AND SLAG FIBRES IMPROVE CORROSION RESISTANCE

FLAKES OF GRAPHITE REDUCE STRENGTH AND IMPROVE MACHINEABILITY

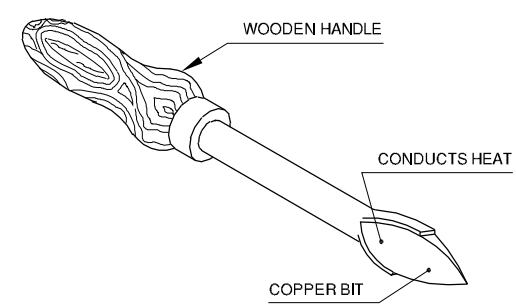

Fig 4

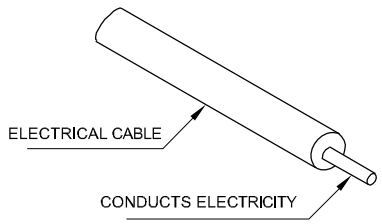

Fig 5

Conductivity (Figs 4&5)

Thermal conductivity and electrical conductivity are the measures of ability of a material to conduct heat and electricity. Conductivity will vary from metal to metal. Copper and aluminium are good conductors of heat and electricity.

© NIMI NOT TO BE REPUBLISHED

Magnetic property

A metal is said to possess a magnetic property if it is attracted by a magnet.

Almost all ferrous metals, except some types of stainless steel, can be attracted by a magnet, and all non-ferrous metals and their alloys are not attracted by a magnet.

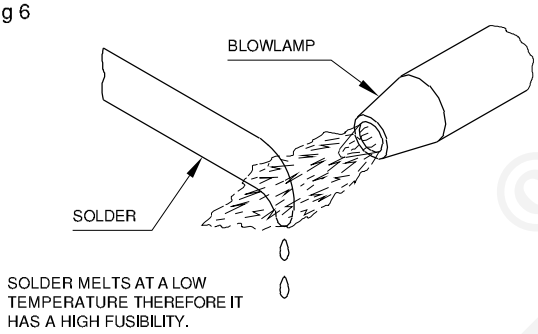

Fig 6

Fusibility (Fig 6)

It is the property possessed by a metal by virtue of which it melts when heat is applied. Many materials are subject to transformation in the shape (i.e) from solid to liquid at different temperatures. Lead has a low melting temperature while steel melts at a high temperature.

Tin melts at 232°C.

Tungsten melts at 3370°C.

Mechanical properties

- Ductility
- Malleability
- Hardness
- Brittleness
- Toughness
- Tenacity
- Elasticity

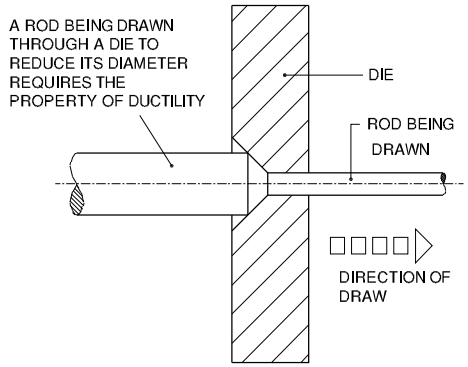

Fig 7

Ductility (Fig 7)

A metal is said to be ductile when it can be drawn out into wires under tension without rupture. Wire drawing depends upon the ductility of a metal. A ductile metal must be both strong and plastic. Copper and aluminium are good examples of ductile metals.

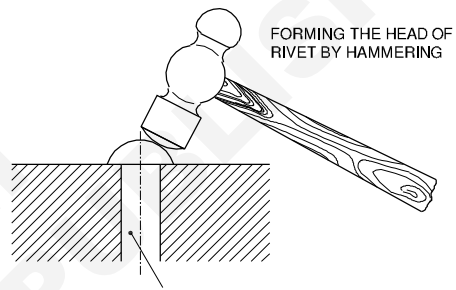

Fig 8

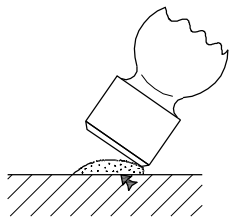

Fig 9

Malleability (Figs 8 and 9)

Malleability is the property of a metal by which it can be extended in any direction by hammering, rolling etc. without causing rupture. Lead is an example of a malleable metal.

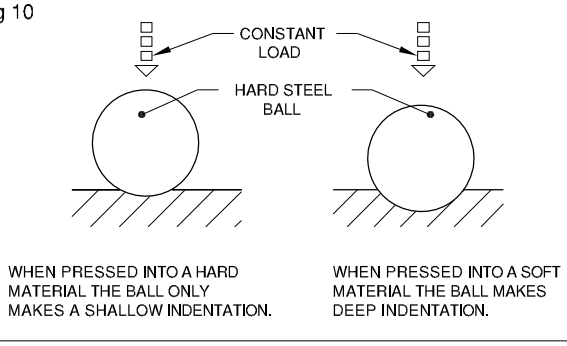

Fig 10

Hardness (Fig 10)

Hardness is a measure of a metal's ability to withstand scratching, wear and abrasion, indentation by harder bodies. The hardness of a metal is tested by marking by a file etc.

© NIMI NOT TO BE REPUBLISHED

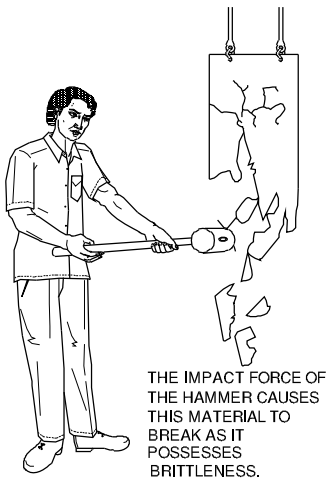

Fig 11

Brittleness (Fig 11)

Brittleness is that property of a metal which permits no permanent distortion before breaking. Cast iron is an example of a brittle metal which will break rather than bend under shock or impact.

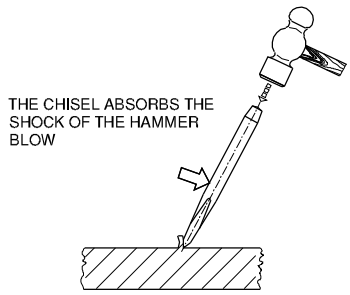

Fig 12

Toughness (Fig 12)

Toughness is the property of a metal to withstand shock or impact. Toughness is the property opposite to brittleness. Wrought iron is an example of a tough metal.

Tenacity

The tenacity of a metal is its ability to resist the effect of tensile forces without rupturing. Mild steel, Wrought Iron and copper are some examples of tenacious metals.

Elasticity

Elasticity of a metal is its power of returning to its original shape after the applied force is released. Properly heat-treated spring is a good example for elasticity.

© NIMI NOT TO BE REPUBLISHED

Material science - Introduction of iron and cast iron

Ferrous Metals

Metals which contain iron as a major content are called ferrous metals. Ferrous metals of different properties are used for various purposes.

Introduction of Iron, Cast Iron, wrought Iron and steel

The ferrous metals and alloys used commonly are:

- Pig-iron
- Cast Iron
- Wrought Iron
- Steels and Alloy steels

Different processes are used to produce iron and steel.

Pig-iron (Manufacturing process)

Pig-iron is obtained by the chemical reduction of iron ore. This process of reduction of the iron ore to Pig-iron is known as SMELTING.

The main raw materials required for producing Pig-iron are:

- Iron ore
- Coke
- Flux

Iron ore

The chief iron ores used are:

- magnetite
- hematite
- limonite
- carbonite.

These ores contain iron in different proportions and are naturally available.

Coke

Coke is the fuel used to give the necessary heat to carry on the reducing action. The carbon from the coke in the form of carbon monoxide combines with the iron ore to reduce it to iron.

Flux

This is the mineral substance charged into a blast furnace to lower the melting point of the ore, and it combines with the non-metallic portion of the ore to form a molten slag.

Limestone is the most commonly used flux in the blast furnace.

Properties and use of Pig-iron

Pig-iron is, therefore, refined and remelted and used to produce other varieties of iron and steel.

Cast Iron (Manufacturing process)

The pig-iron which is tapped from the blast furnace is the crude form of raw material for the cupola, and should be further refined for making castings. This refining is carried out in the cupola furnace which is a small form of a blast furnace.

Generally cupolas are not worked continuously like blast furnaces but are run only as and when required.

Cast Iron (Types)

Cast iron is an alloy of iron, carbon and silicon. The carbon content ranges from 2 to 4%.

Types of cast iron

The following are the types of cast iron.

- Grey cast iron
- White cast iron
- Malleable cast iron
- Nodular cast iron

Grey cast iron

This is widely used for the casting of machinery parts and can be machined easily.

Machine base, tables, slideways are made of cast iron because it is dimensionally stable after a period of aging.

Because of its graphite content, cast iron provides an excellent bearing and sliding surface.

The melting point is lower than that of steel and as grey cast iron possesses good fluidity, intricate casting can be made.

Grey cast iron is widely used for machine tools because of its ability to reduce vibration and minimize tool chatter.

Grey cast iron, when not alloyed, is quite brittle and has relatively low tensile strength. Due to this reason it is not used for making components subjected to high stress or impact loads.

Grey cast iron is often alloyed with nickel, chromium, vanadium or copper to make it tough.

Grey cast iron is weldable but the base metal needs preheating.

White cast iron

This is very hard and is very difficult to machine, and for this reason, it is used in components which should be abrasion-resistant.

White cast iron is produced by lowering the silicon content and by rapid cooling. When cooled in this manner, it is called chilled cast iron.

White cast iron cannot be welded.

© NIMI NOT TO BE REPUBLISHED

Malleable cast iron

Malleable cast iron has increased ductility, tensile strength and toughness when compared with grey cast iron.

Malleable cast iron is produced from white cast iron by a prolonged heat-treatment process lasting for about 30 hours.

Nodular cast iron

This is very similar to malleable cast iron. But this is produced without any heat treatment. Nodular cast iron is also known as: **Nodular Iron - Ductile Iron - Spheroidal Graphite Iron**

This has good machinability, castability, resistance to wear, low melting point and hardness.

Malleable and nodular castings are used for machine parts where there is a higher tensile stress and moderate impact loading. These castings are less expensive and are an alternative to steel castings.

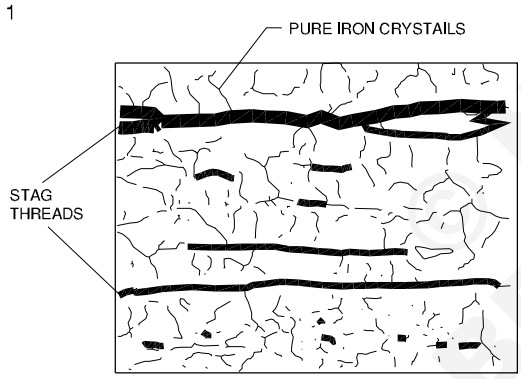

Fig 1

Wrought Iron (Manufacturing process) (Fig 1)

Wrought iron is the purest form of iron. The analysis of Wrought iron shows as much as 99.9% of iron. (Fig 1) When heated, wrought iron does not melt, but only becomes pasty and in this form it can be forged to any shape.

MICROSTRUCTURE OF WROUGHT IRON

Modern methods used to produce wrought iron in large quantities are the

– puddling process

– aston or Byers process

Steel

This is pure iron. Carbon content is more. Due to excessive carbon it is harder and tougher. Carbon content is from 0.15 to 1.5%. Besides there are other impurities like sulphur, phosphorous etc. are there which cannot be separated. This is hardened and tempered by heating it to a definite temperature and cooling it in oil or water.

The following methods are adopted for making different types of steel:

1 Cementation process 2 Crucible process

3 Bessemer process 4 Open hearth process

5 Electro thermo process 6 High frequency process.

Types of steel

Main two types of steel are:

1 Plain steel

2 Alloy steel

1 Plain steel. In this carbon and iron are mixed. According to the percentage of carbon plain steels are classified as:

A Low carbon steel

B Medium carbon steel

C High carbon steel

A Low carbon steel: It is also called mild steel. In this. the percentage of carbon is from 0.15%to0.25%. Due to less quantity of carbon is sufficiently soft and tolerates the strain. It can be put in different shapes through forging and rolling. This is not very hard or strong. This cannot be hardened or tempered by ordinary methods. Nuts, bolts, rivets, sheets, wires, T-iron and angle iron etc. are made out of it.

B Medium carbon steel: The carbon content is from 0.25% to 0.5%. Due to excess of carbon, it is harder and tougher than mild steel. The tenacity is more. This can be hardened or tempered. Various things are made by forging and rolling. This is used for making high tensile tubes, wires, agricultural implements, connecting rods, cam shafts, spanners, pulleys etc.

C High carbon steel: It has carbon content from 0.5% to 1.5%. It is very hard and wears least. This can be hardened by heat treatment. This can neither be cast nor rolled. This is very hard and tough. It acquires permanent magnetic properties. This is used for making pointed tools, springs, pumps, files, cutleries, cold chisels press die etc.

2 Alloy Steel

When the steel is mixed with other metals like vinoleum, manganese tungsten etc., it is called an alloy steel. Alloy steel has properties of its ingredients.

Types of Alloy Steel

Two types of alloy steel are:

A Low alloy steel

B High alloy steel

A Low Alloy steel: Besides carbon other metals are in lesser quantity. Its tensile strength is more. The welding can work on it. This can also be hardened and tempered. It is used in manufacturing various parts of an aeroplane and cam shaft etc.

B High Alloy Steel: Besides carbon it has a high percentage of the metals higher than low steel alloy. This is classified into following types:

NOT TO BE REPRODUCED

a **High Speed Steel:** It is also called high tungsten alloy steel because it has more quantity of tungsten. According to the quantity of tungsten it is classified into three types:

1 Tungsten 22%, Chromium4%, Vanadium 1%

2 Tungsten 18%, Chromium 4%, Vanadium 1%

3 Tungsten 14%, Chromium 4%, Vanadium 1%

Cutting tools are made out of it because it is very hard but becomes soft at low critical temperature. This temperature is raised out of cutting process of tool, then the cutting tool becomes useless and is unfit for work. But due to high percentage of tungsten it keeps working upto high temperature. It is used for cutting tools, drills, cutters, reamers, hacksaw blades etc.

b **Nickel Steel:** In this 0.3% carbon and 0.25 to 0.35% nickel is present. Due to nickel its tensile strength, elastic limit and hardness is increased. It does not catch rust. Its cutting resistance increases 6 times more than plain carbon and steel due to 0.35% nickel present in it. This is used for making rivets, pipes, axle shafting, parts of buses and aeroplanes. If 5% of cobalt is mixed with 30-35% nickel, it becomes invar steel. It is mainly used for making precious instruments.

c **Vanadium Steel:** It contains 1.5% carbon 12.5% tungsten, 4.5% chromium, 5% vanadium and 5% cobalt. Its elastic limit, tensile strength and ductility is more. It has strength to bear sharp jerks. It is mainly used to manufacture of tools.

d **Manganese Steel:** It is also called special high alloy steel. It contains 1.6 to 1.9% of manganese and 0.4 to 0.5% carbon. It is hard and less wear. It is not affected by magnet. It is used in grinders and rail points etc.

e **Stainless Steel:** Along with iron it contains 0.2 to 90.6% carbon, 12 to 18% chromium, 8% nickel and 2% molybdenum. It is used for making knives, scissors, utensils, parts of aeroplane, wires, pipes and gears etc.

Properties of stainless steel:

1 Higher corrosion resistance

2 Higher cryogenic toughness

3 Higher work hardening rate

4 Higher hot strength

5 Higher ductility

6 Higher strength and hardness

7 More attractive appearance

8 Lower maintenance

f **Silicon Steel:** It contains 14% of silicon. Its uses are multifarious according to the percentage of silicon. 0.5% to 1% silicon, 0.7 to 0.95% manganese mixture is used for construction work. 2.5 to 4% silicon content mixture is used for manufacturing electric motors, generators, laminations of transformers. In chemical industries 14% silicon content mixture is used.

g **Cobalt Steel:** High carbon steel contains 5 to 35% cobalt. Toughness and tenacity is high. It has magnetic property therefore used to make permanent magnets.

© NIMI NOT TO BE REPUBLISHED

Material science - Difference between iron & steel, alloy steel and carbon steel

Difference between iron and steel:

S.No	Basic distinction	Iron	Steel
1	Formation	Pure substance	Made up of iron and carbon
2	Types	Cast iron, Wrought iron and steel	Carbon steel and alloy steel
3	Rusting	Quickly gets oxidised and result in rust	Have different elements that protect from rusting
4	Surface	Its surface is rusty	Its surface stays shiny
5	Usage	Used in buildings,tools and automobiles	Used in buildings, cars, railways and automobiles
6	Existence	Available in nature	Has to be formed

Steel Plants in India

S.No	Name of the Steel plant	State
1	Tata Iron	Bihar
2	Indian Iron Steel	West Bengal
3	Vishweshvaraiah Iron Steel	Karnataka
4	Bhilai Steel Plant	Chhattisgarh
5	Durgapur Steel Plant	West Bengal
6	Alloy Steel Plant (Durgapur)	West Bengal
7	Bokaro Steel Plant	Bihar
8	Rourkela Steel Plant	Orissa
9	Salem Steel Plant	Tamilnadu
10	Visakhapatnam Steel Plant	Andhra Pradesh

Comparison of the Properties of Cast Iron, Mild Steel and steel

Property	Cast Iron	Mild Steel	Steel
Composition	Carbon contents from 2 to 4.5%	Carbon contents from 0.1 to 0.25%	Carbon contents from 0.5 to 1.7%
Strength	- High compressive strength - Poor tensile strength - Poor shearing strength	- Moderate compressive strength - Moderate tensile strength - High shearing strength	- High compressive strength - High tensile strength - High shearing strength
Malleability	Poor	High	High
Ductility	Poor	High	High
Hardness	Moderately hard and can be hardened by heating to hardening temperature and quenching	Mild	Hard
Toughness	Possesses poor toughness	Very tough with carbon content	Toughness varies
Brittleness	Brittle	Malleable	Malleable
Forgeability	Cannot be forged	Can be forged	Can be forged
Weldability	Cannot be welded with difficulty	Can be welded very easily	Can be welded
Casting	Can be easily cast	Can be cast but not easily	Can be cast
Elasticity	Poor	High	High

NOT TO BE REPUBLISHED © NIMI

Ferrous metals	Non Ferrous metals
1 Iron content is more	1 Iron content is missing
2 The melting point is high	2 The melting point is low.
3 This is of brown and black colour	3 This is of different colours
4 This catches rust	4 This doesn't catch rust.
5 This can be magnetised	5 This cannot be magnetised
6 This is brittle in cold state.	6 This becomes brittle in hot state.

Difference between cast Iron and steel

Cast Iron	Steel
1 Carbon content is high	Carbon content is less
2 Carbon is in free state	Carbon is mixed
3 Melting point is low	Melting point is high
4 It cannot be magnetised	It can be magnetised
5 Because it is brittle, it cannot be forged	In can be forged
6 It rusts with difficulty	It rusts quickly
7 It cannot be welded	It can be welded

Difference between metals and non-metals

Metals	Non Metals
Shiny	Dull
Usually good conductors of heat and electricity	Usually poor conductors of heat and electricity
Most are ductile	Not ductile
Opaque (opposite of 'transparent')	Transparent when as a thin sheet
Most are malleable	Usually brittle when solid
Form alkaline oxides	Form acidic oxides
Sonorous (make a bell -like sound when struck)	Not sonorous
Usually have 1-3 valence electrons	Usually have 4-8 valence electrons
Most corrode easily	
Usually high melting point (usually solid at room temperature except for mercury)	

Difference between Carbon steel and alloy steel

Carbon Steel	Alloy Steel
1 Melting point is low	Melting point is high
2 Easy to work	Hard to work
3 Uniform hardness is not obtained	Uniform hardness is achieved
4 Cutting tool blunt at high temperature during operation	Cutting tool does not blunt at high temperature during operation
5 Rust easily	Does not rust easily
6 Corrosion in acid	Does not corrosion in acid
7 Magnetically attracted	Not attractive by magnetism
8 Low cost	High cost

© NIMI NOT TO BE REPUBLISHED

Material science - Properties and uses of rubber and insulating materials

Properties and uses of rubber

Rubber

Rubber is an elastic material. It can be classified into

- Natural rubber
- Hard rubber
- Synthetic rubber

Natural rubber

It is obtained from the secretion of plants. It softens on heating, becomes sticky at 30°C and hardens at about 5°C.

Sulphur is added to rubber and the mixture is heated. This process is called vulcanising. By this process, stronger, harder and more rigid rubber is obtained. Further, it becomes less sensitive to changes of temperature and does not dissolve in organic solvents. Its oxidisation is also minimised by increasing its weathering properties.

By adding carbon black, oil wax, etc, the deformation properties are minimised. Rubber is moisture-repellent and possesses good electrical properties. The main disadvantages of the rubber are as given under.

- Low resistance to petroleum oils.
- Cannot be exposed to sunlight.
- Cannot be used for high-voltage insulation.
- Low operating temperature (as it becomes brittle and develops cracks at a temperature of 60°C)
- Sulphur in rubber reacts with copper. Hence, copper wires are to be tinned.

Hard rubber

By increasing the sulphur content and prolonged vulcanization, a rigid rubber product called hard rubber or ebonite is obtained. It possesses good electrical and mechanical properties.

Uses

It is used for battery containers, panel boards, bushing, ebonite tubes, etc.

Synthetic rubber

This is similar to natural rubber and is obtained from thermoplastic vinyl high polymers. Some of the important synthetic rubbers are:

- Nitrile butadiene rubber
- Butyl rubber
- Hypalon rubber
- Neoprene rubber
- Silicon rubber

Sl.No.	Name	Properties	Uses
1	Nitrite butadiene rubber	Good resilience, wear resistance, flexibility at low temperature, resistance to ageing, oxidation, low tensile strength, high thermal conductivity, low hygroscopicity	Automobile tyre inner tubes.
2	Butyl	It is attacked by petroleum oils, gases and alcoholic solvents. It has thermal and oxidation stability and high resistance to ozone.	Used as insulation in hot and wet conditions, used as tapes in repair work.
3	Hypalon rubber	Resistance to deterioration when exposed to sunlight and temperature (up to 150°C).	Used in jacketing of electric wires and cables
4	Neoprene rubber	Better resistance to ageing, oxidation and gas diffusion, better thermal conductivity and flame resistance, poor mechanical properties.	Used for wire insulation and cable sheating.
5	Silicon	High operating temperature (200°C) flexibility, moisture and corrosion resistance, resistance to oxidation, ozone, arcing, good insulating properties and thermal conductivity. It is a good insulator.	Insulation for power cables and control wires of blast furnace coke ovens, steel mills and nuclear power stations high frequency generators, boiler, airport lighting cranes.

© NIMI NOT TO BE REPUBLISHED

Insulating materials

Description

These are the materials which offer very high resistance to the flow of current and make current flow very negligible or nil. These materials have very high resistance - usually of may megohms (1 Megohm = 10^6 ohms) are centimetre cubed. The insulators should also posseses high dielectric strength. This means that the insulating material should not break down or puncture even on application of a high voltage (or high electrical pressure) to a given thickness.

Properties of insulators

The main requirements of a good insulating material are:

- High specific resistance (many megohms/cm cube) to reduce the leakage currents to a negligible value.
- Good dielectric strength i.e. high value of breakdown voltage (expressed in kilovolts per mm).
- Good mechanical strength, in tension or compression (It must resist the stresses set up during erection and under working conditions.)
- Little deterioration with rise in temperature (The insulating properties should not change much with the rise in temperature i.e. when electrical machines are loaded.)
- Non-absorption of moisture, when exposed to damp atmospheric condition. (The insulating properties, specially specific resistance and dielectric strength decrease considerably with the absorption of even a slight amount of moisture.)

Products and insulators

Insulators	Uses in electric field
1 Mica	In elements or winding (Slot insulation)
2 Rubber	Insulation in wires
3 Dry cotton	Winding
4 Varnish	Winding
5 Asbestos	In the bottom of irons and kettles, etc.
6 Gutta parcha	Submarine cables
7 Porcelain	Overhead lines insulators
8 Glass	-do-
9 Wood dry	Cross arms in overhead lines
10 Plastic	Wires insulation or switches body
11 Ebonite	Bobbin of transformer
12 Fibre	Bobbin making and winding insulation
13 Empire cloth	Winding insulation
14 Leathroid paper	-do-
15 Millimax paper	-do-
16 P.V.C.	Wire insulation
17 Bakelite	Switch etc. making, for insulation
18 Shellac	-do-
19 Slate	Making panel board
20 Paraffin Wax	Sealing

© NIMI NOT TO BE REPUBLISHED

Mass, Weight, Volume and Density - Mass, volume, density, weight and specific gravity

Mass

Mass of a body is the quantity of matter contained in a body. The unit of mass in F.P.S system is pound (lb), in C.G.S. system gram (gr) and in M.K.S and S.I systems kilogram (kg). 1ton which is 1000 kg is also used sometimes. The conversion factor is 1000. Three decimal places are shifted during conversion.E.g.1 ton = 1000 kg 1g = 1000mg.

m - mass of a body

g - acceleration due to gravity in metre/sec^2 = 9.81 m/sec^2

V - volume of the body

ρ - density (pronounced as `rho')

W or FG - weight or weight force

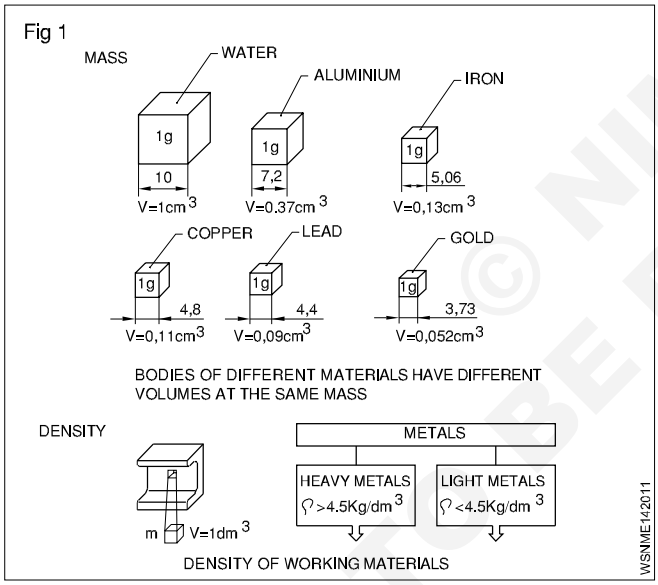

Fig 1

Mass (Fig 1)

Density

Density is the mass of a body per unit volume. Hence its unit will be gr/cm^3 or kg/dm^3 or ton/m^3.

$$\text{Density} = \frac{\text{mass}}{\text{volume}} = \frac{m}{v} = \rho$$

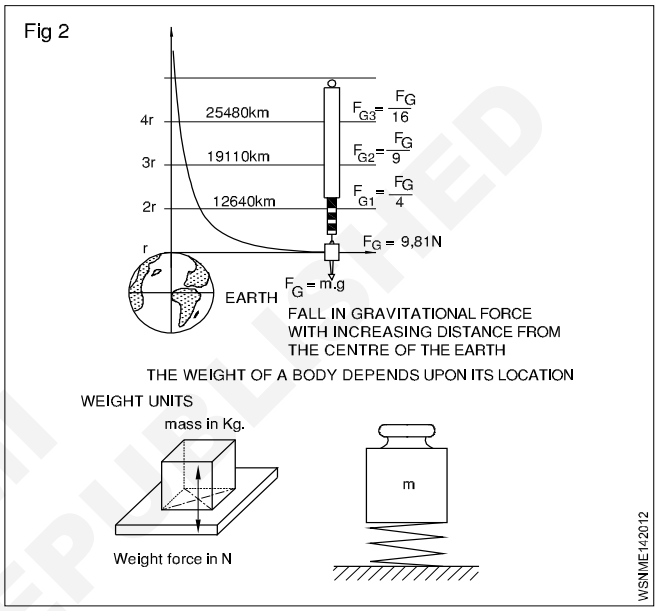

Fig 2

Weight (Fig 2)

Weight is the force with which a body is attracted by the earth towards its centre. It is the product of the mass of the body and the acceleration due to gravity. The weight of a body depends upon its location.

weight = *W* or *FG* = mass x gravitational force
= m x g

System	Absolute unit	Derived unit	Conversion
F.P.S. system	1 poundal	1 Lb wt	32.2 poundals (1 lb x 1 ft/sec^2 = 1 pound)
C.G.S. system	1 dyne 1 gr x 1 cm/sec^2	1 Gr.wt	981 dynes
M.K.S.	Newton	1 kg.wt	1 Newton =
S.I.system	Newton	Newton	1 kg x 1 m/sec^2

1 kg.wt = 9.81 Newton (approximately 10N) **1 Newton = 10^5 dynes.**

NOT TO BE REPUBLISHED © NIMI

Difference between mass and weight

S. No	Mass	Weight
1	Mass is the quantity of matter in a body (ie) measurement of matter in a body	Weight is measure of amount of force acting on mass due to acceleration due to gravity
2	It does not depend on the position or space	It depends on the position, location and space
3	Mass of an object will not be zero	Weight of an object will be zero if gravity is absent
4	It is measured using by physical balance	It is measured using by spring balance
5	It is a scalar quantity	It is a vector quantity
6	When immersed in water mass does not change	When immersed in water weight will change
7	The unit is in grams and kilogram	The unit is in kilogram weight, a unit of force

Mass and weight are different quantities.

Mass of a body is equal to volume x density.

Weight force is equal to mass x acceleration due to gravity.

Weight , Density and Specific gravity

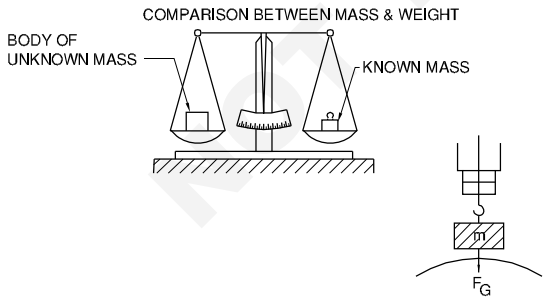

Fig 3

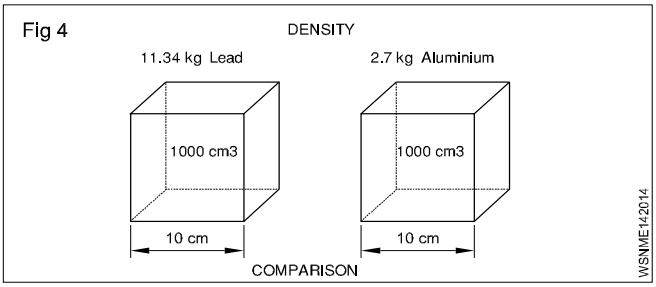

Fig 4

It is now seen that the mass of a substance is measured by its weight only without any reference to volume. But if equal weights of lead & aluminium, are compared the volume of lead is much smaller than volume of aluminium. So we can now say that lead is more dense than aluminium,. i.e In other words the density of lead is greater than aluminium. (Fig 3 & 4)

The relation of mass and volume is called density.

The density expresses the mass of volume E.g. 1 dm^3 of water has the mass of 1kg - thus the density of 1kg/dm^3 (Fig 2)

Unit

The density is measured as below

MKS/SI= Kg/m^3, CGS - 1 gm/cm^3 FPS–lbs/c ft

	Solids	gm/cc	Liquids	gm/cc
1	Aluminum	2.7	Water	1.00
2	Lead	11.34	Petrol	0.71
3	Cast iron	6.8 to 7.8	Oxygen	1.43
4	Steel	7.75 to 8.05	Diesel Oil	0.83

The specific gravity of a substance is also called its relative density.

Formula

Specific gravity (or) Relative density $= \frac{\text{Density of the substance}}{\text{Density of the water at } 4°C}$

$= \frac{\text{Mass of any volume of a substance}}{\text{Mass of an equal volume of water at } 4°C}$

Comparison Between Density And Specific Gravity (Relative Density)

Density	Relative density or Specfic gravity
Mass per unit volume of a substance is called its density	The density of substance to density of water at 4°C is its relative density
Its unit is gm per cu cm; lbs per cu.ft and kg/cubic meter	It has no unit of measurement simply expressed in a number
Density $= \frac{\text{Mass}}{\text{Volume}}$	Relative density $= \frac{\text{Densityof the substance}}{\text{Densityof water at } 4°C}$

	Solids	Sp.gy	Liquids	Sp.gy
1	Aluminium	2.72	Petrol	0.71
2	Lead	11.34	Battery acid	1.2 to 1.23
3	Cast iron	6.8 to 7.8	Water	1.00
4	Steel	7.82	Diesel Oil	0.83

From the above table, we can calculate the weight of any given volume of a substance (say Diesel oil) in any units provided we know the specific gravity of the substance. Also vice-versa for volume of density is known.

© NIMI NOT TO BE REPUBLISHED

Mass, Weight, Volume and Density - Related problems for mass, volume, density, weight and specific gravity

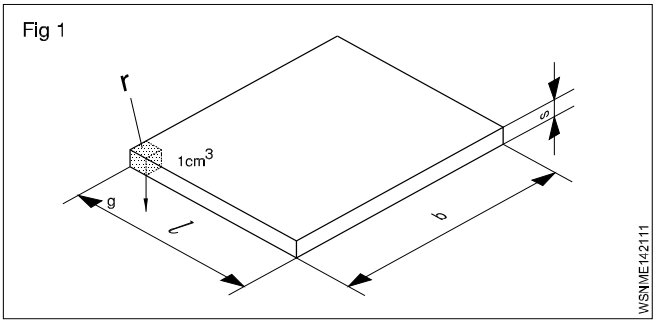

Fig 1

1 Calculate the mass in kg of a rectangular steel plate of dimensions 220 x 330 x 15 mm (Fig 1) (density of steel = 7.82 gm/cm^3)

Mass = Volume x density

= 22 x 33 x 1.5cm x 7.82 gm/cm^3

= 1089 cm^3 x 7.82 gm/cm^3

mass = 8.516 kg

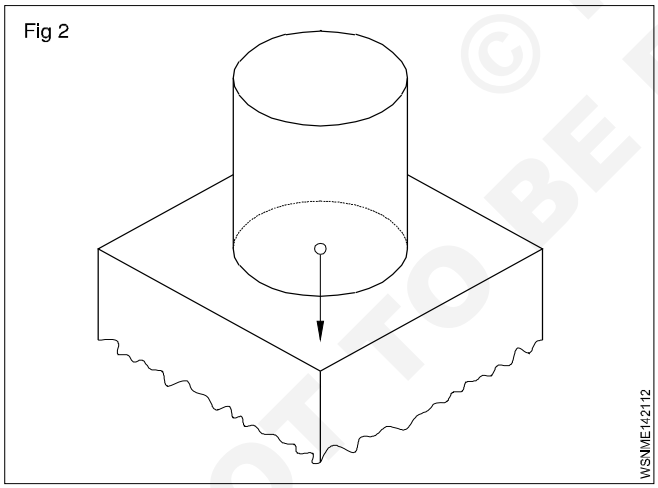

Fig 2

2 What is the weight in Newton if a storage container holds 250 litres of water and amount of water exert on the surface which it is standing? (Fig 2)

(1 litre of water = 1 kg of water)

Density of water 1 gm/cm^3 or 1 kg/dm^3

Acceleration due to gravity is taken as 10 metre/sec^2 (approximation).

Capacity = 250 litres = 250 dm^3 in volume.

Mass of water = volume x density of water

= 250 dm^3 x 1 kg/dm^3 = 250 kg

Weight extended = mass x acceleration due to gravity

= 250 kg x 10 metre/sec^2

= 2500 kg.metre/sec^2 = 2500 N($\because$ 1 kg.m/sec^2=1N)

3 A force of 15 dynes acting on a mass of `m' produces an acceleration of 2.5 cm/sec^2. Find the mass.

1 Gr. wt. = 981 dynes

$\therefore$ 15 dynes = $\frac{15}{981}$ Gr.wt

Force = m x acceleration produced by the force

$\therefore$ Gr.wt = mass x 2.5 cm/sec^2

$\therefore$ gr.cm/sec^2 = mass x 2.5 cm/sec^2

$\therefore$ mass = $\frac{15}{981 \times 2.5}$ grams = $\frac{\text{gm.cm/sec}^2}{\text{cm/sec}^2}$

mass = 0.00612 gram

4 A force of 2 N acts on a mass of 10 kg. Find the acceleration produced by the force on the mass.

Force = 2 N ($\because$ 1 N = 1kg.m/sec^2)

Force = mass x acceleration

$\therefore$ 2 kg.metre/sec^2 = 10 kg x acceleration produced

$\therefore$ 2 x 1 kg.metre/sec^2 = 10 kg x acceleration produced

$\therefore$ acceleration produced = $\frac{2}{10}$ metre/sec^2

= 0.2 metre/sec^2

5 Calculate the weight of a body having a mass of 1 kg if the acceleration due to gravity is 9.81 metre/sec^2

Weight force = mass x acceleration due to gravity

= 1 kg x 9.81 metre/sec^2

(1 kg.metre/sec^2 = 1 N)

$\therefore$ 9.81 kg metre/sec^2 = 9.81 N

In the examples solved the value of `g' is taken as 10 metre/sec^2, unless specifically mentioned otherwise.

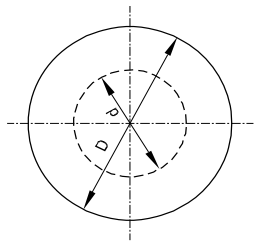

Fig 3

- The outside and inside diametres of a hollow sphere are 150 & 70mm respectively. Calculate its mass if the density of material is 7.5 gm/cm^3. (Fig 3)

Mass = Volume x Density

= Volume x 7.5 gm/cm^3

D= 150 mm = 15cm R= 7.5 cm

© NIMI NOT TO BE REPUBLISHED

d = 70mm = 7 cm r = 3.5 cm

$$\text{Volume} = \frac{4}{3}\pi\left(R^3 - r^3\right)\text{unit}^3$$

$$= \frac{4}{3}\pi(7.5^3 - 3.5^3)$$

=1587.5 cm^3

Mass = 1587.5 cm^3 X 7.5 gm/cm^3

= 11906.6 gm=11.9kg say 12kg

6 A car has a mass of 800 kg. Find out its weight force (Take 9.81 m/sec^2)

($\because$ 1N = 1kg.m/sec^2)

The Wt. force of a car=Mass of car x gravitational acceleration

= 800 x 9.81 N

= 7848 Newtons

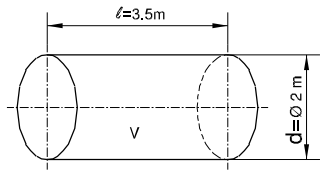

Fig 4

7 A cylindrical tank 2m dia x 3.5 m length is filled with petrol. Find the weight of petrol in Tonnes, Assume density of petrol 720 Kg/m^3. (Fig 4)

Volume of Tank

$$v = \pi r^2 l \text{ (or) } \frac{\pi d^2}{4} \text{ x } l \text{ unit}^3 = \frac{\pi \text{ x } 2^2}{4} \text{ x } 3.5 \text{ m}^3$$

3.14 x 3.5 m^3 = 10.99 m^3

Since 1 m^3 = 1000 litres

Volume of Tank = 10.99 x 1000 litres

Density of petrol = 720 Kg/m^3 .

Weight of Petrol in Kg =10.99x1000 litresx720Kg

= 720 x 10990 Kg

Weight of Petrol in Tonnes

(Metric Units) $= \frac{720X10990}{1000}$

Weight of Petrol = 7912.8 Tonnes

8 If the battery acid specific gravity is 1.3, and this is being filled up into a cylindrical tank. Find out its density.

(Density of water = 1 gm/cm^3)

Specific gravity or Relative density

$$= \frac{\text{Density of the substance}}{\text{Density of water at } 4°c}$$

Now, density of battery acid

= Specific gravity x Density of water

= 1.3 x 1 gm/cm^3

= 1.3 gm/cm^3

Determination of specific gravity of a substance

The specific gravity of a substance may be determined by

1 Archimedes Principle

2 Hydrometer

Archimedes Principle

Archimedes principle states that when a body is fully or partially immersed in a liquid, the amount of liquid displaced by the body is equal to the loss of weight of the body in the liquid.

Weight of a body in a liquid = total weight of the body

- weight of the liquid displaced by the body

This quantity if it is zero then the body will float. It is negative the body will rise up till the weight of liquid displaced by the immersed portion of the body is equal and equal to the weight of the body. If it is positive the body will sink. Specific gravity of solids soluble in water

$$= \frac{\text{weight of solid in air}}{\text{loss of weight of solid in water}}$$

specific gravity of solids soluble in water

$$= \frac{\text{weight of solid in air} \times \text{specific gravity of the liquid}}{\text{loss of weight of solid in which the solid is in solution}}$$

specific gravity of a liquid

$$= \frac{\text{loss weight of a solid in water}}{\text{loss of weight of the same solid in liquid}}$$

The solid chosen should be such that it is insoluble in both water and the liquid whose specific gravity is to be determined.

Example

1 An iron piece weighs 160 kgf in air and 133 kgf when it is fully immersed in water. Determine the volume and specific gravity of the iron piece.

Weight of the solid in air = 160 kgf
Weight of the solid in water = 133 kgf
$\therefore$ Loss of weight in water = 27 kgf

By Archimedes principle the loss of weight of a solid in water = volume of water displaced.

$\therefore$ Volume of water displaced = 27 cm^3

$\therefore$ Volume of the solid= 27 cm^3

$$\text{Density of the iron piece} = \frac{\text{mass of iron}}{\text{volume of the piece}}$$

© NIMI NOT TO BE REPUBLISHED

$$= \frac{160}{160-133} = \frac{160}{27} = 5.93$$

$$\text{Specific gravity} = \frac{\text{density of iron}}{\text{density of water}} = \frac{5.93}{1} = 5.93$$

Specific gravity of iron piece = 5.93

2 A metal piece weighs 6.5 kgf in air and 3.5 kgf in water. Find its weight when it is fully immersed in a liquid whose specific gravity is 0.8 and also the S.G of the metal.

Weight of metal piece in air = 6.5 kgf
Weight of metal piece in water= 3.5 kgf
∴ Loss of weight in water = 3.00 kgf (6.5 - 3.5)
∴ Specific gravity of metal

$$= \frac{\text{Weight of substance in air}}{\text{Loss of weight in water}} = \frac{6.5\text{kgf}}{3\text{kgf}} = 2.166$$

By applying the principle of Archimedes the above results are derived.

The weight of the metal piece in the liquid = W

∴ loss of weight of the metal in the liquid = 6.5 kgf - W

$$\text{Specific gravity of the liquid} = \frac{\text{loss of weight in liquid}}{\text{loss of weight of water}}$$

$$\therefore 0.8 = \frac{6.5\text{kgf} - W}{3\text{kgf}}$$

∴ W = 6.5 kgf - 3 kgf x 0.8 = 4.1 kgf

∴ loss of weight of the metal in the liquid = 4.1 kgf.

By using a hydrometer, the specific gravity of a liquid is determined. The most common type of hydrometer is the Nicholson's hydrometer which is a variable weight but constant immersion type.

Specific gravity of a liquid

wt. of hydrometer+ wt. required to sink the hydrometer in the liquid to a fixed mark
---
wt. of hydrometer+ wt. required to sink the hydrometer in water up to the same mark

3 A piece of wood having 80cc volume, when floated on water remains 60cc volume above water. Find the weight of the water displaced.

Water displaced = Immersed volume

Immersed volume = volume of wood - volume of wood above water level

= 80 - 60 = 20cm^3

Weight of water displaced = volume x density of water

= 20 x 1 = 20 grams

Sl.No	Substance	Density gm/cc
1	Aluminium	2.7
2	Cast Iron	6.8 - 7.8
3	Copper	8.92
4	Gold	19.32
5	Iron	7.86
6	Lead	11.34
7	Nickel	8.912
8	Silver	10.5
9	Steel	7.75 - 8.05
10	Tin	7.31
11	Zinc	7.14
12	Diamond	3.51
13	Bismuth	9.78
14	Brass	8.47
15	Phosphrous Bronze	8.7 - 8.9
16	Ice	0.93
17	Air	0.0013
18	Mercury	13.56
19	Petrol	0.71
20	Diesel	0.83
21	Kerosene	0.78 - 0.81
22	Water	1.0

NOT TO BE REPUBLISHED © NIMI

Assignment

1

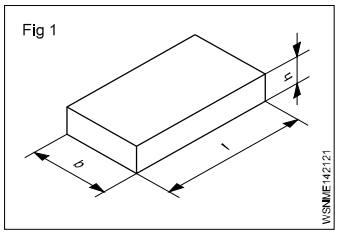

l = 1800 mm

b = 65 mm

h = 12 mm

ρ = 7.85 g/cm³

m = _____ kg

2

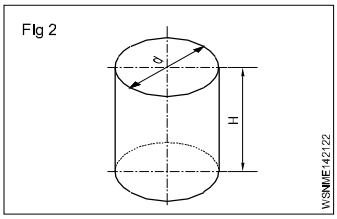

Capacity = 36 litres

d = 32 cm

H = _____ cm

3

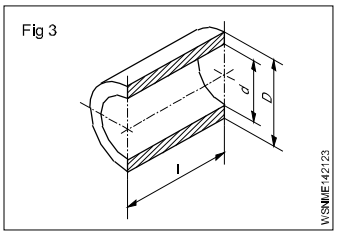

D = 74 mm

d = 68 mm

l = 115 mm

ρ = 8.6 gm/cm³

m = _____ gms

4

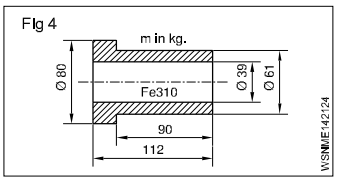

D_1 = 80 mm

D_2 = 61 mm

d = 39 mm

L = 112 mm

l = 90 mm

ρ = 7.85 gm/cm³

m = _____ kg

5

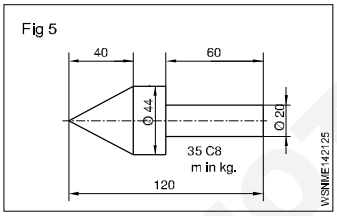

D = 44 mm

d = 20 mm

L = 120 mm

l_1 = 60 mm

l_2 = 40 mm

ρ = 7.85 gm/cm³

m = _____ kg

6

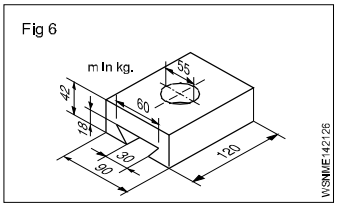

L = 120 mm

B = 90 mm

b_1 = 60 mm

b_2 = 30 mm

d = 55 mm

H = 42 mm

h = 18 mm

ρ = 7.85 gm/cm³

m = _____ kg

7

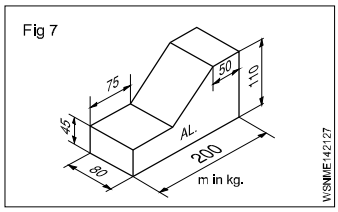

L = 200 mm

l_1 = 75 mm

l_2 = 50 mm

B = 80 mm

H = 110 mm

h = 45 mm

ρ = 2.7 gm/cm³

m = _____ kg

8

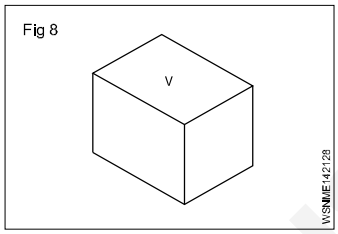

V = 320 cm³

ρ = 8.9 gm/cm³

g = 9.80665 metre/ sec²

m = _____ kg

FG = _____ N

9

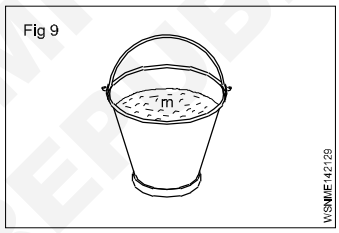

Capacity = 35 litres

g = 10 metres/sec²

FG = _____ N

10

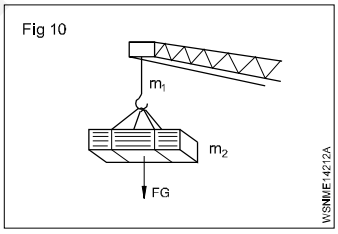

(m_1) mass of chain = 150 kg

Total FG = 8 KN

Load = _____ N

mass m_2 = _____kg

11

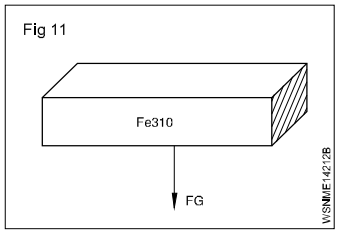

W (FG) = 22.5 N

V (volume) = _____

12

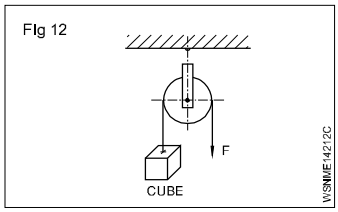

F = 250 d N

side of cube = _____ mm

(cubical counter weight balances `F')

© NIMI NOT TO BE REPUBLISHED

Heat & Temperature and Pressure - Concept of heat and temperature, effects of heat, difference between heat and temperature, boiling point & melting point of different metals and non-metals

Heat

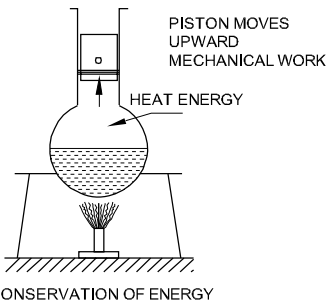

Fig 1

It is a form of energy. Heat energy can be transformed into other forms of energies. Heat flows from a hotter body to a colder body. (Fig 1)

Units of heat

Calorie: It is the quantity of heat required to raise the temperature of 1 gram of water through 1°C.

BTHU: It is the quantity of heat required to raise 1 lb of water through 1°F. (British thermal unit).

C.H.U; It is the quantity of heat required to raise 1 lb of water through 1°C.

Joule : S.I. Unit (1 Calorie = 4.186 joule)

Effects of heat

- Change in temperature
- Change in size
- Change in state
- Change in structure
- Change in Physical properties

Specific heat

The quantity of heat required to raise the temperature of one gm of a substance through 1^0C is called specific heat. It is denoted by the letter 's'.

Specific heat of water	= 1
Aluminium	= 0.22
Copper	= 0.1
Iron	= 0.12

Thermal capacity:

It is the amount of heat required to raise the temperature of a substance through 1^0C is called the thermal capacity of the substance.

Thermal capacity = ms calories.

Calorific value: The amount of heat released by the complete combustion of unit quantity of the fuel (Mass or volume) is known as calorific value of fuels.

Water equivalent

It is the mass of water which will absorb the same amount of heat as the given substance for the same temperature rise. Water equivalent = Mass of the substance x specific heat of the substance.

Therefore water equivalent = ms

Types of heat

1 Sensible heat

2 Latent heat

1 Sensible heat

Sensible heat is the heat absorbed or given off by a substance without changing its physical state. It is sensible and can be absorbed by the variation of temperature in the thermometers.

2 Latent heat

The heat gained or given by the substance during a change of state (from solid to liquid to gas) is called latent heat or hidden heat. The heat absorbed or given off does not cause any temperature change in the substance.

Types, 1. Latent heat of fusion of solid

2. Latent heat of vaporisation of solid.

1 Latent heat of fusion of solid

The amount of heat required per unit mass of a substance at melting point to convert it from the solid to the liquid state is called latent heat of fusion of solid. Its unit is cal/gram.

Latent heat of fusion of ice

The amount of heat required to convert per unit mass of the ice into water at 0^0C temperature is called latent heat of fusion of ice.

Latent heat of fusion of ice(L) = 80 cal/gram

2 Latent heat of vaporisation of liquid

The amount of heat required to vaporise a unit mass of liquid at its boiling point is called latent heat of vaporisation.

Latent heat of vaporisation of water or latent heat of steam

The amount of heat required to convert into steam of a unit mass of water at its boiling point (100^0C) is called latent heat of vaporisation of water or latent heat of steam.

Latent heat of steam(L) = 540 cal/gram

© NIMI NOT TO BE REPUBLISHED

Temperature

It is the degree of hotness or coldness of a body. The temperature is measured by thermometers.

Difference between heat and temperature

Heat	Temperature
1 It is a form of energy.	This tells the state of heat.
2 Its unit is calorie.	Its unit is degree.
3 Heat is measured by calorimeter.	Temperature is measured by thermometer.
4 By adding quantity of heat of two substances their total heat can be calculated.	By adding two temperatures we cannot find the temperature of the mixture.
5 By heating a substance the quantity of heat is increased regardless of increase in temperature.	Two substances may read the same temperature though they might be having different amount of heat in them.

Boiling point

Any substance starts turning into a gas shows the temperature at which it boils this is known as the boiling point. The boiling point of water is 100^0C.

Melting point

The temperature at which any solid melts into liquid or liquid freezing to solid is called the melting point of substance. ` The melting point of ice is 0^0C.

List of melting point and boiling point of metals and Non -metals

Metals and Non-metals	Melting point °C	Boiling point °C
Aluminium	660.25	2519
Argon	-189.19	-185.85
Arsenic	817	614
Barium	729	1897
Beryllium	1287	2469
Bromine	-7.1	58.8
Cadmium	321.18	767
Calcium	839	1484
Carbon (diamond)	3550	4827
Carbon (graphite)	3675	4027
Chlorine	-100.84	-34.04
Cobalt	1495	2927
Copper	1084.6	2562
Gold	1064.58	2856
Helium	-	-268.93
Hydrogen	-259.98	-252.87
Iodine	113.5	184.3
Iridium	2443	4428
Iron	1535	2861
Lead	327.6	1749
Lithium	180.7	1342
Magnesium	650	1090

Metals and Non-metals	Melting point °C	Boiling point °C
Manganese	1246	2061
Mercury	-38.72	357
Molybdenum	2617	4639
Nickel	1453	2913
Nitrogen	-209.86	-195.79
Oxygen	-226.65	-182.95
Phosphorus (white)	44.1	280
Plutonium	640	3228
Potassium	63.35	759
Radium	700	1737
Silicon	1410	3265
Silver	961	2162
Sodium	98	883
Sulfur	115.36	444.6
Tin	232.06	2602
Titanium	1660	3287
Tungsten (wolfram)	3422	5555
Uranium	1132	4131
Zinc	419.73	907

© NIMI NOT TO BE REPUBLISHED

Heat & Temperature and Pressure - Transmission of heat - Conduction, convection and radiation

Transmission of Heat

Heat is a form of energy and is capable of doing work. Heat flows from a hot body to a colder body or from a point of high temperature to a point of low temperature. The greater is the temperature difference the more rapidly will be the heat flow. Heat is transmitted in three ways.

1 Conduction

2 Convection

3 Radiation

Conduction (Fig 1)

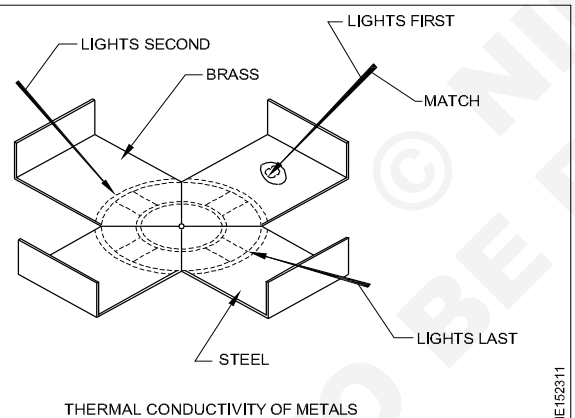

Fig 1

Conduction is the name given to the transmission of heat energy by contact. The heat source is in contact with the Conductor. (metal rod). The rod is in contact with a thermometer. Due to Conduction heat is transferred from the heated end to the free end. In general good electrical conductors are also good heat conductors and good electrical insulators are also good heat insulators. A good heat insulator does not necessarily withstand high temperature.

Convection (Fig 2)

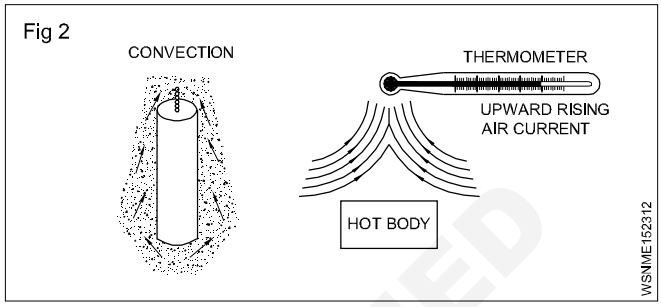

Fig 2

Convection is the name given to the transmission of heat energy by the up-ward flow. When heated, the fluid (liquid/gas) becomes less dense and because of its mobility, is displaced upwards, by a similar but colder and more dense fluid. e.g., The domestic hot water system, The cooling system in motor cars.

Radiation (Fig 3)

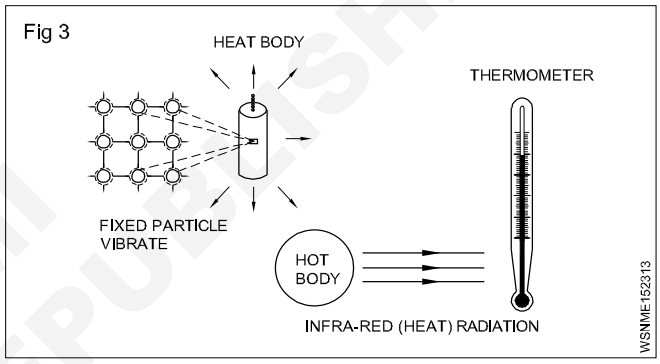

Fig 3

Heat is radiated or transmitted from one object to the other in space without actually being in contact, by means of electro-magnetic waves. These waves are similar to light waves and radio waves. They can be refracted by lenses and reflected by mirrors. This radiation is called infrared. It requires no medium to carry the radiation. (e.g) The heat of the sun travels through the space.

Transmission of heat takes place in three ways Conduction, Convection and Radiation.

Expansion due to heat

When a solid, liquid or gaseous substance is heated, it expands and volume is increased. Similarly when it is cooled, it contracts (shrinks) and volume is decreased.

E.g : small gaps are left in between the lines of railway track to allow for expansion during summer. If this is not done, the rails would expand and bend there by causing derailment of trains.

Except a few substances, all solids, liquids and gases expand. For the same amount of heat given, the expansion of liquids is greater than solid and expansion of gas is more than liquid.

Volume of water is reducing while heating from 0^0C to 4^0C. After that volume is increasing. The data at 4^0C of water will be taken as reference point for any calculations relating with water.

© NIMI NOT TO BE REPUBLISHED

Heat & Temperature and Pressure - Co-efficient of linear expansion and related problems with assignments

Expansion of solids

A solid substance shows the following types of expansion when heated.

1 Linear expansion

2 Superficial expansion

3 Cubical expansion

1 Linear expansion

When a solid is heated, its length increases. This is called linear expansion. It depends upon the material, original length and change in temperature.

Co-efficient of linear expansion

The co-efficient of linear expansion is the change in length per unit original length per degree rise in temperature. It is represented by α (Alpha).

Length of the solid at $t_1{}^0C = l_1$

Length of the solid at $t_2{}^0C = l_2$

Change in Temperature $= t_2 - t_1{}^0C$

Change in length $= l_2 - l_1$

$$\alpha = \frac{l_2 - l_1}{l_1 \times (t_2 - t_1)}$$

$$\alpha = \frac{l_2 - l_1}{l_1 t}[t_2 - t_1 = t]$$

$$\left.\begin{array}{l}\text{Co-efficient of}\\ \text{linear expansion}\end{array}\right\} = \frac{\text{Change in length}}{\text{Original length x change in temperature}}$$

Increased length $l_2 - l_1 = \alpha l_1 t$

Final length $l_2 = l_1(1 + \alpha t)$

2 Superficial expansion

When a solid is heated, its area increases is called superficial expansion.

Co-efficient of superficial expansion

The increase in area per unit original area per degree rise in temperature is called co-efficient of superficial expansion. It is represented by β (Beta).

Co-efficient of superficial

Expansion = 2 x linear expansion

$$\beta = 2\alpha$$

3 Cubical expansion

When a solid is heated, its volume increases is called cubical expansion.

Co-efficient of cubical expansion

The increase in volume per unit original volume per degree rise in temperature. It is represented by γ (Gama).

Co-efficient of cubical expansion

= 3 x linear expansion

$$\gamma = 3\alpha$$

Examples

Find the co-efficient of linear expansion. If an 8 metre long metal rod is heated from 30⁰C to 80⁰C. So that it may produce an elongation of 0.84 mm.

Initial length (l) = 8m

Increased length = 0.84 mm

Increased temperature(t) = 80 - 30 = 50⁰C

$$\left.\begin{array}{l}\text{Co-efficient of linear}\\ \text{expansion}(\alpha)\end{array}\right\} = \frac{\text{Increased length}}{\text{Initial length} \times \text{Increased temp}}$$

$$= \frac{0.84}{8000 \times 50}$$

$$= \frac{0.84}{400000}$$

$$= 2.1 \times 10^{-6} /^0C$$

If iron bridge is 100 metre long at 0⁰C. What will be the length of bridge if the temperature is 40⁰C and the co-efficient of linear expansion is 12 x 10^{-6} per degree.

Initial length of iron bridge = 100 m

Increased temperature = 40 - 0 = 40⁰C

$$\left.\begin{array}{l}\text{Co-efficient of linear}\\ \text{expansion}(\alpha)\end{array}\right\} = \frac{\text{Increased length}}{\text{Initial length} \times \text{Increased temp}}$$

$$12 \times 10^{-6} = \frac{\text{Increased length}}{100 \times 40}$$

$$\text{Increased length} = \frac{12}{1000000} \times 100 \times 40$$

$$= 0.048 \text{ m}$$

Iron bridge at 40⁰C = 100 + 0.048 = 100.048 m

The length of a metal rod is 100 cm at 30⁰C and 100.14 cm at 100⁰C. Calculate the co-efficient of linear expansion and the rod length in 0⁰C.

Initial length at 30⁰C = 100 cm

Final length at 100⁰C = 100.14 cm

Increased length = 0.14 cm

Increased temperature = 100 - 30 = 70⁰C

© NIMI NOT TO BE REPUBLISHED

$$\left.\begin{array}{l}\text{Co-efficient of linear}\\ \text{expansion}(\alpha)\end{array}\right\} = \frac{\text{Increased length}}{\text{Initial length} \times \text{Increased temp}}$$

$$= \frac{0.14}{100 \times 70}$$

$$= \frac{14}{100 \times 70 \times 100}$$

$$= \frac{2}{100000}$$

$$= 2 \times 10^{-5}$$

To find the length at 0^0C

$$l_1 = l_0 (1 + \alpha t)$$

$$100 = l_0 (1 + 2 \times 10^{-5} \times 30)$$

$$100 = l_0 (1 + 0.0006)$$

$$l_0 = \frac{100}{1 + 0.0006}$$

Length at 0°C = 99.94 m

Find the change in length of metallic rod 100 cm long, when its temperature is increased from 25^0C to 40^0C and the co-efficient of linear expansion is 10 x 10^{-6} / ^{0}C.

Initial length = 100 cm

Increased temperature = 40 - 25 = 15^0C

Co-efficient of linear expansion (α) = 10 x $10^{-6}/^0$C

$$\left.\begin{array}{l}\text{Co-efficient of linear}\\ \text{expansion}(\alpha)\end{array}\right\} = \frac{\text{Increased length}}{\text{Initial length} \times \text{Increased temp}}$$

$$10 \times 10^{-6} = \frac{\text{Increased length}}{100 \times 15}$$

Increased length = 10 x 10^{-6} x 100 x 15

$$= \frac{10 \times 100 \times 15}{1000000}$$

$$= \frac{15}{1000} = 0.015\text{cm}$$

Find out the temperature that the rod will extend by 0.54 mm in linear direction when a piece of metal rod is 2.5 metre long in 20^0 C and the co-efficient of linear expansion is 10.4 x 10^{-6} per degree centigrade.

Initial length = 2.5 m = 2500 mm

Increased length = 0.54 mm

Initial temperature = 20^0C

Co-efficient of linear expansion (α) = 10.4 x 10^{-6}

$$\left.\begin{array}{l}\text{Co-efficient of linear}\\ \text{expansion}(\alpha)\end{array}\right\} = \frac{\text{Increased length}}{\text{Initial length} \times \text{Increased temp}}$$

$$10.4 \times 10^{-6} = \frac{0.54}{2500 \times \text{Increased temp}}$$

$$\text{Increased temperature} = \frac{0.54}{2500 \times 10.4 \times 10^{-6}}$$

$$= \frac{0.54 \times 1000000}{2500 \times 10.4}$$

$$= \frac{5400}{260} = 20.77\ ^0\text{C}$$

Final temperature = 20 + 20.77

= 40.77^0C

Assignment

Co-efficient of linear expansion

1 Calculate the co-efficient of linear expansion of rod. If rod is found to be 100m long at 20^0C and 100.14m long at 100^0C.

2 Find the change in length if the co-efficient of linear expansion of rod is 0.00024/°C and the temperature of a rod of 3.6m length is raised by 120^0C,

3 Find the change in length if the co-efficient of linear expansion of rod is 0.00024/^{0}C. If the temperature of a rod of 6m length is raised by 120^0C,

4 Find the increase in length 100 cm iron rod if the temperature raise from 40^0C to 90^0C. The co-efficient of linear expansion of the iron is 10x$10^{-6}/^0$C

5 If micrometer reading is standardised at 15^0C. What will be the true reading of the micrometer if the reading taken at 35^0C is 20.20 mm?

The co-efficient of linear expansion of material of micrometer is 11 x $10^{-6}/^0$C.

© NIMI NOT TO BE REPUBLISHED

Heat & Temperature and Pressure - Problem of heat loss and heat gain with assignments

Mixing of heat

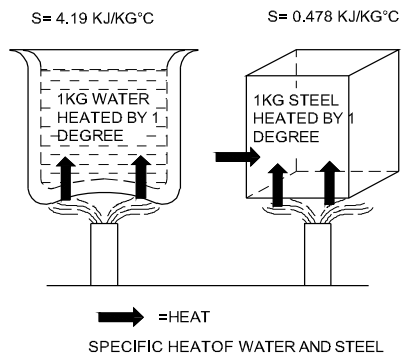

Fig 1

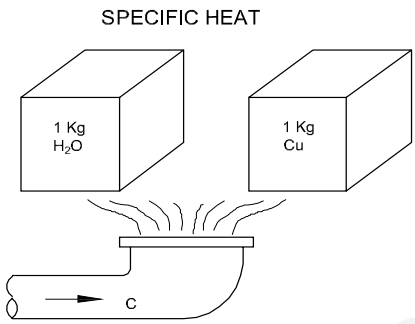

Fig 2

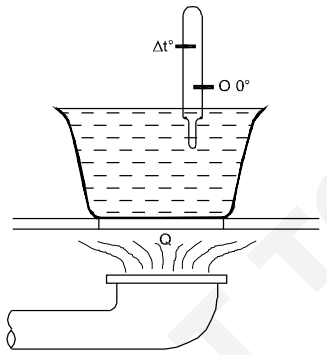

Fig 3

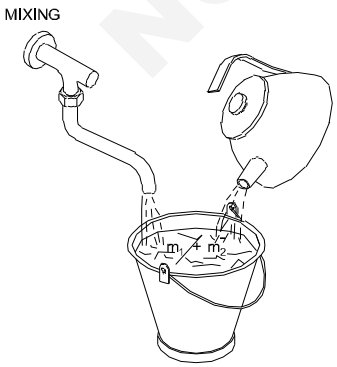

Fig 4

m_1 - Mass of first substance

s_1 - specific heat of first substance

m_2 - mass of 2nd substance

s_2 - specific heat of 2nd substance

t_m - temperature of mixture

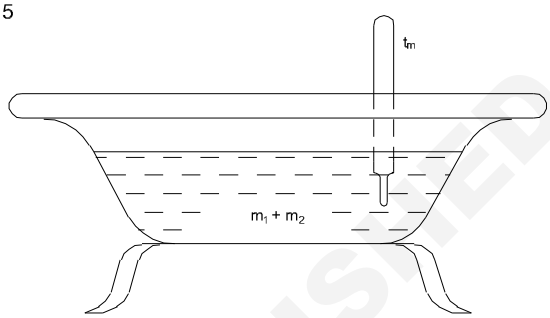

Fig 5

m - mass

Q - Quantity of heat

δt/Δt - temperature difference

t_m - temperature of the mixture.

Unit of amount of heat

The derived unit for the amount of heat in S.I. unit is 1 joule (j).

Specific heat

It is also expressed as the amount of heat required to raise the temperature of unit mass of a substance through 1°C. In S.I. unit in order to heat a mass of 1 kg of water through 1°C,

the amount of heat needed or the

mechanical equivalent of heat = 4186 joules

= 4.2 kj/kg°C.

Quantity of heat needed for a substance to rise the temperature

The amount of heat needed for heating 1 kg of the substance through 1°C is equal to the specific heat of the substance 's'. For heating a mass of 'm' kg of the substance to attain a temperature difference of t,

the quantity of heat needed = $m \times s \times \Delta t$

Therefore Q = $m \times s \times \Delta t$.

Mixing

When there is an exchange of temperatures, there is an exchange in the amount of heat. When hotter bodies involve with colder substances, heat transference takes place from hotter substances to the colder substances until the mixture or both the substances acquire the same temperature.

© NIMI NOT TO BE REPUBLISHED

Heat lost by the bodies at higher temperature

= Heat gained by the bodies at lower temperature and hence the total amount of heat of the component substances

= amount of heat in the mixture.

Heat loss by hot substance =

Heat gained by colder substance

'S' of the amounts of component heat =

amount of heat in the mixture

$$m_1 \times s_1 \times t_1 + m_2 \times s_2 \times t_2 = (m_1 s_1 + m_2 s_2)tm.$$

Example

A bath tub contains 40 litres of water at 15°C and 80 litres of water at 60°C is poured to it. What is the temperature of the mixture.

$$m_1 \times s_1 \times t_1 + m_2 \times s_2 \times t_2 = (m_1 s_1 + m_2 s_2)tm.$$

$$\therefore 40\text{ kg} \times \frac{4.2\text{ kj}}{\text{kg°C}} \times 15°\text{C} + 80\text{ kg} \times \frac{4.2\text{ kg}}{\text{kg°C}} \times 60°\text{C}$$

$$= \left(40\text{kg} \times \frac{4.2\text{kj}}{\text{kg}^0\text{C}} \times 15 + 80\text{kg} \times \frac{4.2\text{kj}}{\text{kg}^0\text{C}} \times 60\right) t_m$$

Temperature of the mixture $t_m = \frac{22680}{120 \times 4.2}{}^0\text{C} = 45^0\text{C}$

Examples

A container contains 25 kg of water. Initial temperature of container and water is 25⁰C. Calculate the heat required to heat the water to the boiling temperature of water. Assume water equivalent of container = 1 kg.

Mass of the water (m)	= 25 Kg.
Initial temperature of water and container	= 25⁰C
Final temperature of water and container	= 100⁰C
Increased temperature (t)	= 100 - 25
	= 75⁰C
Water equivalent (m s)	= 1 Kg.
Required amount of heat to container	= m s t
	= 25 x 1 x 75
	= 1875 K.cal.
Required amount of heat to container	= m s t
	= 1 x 75
	= 75 K.cal.
Total required amount of heat	= 1875 + 75
	=1950 K.cal.

300 gram of water at 25°C is mixed with 200 gram of water at 85⁰C. Find out the final temperature of the mixture assuming that no heat escapes.

i)

Weight of water	= 300 gram
Initial temperature	= 25⁰C
Final temperature	= Assume 'X'
Temperature gained	= x - 25⁰C

ii)

Mass of water	= 200 gram
Initial temperature	= 85⁰C
Temperature lost	= 85⁰C - x
Heat gained by 300 gram water	= m s t
	= 300 x 1 x (x - 25)
	= 300 x -7500 cal.
Heat lost by 200 gram water	= m s t
	= 200 x 1 x (85 - x)
	= 17000 - 200 x cal.
Heat gained	= Heat lost
300 x -7500	= 17000 - 200 x
300 x + 200 x	= 17000 + 7500
500 x	= 24500

$$x = \frac{24500}{500} = 49°\text{C}$$

Final temperature = 49⁰C

20gm of common salt at 91⁰C immersed in 250 gram of turpentine oil at 13⁰C. The final temperature is found to be 16⁰C. If the specific heat of turpentine oil is 0.428. Calculate the specific heat of common salt.

Mass of the salt(m)	= 20 gram
Initial temperature(t)	= 91⁰C
Mass of the turpentine(m)	= 250 gram
Initial temperature(t)	= 13⁰C
Specific heat of turpentine(s)	= 0.428
Final temperature of mixture	= 16⁰C
Heat gained by turpentine(Q)	= m s t
	= 250 x 0.428 x (16-13)
	= 250 x 0.428 x 3
	= 321 calories.
Heat lost by salt (Q)	= m s t
	= 20 x s x (91-16)
	= 20 x s x 75
	= 1500 s calories
Heat lost	= Heat gained
1500 s	= 321

$$s = \frac{321}{1500}$$

Specific heat of salt = 0.214

NOT TO BE REPUBLISHED © NIMI

Mixing of Heat

1

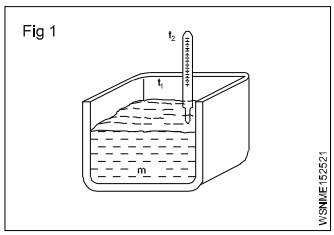

m = 120 litres
t_1 = 20°C
t_2 = 85°C
s = 4.2
Q = _____ kj

2

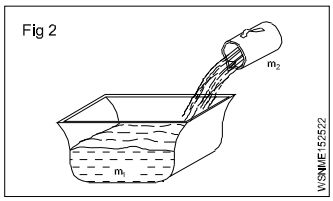

m_1 =80 litres of water
m_2 =40 litres of water
t_1 = 10°C
t_2 = 70°C
t_m = _____ °C

3

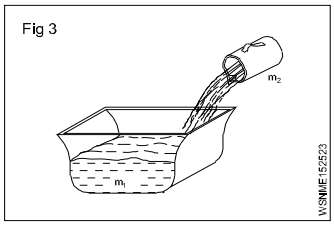

m_1 = 25 litres of water
t_1 = 12°C
t_2 = 70°C
t_m = 33.75°C
m_2 = _____ litres

4

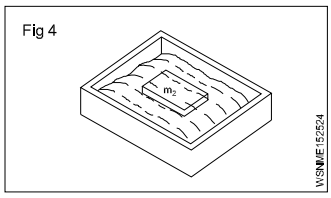

m_1 = 100 kg of water
t_1 = 12°C
m_2 = 50 kg of steel
t_2 = 600°C

$S_1 = 4.2 \frac{kj}{Kg°C}$

$S_2 = 0.46 \frac{kj}{Kg°C}$

Rise in temperature =_____°C of water

5

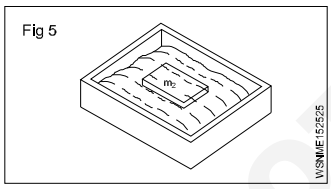

m_1 = 250 litres of water
m_2 = 150 kg of steel
t_1 = 15°C
t_m = 70°C
t_2 = _____ °C

6

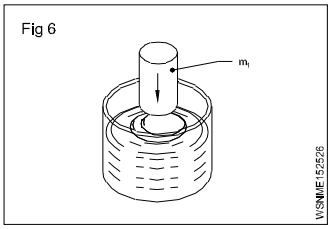

m_1 = 20 litres of machine oil
m_2 = 30 kg of steel
t_2 = 160°C
t_m = 60°C

density of oil

$= 0.91 \frac{gr}{cm^3}$

t_1 = _____ °C

7

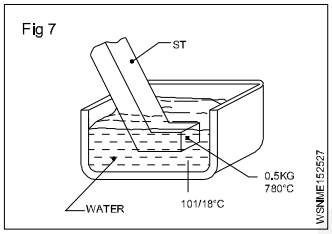

m_1 = 10 litres

$S_1 = 4.2 \frac{kj}{Kg°C}$

$S_2 = 0.46 \frac{kj}{Kg°C}$

m_2 = 0.5 kg
t_1 = 18°C
t_2 = 780°C
Rise in temperature =___°C of water

Heat loss and heat gain

1 Calculate the amount of heat required to raise the temperatureof 85.5 g. of sand from 20^{0}C to 35^{0}C. Specific heat of sand = 0.1

2 How much quantity of heat will be rejected in one hour, if the rate of flow of water is 11 kg/min and the raise of temperature of water is 12^{0}C.

3 Find out its specific heat. If we require 510 calories to raise the temperature of 170/ gm of material 50^{0}C to 80^{0}C.

4 Calculate the specific heat of metal piece. If 500gm metal piece at 300^{0}C is dropped in 5 kg of water. Its temperature raises from 30^{0}C to 75^{0}C (There is no heat loss).

5 Find out the final temperature of mixture, assuming that no heat escapes. If 310gm of water at 20°C is mixed with 210gm of water at 80°C.

6 What will be the resultant temperature of the mixture, when 100gm of water at 40^{0}C is added to the mixture. If copper calorimeter contains 80 gm of water at 20^{0}C. The water equivalent of calorimeter is 20 gm.

NOT TO BE REPUBLISHED © NIMI

Heat & Temperature and Pressure - Thermal conductivity and insulators

Insulating materials: Heat will flow from high temperature to low temperature. Heat flow by radiation, conduction and convection method through the wall, door, ceiling and glass door to the refrigerated space.

The material which restricts such heat flow is called insulating materials

Properties of insulating materials

- It has low conductivity
- Resistance to fire
- Less moisture absorption
- Good rigidity
- Odourless
- Vapour permeability
- Light in weight

Selection of insulating material: The following factors are the prime importance in the selection of a proper insulating material.

- **Low thermal conductivity**: Thermal conductance value of a material is a measure of its effectiveness to allow the flow of heat through it by conduction, obviously an insulating material should have a very low thermal conductivity.
- Resistance to fire.
- Mechanical strength
- Low moisture absorption capacity
- Easy to lay
- Cost
- Easy of handling

Low cost

Types of insulating materials

Glass wool, PUF, Cork sheet, Thermocole, Insulating foil, fiber glass.

Types of insulating materials: Basic types of insulating materials are inorganic fibrous or cellular materials. Example, glass wool, slag wool ceramic products, asbestos, etc. Organic fibrous materials, cork, cotton, rubber foam, saw dust, rice husk, polystyrene, polyurethane, phenotherm, etc. The type and form available as the applications of various insulations as follows.

Glass wool: Available as semi-rigid, resin bonded slabs/ sheets of different densities -higher density gives strength and lower conductivity but allows vapour transmission. Available with foil or other coverings.

Cork: Compressed and moulded into a rigid block, light but strong, can be cut easily with a saw, resists water but allows relatively high rate of water vapour transmission.

Expanded polystyrene (Thermocole): it is available as a rigid board, beads, moulded into shape for pipe/curved surface, can be cut easily with a saw, light weight allows relatively low vapour transmission.

Polyurethane: available as a rigid board, flexible board, liquid can be sprayed on surfaces and allowed to foam, can be used for in site applications.

Wood shaving/Saw dust: It needs good supporting compartment, can easily settle down. Fairly high conductivity absorbs moisture/water.

Phenotherm: Available slabs with different facings, and as performed pipe sections, can be easily cut with a saw.

Insulting materials and properties/specifications:

There are many insulating materials used in refrigeration and air conditioning field. For our water tank only few of them were in use.

Now-a-days the following insulating materials were in broad use.

- Thermocole
- Glasswool/Tar felt
- Puf
- Fiberglass

Thermocole: It is one of the insulting materials in normal use. It is available in low and high density. This is available in various thicknesses ranging 0.25" to 5".

Thermocole is available in various shapes (moulded) of necessity.

Thermocole allows (Characteristically) low transmission of vapour, thereby heat entry through is cut short. This may vary with its low/high density.

It can be cut very easily even with knife to a required shape. Thermocole withstands cool/heat for a longer time.

The 'K' factor of an insulation material follows (thermocole).

Thermocole -0.20 btu/hr Ft2 deg.f°/inch

Fibreglass: Also one of the insulating materials used for is manufactured from inorganic materials (sand, dolomite, limestone). Glass fibre insulation does not shrink due to temperature variation.

This insulation materials used for higher temperatures also upto 450°C (842°F).

Fibreglass products does not absorb moisture from the ambient air.

Glass wool: Normally glass wool material is heavily thin weighted object in layers, soft (touching). It comes off in various sizes (thickness from 0.5" to 2.5". it comes in white, yellow colours mixed up with broken glass pieces.

© NIMI NOT TO BE REPUBLISHED

Handling glass wool is hazardous and harmful (if it is breathed). Always it is advisable to handle glass wool with gloves and goggles (eye) while working on it. It also comes off in various densities.

Glass wools are of two types of uses. One type of glass wool used for low temperature refrigeration/air conditioning purpose. The other type is used for boiler materials (heat prevention) purposes.

The 'K' factor of insulation material:

Glasswool: 0.230-.27 Btu/Hr ft2 deg. F°/inch.

Puf: The other mode of insulating materials used in water cooler at the evaporator tank's external body.

For this kind of insulation two chemicals used namely isocyanide-R11., Both available in liquid form in bottles (for lesser capacities) and cans (for higher capacities).

Both the liquids (chemicals) should always kept cool. When both of them added in a container and stirred in few minutes it becomes foamy (initially with thin and becomes thicker and becomes hard (sticks with the unit).

We should be careful that there is no air gap in the tank covered. It foams out with high density and uneven finish at the outer level.

Puf (materials) insulations are widely used by our manufacturer's for their products as it keeps the temperature for a longer period.

The main disadvantage of the insulation is as soon as the chemicals are mixed and stirred it should be poured over the evaporator coil (or) outside the evaporator tank within the shortest period. If the time exceeds the solution starts framing at the container itself and becomes useless.

The evaporator tank should be covered well with wooden/ steel boards with required gaps for insulation tightened all the corners well giving small gaps to pour the solution.

Method of laying duct insulation: when there is no chance of moisture condensation on the duct, glass wool can be used. Since it is economical and fire resistant. However if moisture condensation can occur greater care should be exercised in case of glass wool. First a uniform coat of bitumen is applied to the duct surface and the wool is stuck to the bitumen. The insulation is then covered with a polythene sheet which acts as a vapour barrier. The surface can be plastered after spreading chicken wire mesh as reinforcement.

Expanded polystyrene can be laid easily as it is rigid. Bitumen is applied on the duct and the insulation is stuck joints are also sealed with bitumen. No separate vapour barrier is needed other than a coat of bitumen. The insulation can be finished with cement and plaster or metal cladding.

Purpose of false ceiling: The conditioned air arrives through the ducts at the supply air diffusers and enters the conditioned space. Most diffusers are attached to the false ceiling and a variety of diffusers are available for different air spreading needs. The return air grills will be fixed to the false ceiling. The false ceiling prevents mixing of conditioned air and return air.

Return air usually flow into the plenum or return air box through grill placed in the false ceiling. Since substantial amount of energy goes into the air in the first place. It is a practice to recycle the air. The air is therefore brought back to the air conditioning. Plant room it is common to route the return air through the gap between the false ceiling and the main ceiling. A space referred to as a plenum, the false ceiling is also known as a return air duct.

© NIMI NOT TO BE REPUBLISHED

Heat & Temperature and Pressure - Concept of pressure - Units of pressure, gauge pressure and gauges used for measuring pressure

Concept of pressure

Continuous physics force exerted on or against an object by something in contact with it.

Definition

Pressure is an expression of force exerted on a surface per unit area, i.e., the force applied is perpendicular to the surface of object per unit area.

$$\text{Pressure} = \frac{\text{Force}}{\text{Area}} = \frac{\text{Newton}}{\text{sq.meter}} = P = \frac{F}{A} \text{N/m}^2$$

As the amount of gas increases assuming the volume of chamber and the temperature remain constant the pressure increases.

Unit: Standard unit and also the S.I. unit of pressure is Pascal (Pa) and Metric unit of pressure is Bar.

1 Pascal is defined as a force of one newton per square metre

i.e., 1 Pascal = 1 N/m^2

1 Bar = 10^5 N/m^2

Pressure units in different systems

British unit FPS	Pounds per square inch	lb/in^2
Metric units CGS	Gram per square centimetre	g/cm^2
MKS	Kilogram per square metre	kg/m^2
International units SI	Newtons per square metre circuits SI	N/m^2

Types of Pressure

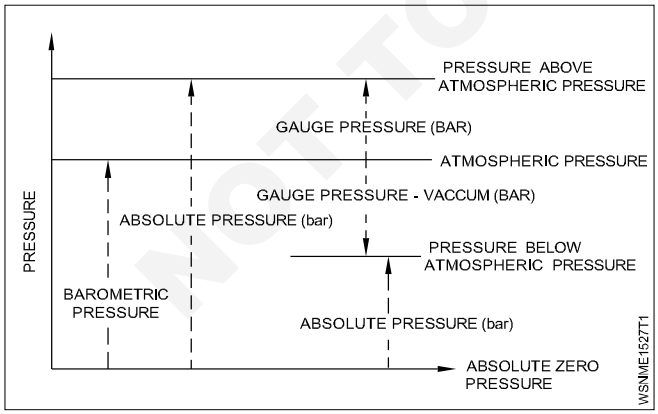

1 Absolute pressure

2 Atmosphere pressure

3 Gauge pressure

Measuring Instruments

I Manometers

a Simple manometer

i Piezometer

ii 'U' tube manometer

iii single column manometer

b Differential manometer

i 'U' tube differential manometer

ii Inverted 'U' tube manometer

II Mechanical Gauges

a Diaphragm pressure gauge

b Bourdon's tube pressure gauge

c Dead weight pressure gauge

d Bellows pressure gauge

Example

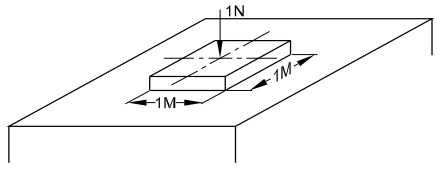

Fig 1

A liquid gives force of 100 N over an area of 2m^2. What is the pressure?

Force = 100 N

Area = 2 m^2

Pressure = ?

$$P = \frac{F}{A} = \frac{100}{2}$$

$$= 50 \text{ N/m}^2$$

CONCEPT OF PRESSURE

Unit of pressure N/m^2, 1 N/m^2 = 1 pascal.

This unit is too small (Pressure of a fly on a area of 1 cm^2). Hence 'bar' is introduced as the unit of pressure. 1 bar = 10^5 pascal.

$$10^5 \text{ P}_a = 10^5 \frac{\text{N}}{\text{m}^2} = 10 \frac{\text{N}}{\text{cm}^2} = 1 \text{ bar}$$

1 bar = 1000 mbar. [SI unit of Pressure is Pascal (Pa) and Metric unit of Pressure is bar]

Properties of Pressure

1 Liquid pressure increase with depth.

2 Liquid pressure depends upon the density of the liquid

3 The pressure is same in all directions about a point in liquid at rest

4 Upward pressure at a point in a liquid is equal to downward pressure

© NIMI NOT TO BE REPUBLISHED

Pascal's Law

A French scientist, Pascal stated that the pressure applied at any point in liquid, at rest is transmitted equally in all directions. This is known as Pascal' law.

Applications of Pascal's law

Pascal's law is applied in many devices like the siphon, hydraulic press, hydraulic lift, brahma press, air compressor, rotary pump and hydraulic brake. These hydraulic machines are based on the principle of transmission of pressure in liquids.

Principle of Hydraulic press

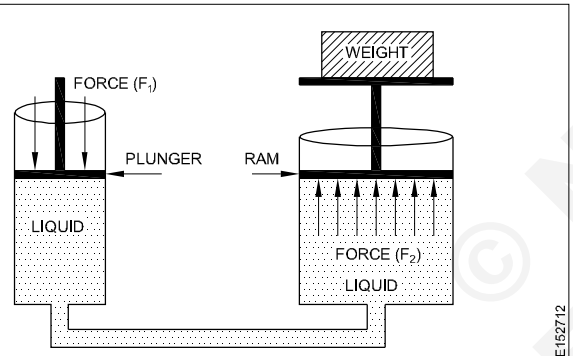

Fig 2

Two cylinders having different cross sectional area are connected to each other by a horizontal connecting tube. The apparatus is filled with a liquid. The two cylinders are fitted with air tight piston .

By giving a small input force on a plunger of a small cross sectional area cylinder a large output force are produced on the ram of large cross sectional area cylinder. According to Pascal's law, small input pressure exerted on plunger is transmitted by the liquid to the ram without any loss. Therefore a small force can be used to lift a much large force or weight. (Fig 2)

PRINCIPLE OF HYDRAULIC PRESS

$$\frac{\text{Force on plunger(F)}}{\text{Plunger area(a)}} = \frac{\text{Weight on the ram(W)}}{\text{Ram area(A)}}$$

$$\frac{F}{a} = \frac{W}{A}$$

Weight on the ram (W) = $\frac{FxA}{a}$

Properties of Air

- Actually speaking, air is a mixture of gases. Air is invisible, colourless, odourless, and tasteless.
- Composition: The main constituents of air by volume are 78% nitrogen, 21% oxygen, and 1% other gases such as argon and carbon dioxide.
- The gaseous layer of air around the earth is known as atmosphere

Pressure Relationship

1 **Gauge pressure:** It is defined as the pressure which is measured with the help of a pressure measuring instrument in which the atmospheric pressure is taken an datum. The atmospheric pressure on the scale is marked a zero.

2 **Vacuum pressure:** It is defined as the pressure below the atmospheric pressure.

Mathematically:

i) Absolute pressure = Atmospheric pressure + Gauge pressure

$P_{ab} = P_{atm} + P_g$

ii) Absolute pressure = Atmospheric pressure – Vacuum pressure

$P_{ab} = P_{atm} - P_{vacc}$

iii) Vacuum pressure = Atmospheric pressure – Absolute pressure

1 Atmospheric pressure = 76 cm of mercury = 33.91 ft of water

= 76 x 13.6 gm/cm^2

= 76 x 13.6 x 10^{-3} kg/cm^2

= 76 x 13.6 x 10^{-3} x 9.8 N/cm^2

= 10.13 N/cm^2

= 1.013 bar

= 1013 mbar [1 bar = 1000 mbar]

1 Pascal = 1 N/m^2

1 bar = 10^5 Pascal = 10^5 N/m^2 = 10 N/cm^2

1 bar = 0.986923 atmosphere

1 millibar = 0.01 N/cm^2 = 10^{-2} N/cm^2

1 atmospheric Pressure (FPS) = 14.7 Pound/inch^2 (psi)

1 atmospheric Pressure (Metric) = 1.0336 Kg/cm^2

1 atmospheric Pressure (Metric) = 1.014 x 10^6 dyne/cm^2

Effects of altitude on atmospheric pressure

Atmospheric pressure changes according to altitude a tabulation is shown here with variations.

For every 11 meter above sea level drop in air pressure is 1.3 m bar.

For every 1000 ft above sea level drop in air pressure is 1" Hg (mercury)

S. No.	Place	Unit of Pressure	Mercury column	Inch units
1	Sea level	1013 m bar	750 mm	14.7 psi
2	520 metres above sea level	951.5 m bar	700 mm	13.7 psi

NOT TO BE REPUBLISHED © NIMI

Pressure gauges

They are instruments or devices used to measure the pressure of liquid steam or gas contained in a vessel. There are also known as mark meters.

Types of manometers

- Open tube
- Closed tube
- Differential type
- Inverted type

Mechanical pressure gauges

- Bourdon's pressure gauge
- Diaphragm pressure gauges
- Dead weight pressure gauges

Open tube manometer (Fig 3)

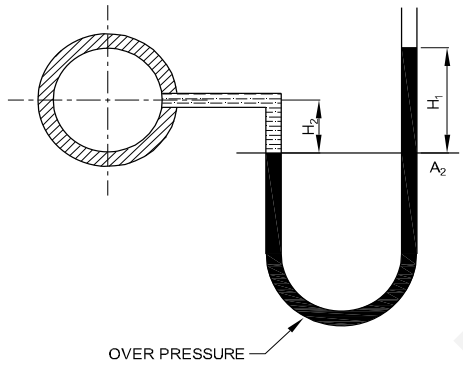

Fig 3

OPEN TUBE MANOMETER (OVER PRESSURE)

It is more suitable to measure pressure in vessels which is having little variation to atmospheric pressure. It is a 'u' shaped tube containing mercury having its one end connected to the vessel container in which the liquid is there whose pressure is to be determined. The other end is open. The manometer will show a difference in both the limbs of the tube when the pressure inside the vessel is more or less than the air pressure outside.

For a barometer reading with reference to an atmospheric pressure of 1 bar we have

$P_a = 1 + P_o$ (shown in Fig 3)

$P_a = 1 - P_u$ (shown in Fig 4)

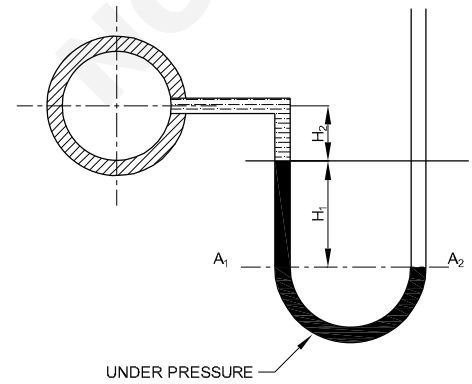

Fig 4

OPEN TUBE MANOMETER (UNDER PRESSURE)

Example (Fig 5)

A manometer is connected to an air pressure tank and it indicates an over pressure of 615 mm pressure head. The external air pressure is 1015 mbar. Calculate the absolute pressure in bar and in Pascal (Fig 5).

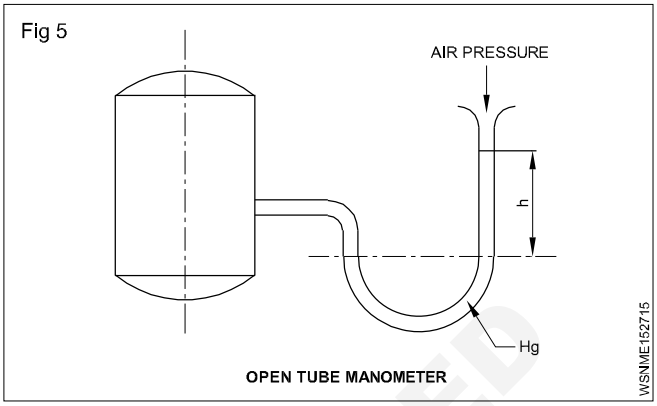

Fig 5

OPEN TUBE MANOMETER

Absolute Pressure = External Air Pressure + Over Pressure

P_a = 1015 mbar + 100 mbar x 615 mm/750 mm

= 1835 mbar

P_a = 1.835 bar = 1.835 x 10^5 Pascal

If the barometer reading is in mm, it is always necessary to convert into m bar.

Pressure and Vacuum gauges

Bourdon tube pressure gauges (Fig 6)

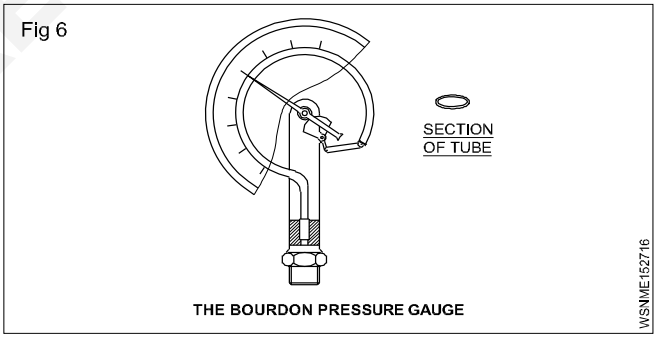

Fig 6

THE BOURDON PRESSURE GAUGE

In I.C. Engines, Bourdon tube pressure gauges are widely employed for measurement of pressure, temperature and vacuum. In these gauges, a Bourdon tube which is a tempered, one is used and it attempts to straighten out under pressure and temperature and contact under vacuum.

The working is briefly described here refer to figure. A phosphor bronze tube or elliptical cross section is used and bent to an arc of a circle. The free end of the tube is sealed under internal pressure (or temperature), it attempts to straighten out. During this process, it operates sector, pinion and needle which indicates pressure or temperature over a calibrated dial. The entire unit is mounted on a casing and covered with glass and frame and around it.

Vacuum gauges

These are also of Bourdon tube type gauges where the tube attempts to contract under vacuum thus recording vacuum of the engine in mm Hg (millimeters of mercury)

NIMI NOT TO BE REPUBLISHED

A reading of 760 mm Hg is prefect vacuum (zero absolute pressure)

A zero of say 300 mm Hg means to say that 300 mm of vacuum is equivalent to (760-300) 460 milliHg absolute pressure.

- Vacuum gauges are often used by service mechanics to find out the mechanical condition of the engine and whether valves, ignition timing and carburetor setting are correct and carry out fine adjustments to obtain the best performance of the engine.
- **Vacuum in Diesel Engine governors:** This is measured by water column methods in fuel injection test bench
- **Vacuum in manifolds of an engine:** This can be measured by using vacuum gauge
- **Over pressure:** The gas pressure of the tyre is bigger than the pressure of the atmosphere. In the tyre we have over pressure.
- **Under pressure :** The gas pressure in the cylinder during the suction process is smaller. There is under pressure in the cylinder.
- **Absolute pressure:** The absolute pressure = air pressure + over-pressure. The pressure in vacuum is 0 bar.

The manometer indicates the over-pressure. The absolute pressure on the earth is normally 1 bar. The measured pressure plus 1 bar is the absolute pressure in normal conditions.

The unit for gas pressure is bar.

P_a = absolute pressure

P_o = over pressure

P_u = under pressure

Air pressure in technical calculations is assumed to be 1 bar.

Rules and examples

Absolute pressure = over-pressure + air pressure

$P_a = P_o + 1$ bar

Over pressure = absolute pressure - air pressure

$P_o = P_a - 1$ bar

Under pressure = air pressure - absolute pressure

$P_u = 1$ bar $- P_a$

Absolute pressure = air pressure - under pressure

$P_a = 1$ bar $- P_u$

Examples

- What pressure is 2 bar over pressure?

  $P_a = 2$ bar + 1 bar = 3 bar
- What over pressure is 4 bar?

  $P_o = 4$ bar - 1 bar = 3 bar over pressure
- How many bar under pressure is 0.7 bar?

  $P_u = 1$ bar - 0.7 bar = 0.3 bar under pressure.
- How many bar is 0.3 bar under pressure?

  0.7 bar.

Properties of gases

1 Charles's law

First law or law of volume

At constant pressure the volume (V) of a given mass of gas is directly proportional to its absolute temperature(T)

$$V \alpha T ; \frac{V}{T} = K \text{ (K - Constant)}$$

Second law or law of pressure

At constant volume the pressure (P) of a given mass of gas is directly proportional to its absolute temperature (T).

$$P \alpha T ; \frac{P}{T} = K \text{ (K - Constant)}$$

2 Boyle's law or Gas law

At constant temperature the volume (V) of a given mass of gas is inversely proportional to its pressure. (P)

$$V \alpha \frac{1}{P} ; PV = K \text{ (K - Constant)}$$

3 Perfect gas equation

Since boyle's law and charles's law can not be applied independently due to changes in pressure, volume and temperature a combined law called "gas equation" has been formulated. Gas equation is relating to pressure, volume and temperature of perfect gas which obeys both the boyle's law and charles's law. A gas which obeys boyle's and charles's law is called ideal gas.

As per boyle's law

$$V \alpha \frac{1}{P} \qquad PV = K \text{ (Constant) } P_1V_1 = P_2V_2 = K$$

As per charle's law

$$V \alpha T \qquad \frac{V}{T} = K \text{ (Constant) } \frac{V_1}{T_1} = \frac{V_2}{T_2} = K$$

Combining the above two laws,

$$\frac{P_1V_1}{T_1} = \frac{P_2V_2}{T_2} = R \text{ [R = gas constant]}$$

© NIMI NOT TO BE REPUBLISHED

$$\frac{PV}{T} = R$$

$$PV = RT$$

P = Pressure (KN/m²)
V = Volume (m³)
m = Mass (Kg)
R = gas constant (Kgf.m/kg/k)
T = absolute temperature (K)

If mass of the gas is m, then

$$PV = mRT$$

Gas constant R = 29.27 kgf.m / kg/ k

= 287 joule/Kg/k

True gas and its properties

1 It has mass and volume. So, it has weight.

2 It can be compressed or expanded into a container.

3 It is invisible.

4 General Gas Law

Boyle's, Charles', and Gay-Lussac's laws can be combined to obtain the general gas law is given by,

$$\frac{PV}{T} = \text{Constant (or)}$$

$$\frac{P_1V_1}{T_1} = \frac{P_2V_2}{T_2} = \frac{P_3V_3}{T_3} = \ldots\ldots\ldots\ldots \frac{P_nV_n}{T_n}$$

In the perfect gas law, the P and T represents absolute pressure and absolute temperature (in °K) respectively.

1 Find the pressure at the depth of 40 metres below the surface of a lake in dynes per sq. cm., the atmospheric pressure being neglected.

Solution:

Depth of water level ρ = 40 m = 4000 cm

Density of water d = 1 gram/cc

Acceleration due to gravity g = 980 cm/sec²

Pressure below the surface of lake is given by the formula

= ρ.d.g.

Pressure = ρ.d.g

= 4000 x I x 980

= 3920000 dynes per sq. cm.

2 The column of mercury in a barometer is 76 cm. If instead of mercury the kerosene oil is filled in the barometer, what would be the state of column when relative density of kerosene oil is 0.8?

Solution: Suppose the height of column of kerosene in the mercury tube is h_2, then the pressure of column of kerosene = pressure of column of mercury. Assuming relative density of mercury = 13.6

$$h_2d_2g = h_1d_1g$$

$$h_2 = \frac{h_1d_1g}{d_2g} = \frac{h_1d_1}{d_2}$$

$$= \frac{76 \times 13.6}{0.8}$$

= 1292 cm

= 12.92 metres

3 The volume of a gas at 770 mm pressure is 403 cc. Find the pressure when the volume is reduced to 341 cc.

As per Boyles Law

$$P_1V_1 = P_2V_2$$

$$770 \times 403 = P_1 \times 341$$

$$P_1 = \frac{770 \times 403}{341}$$

Pressure when volume is reduced **= 910 mm**

4 At 80 cm pressure the volume of a gas is 800 cu. cm. How much pressure be increased to bring the volume of gas at 200 cu. cm?

Pressure P_1 = 80 cm

Volume V_1 = 800 cu. cm

Volume V_2 = 200 cu. cm

As per Boyle's law

$$P_1V_1 = P_2V_2$$

$$80 \times 800 = P_2 \times 200$$

$$P_2 = \frac{80 \times 800}{200} = \frac{640}{2} = 320 \text{ cm}$$

Pressure to be increased = 320 - 80 = 240 cm

= 2.4 metres

5 A gas has a pressure of 2 kg/cm² and volume of 5m³. What will be the volume of gas if the pressure is reduced to 1 kg/cm² keeping the temperature constant?

Gas pressure P_1 = 2 kg/cm²

Volume V_1 = 5 m³

Pressure P_2 = 1 kg/cm²

As per Boyle's law

$$P_1V_1 = P_2V_2$$

$$V_2 = \frac{P_1 \times V_1}{P_2} = \frac{2 \times 5}{1}$$

Volume of gas = 10m³

6 A gas at 1.5 kgf/cm² occupying 0.2 m³ is at 20°C. It is compressed to a pressure of 5 kgf/cm² such that its volume becomes 0.03m³. What will be final temperature of the gas?

Temperature T_1 = 20°C = 20 + 273 = 293° Kelvin

© NIMI NOT TO BE REPUBLISHED

Volume of gas V_1 = 0.2 m^3

Pressure of gas P_1 = 1.5 kgf/cm^2

= 1.5 x 10^4 kgf/m^2

Volume V_2 = 0.03 m^3

Pressure P_2 = 5 kgf/cm^2

= 5 x 10^4 kgf/m^2

As per perfect gas equation

$$\frac{P_1V_1}{T_1} = \frac{P_2V_2}{T_2}$$

$$T_2 = P_2V_2 \times \frac{T_1}{P_1V_1}$$

$$= 5 \times 10^4 \times 0.03 \times \frac{293}{1.5 \times 10^4 \times 0.2}$$

$$= \frac{439500}{1.5 \times 10^4 \times 0.2}$$

$$= \frac{439500}{3000}$$

= 146.5

T_2 = 146.5 Kelvin

= 146.5 - 273

Final temperature of gas = -126.5° C

Assignment

1 The volume of a gas at 780 mm pressure is 413 cc. Find the pressure when the volume is reduced to 351cc.

2 A gas is transferred from one container of volume 100 cc. of a pressure of 1.5 kg/cm^2 into another container of capacity 200 cc. Find the pressure in the new container.

© NIMI NOT TO BE REPUBLISHED

Basic Electricity - Introduction and uses of electricity, electric current AC,DC their comparison, voltage, resistance and their units

Electricity is a kind of energy. It is the most useful sources of energy which is not visible but its presence can be felt by its effects. Electricity is obtained by conversion of other forms of energy like heat energy, chemical energy, nuclear energy, mechanical energy and energy stored in water etc.,

To understand electricity, one must understand the structure of an atom.

Basically an atom contains electrons, protons and neutrons. The protons and neutrons are located in the centre of an atom and the electrons, a negative electric charge particle revolving around the nucleus in an atom. The proton has a positive charge. Neutrons are neutral and have no charge.

Sources of electricity

Battery

Battery stores electrical energy in the form of chemical energy and it gives power when required. Battery is used in automobiles and electronics, etc.,

Generator

It is a machine which converts the mechanical energy into electrical energy.

When a conductor rotates between a magnetic field using prime mover an emf will be induced. By using this method all types of AC and DC generator - generates power.

E.g. Thermal power station
Hydro power station
Nuclear power station
Wind power station
Solar power station

Thermo couple

If two dissimilar pieces of metals are twisted together and its joined end is heated in a flame, then a potential difference or voltage will be induced across the ends of the wires. Such a device is known as a Thermo couple. Thermo couple is used to measure very high temperature of furnaces.

Effects of electric current

When an electric current flows through a medium, its presence can be felt by its effects, which are given below.

1 Physical effect

Human body is a good conductor. when the body touches the bare current carrying conductor, current flows through the human body to earth and body gets severe shock or cause even death in many cases.

2 Magnetic effect

When an electric current passes through a coil, a magnetic field is produced around it.

E.g. : Electromagnet Motor, Generator, Electric bell

3 Chemical effect

When an electric current passes through an electrolyte, chemical action takes place. Because of that, an electrical energy is stored in a battery as a chemical energy.

E.g.: Electroplating, Cells and battery charging, refining of metals etc.,

4 Heating effect

When an electric current passes through any conductor, heat is produced in the conductor due to its resistance.

E.g. : Electric heater, Electric iron box, Electric lamp, Geyser, Soldering iron, Electric kettles, Electric welding etc.,

5 X-ray and Laser rays effect

When a high frequency voltage is passed through a vacuum tube, a special type of rays come out, which is not visible. These rays are called x-rays. Laser rays also can be produced by electric current.

6 Gas effect

When electrons pass through a certain type of sealed glass shell containing gas, then it emits light rays.

E.g: Mercury vapour lamp, Sodium vapour lamp, Fluorescent lamp, Neon lamp etc.,

Uses of Electricity

1	Lighting	- Lamps
2	Heating	- Heaters, ovens
3	Power	- Motor, fan
4	Traction	- Electromotive, lift, crane
5	Communication	- Telephone, telegraph, radio, wireless
6	Entertainment	- Cinema, radio, T.V.
7	Medical	- x-rays, shock treatment
8	Chemical	- Battery charging, electroplating
9	Magnetic	- Temporary magnets
10	Engineering	- Magnetic chucks, welding, x-rays of welding

Classification

- Static electricity
- Dynamic electricity

STATIC ELECTRICITY

If a dry glass rod is rubbed with silk cloth the glass rod gives out negative electrons, and therefore, becomes positively charged. The silk cloth receives negative electrons and therefore it becomes negatively charged. They acquire the property of attracting small pieces of paper etc. because like charges repel and unlike charges attract each other. The electric charge on the silk cloth is stationary and is called static electricity. This type of electricity cannot be transmitted from one place to another.

© NIMI NOT TO BE REPUBLISHED

DYNAMIC ELECTRICITY

The electrons in motion are called current electricity or electric current. This type of electricity is carried through wires and cables. Therefore, this electricity can be transmitted from one place to another. This type of electricity can be produced by cells, batteries, generators alternators etc.

What is the difference between an atom and an element? How are molecules different from atoms? I am often asked these questions in my sessions over and over again and so I finally decided to write a comprehensive post on them. Find answers to all your questions in this section that is designed to help students explore and understand the relationship between atoms, elements, molecules, compounds and mixtures in a manner that is simple and easy to understand.

Types of electric current

- Direct current
- Alternating current

Direct current

In direct current (DC) the direction and magnitude of the current does not change (Fig 1). The steady current flow will be from the positive terminal to the negative terminal. (Fig 2)

Examples

DC Sources : Cells, batteries and DC generators (Fig 2)

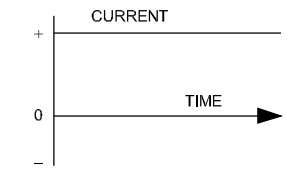

Fig 1

DIRECT CURRENT (GRAPHIC REPRESENTATION)

WSNME162811

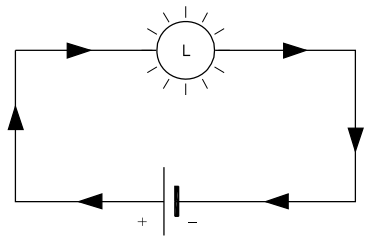

Fig 2

CURRENT FLOWS FROM +VE TERMIINAL TO –VE TERMINAL

DIRECT CURRENT (D.C)

WSNME162812

Alternating current (Fig 3)

The current flow will be from the phase terminal to the Neutral terminal. In the alternating current (AC) both the direction and magnitude of the current will be changing at definite intervals of time. The graph shows how an AC current or voltage changes with time. The current increases to the maximum value in one direction, falls to zero and increases to the maximum value in the other (opposite) direction before falling to zero again. Thus a cycle is one complete series of changes. The normal supply frequency is 50 cycles per second.

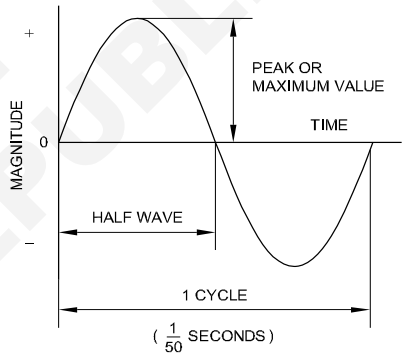

Fig 3

ALTERNATING CURRENT OR VOLTAGE

WSNME162813

Difference between AC and DC

AC	DC
1 It is generated in the ranges of 6,600 V, 11000 V and 33,000 V.	It is generated up to 6,600 V only
2 Voltage can be stepped up or stepped down by using transformer	It is not possible
3 Transmission cost is less	Cost High
4 Less maintenance	High maintenance
5 Power up to 5,00,000 kw can be generated in a single alternator.	Power up to 10,000 kw can be generated in a single generator
6 AC generator can run at high speeds. So, speed control is not easy.	It can't run at high speeds. Speed control is easy.
7 Slip rings and brushes are used to collect the current.	Commutator and brushes are used to collect the current

Advantages of A.C.

i In transmission there is saving in copper wire.

ii Since there is no spark in A.C. machine there is no interference in Radio sound.

iii This can be produced to maximum voltage i.e. 33000volts.

iv Voltage can be dropped or raised with the help of transformers.

v Its mechanism is simple and cheap.

vi Output is more due to availability of more than one phase.

© NIMI NOT TO BE REPUBLISHED

Disadvantages of A.C.:

i A single phase motor is not self-starter.

ii Due to thin wire in A.C., the voltage drop is more.

iii It cannot be used for electroplating and in charging secondary cells.

iv The speed of motors run by it is difficult to change.

v There is danger to security due to high voltage.

Electrical terms and units

Quantity of electricity

The strength of the current in any conductor is equal to the quantity of electrical charge that flows across any section of it in one second. If 'Q' is the charge and 't' is the time taken

then $I = \frac{Q}{t}$ $\quad Q = I \times t$

The SI unit of current is coulomb. Coulomb is equivalent to the charge contained in nearly 6.24×10^{18} electrons.

Coulomb

In an electric circuit if one Ampere of current passes in one second, then it is called one coulomb. It is also called ampere second (As). Its larger unit is ampere hour (AH)

1 AH = 3600 As (or) 3600 coulomb

Electro motive force (EMF)

It is the force which causes to flow the free electrons in any closed circuit due to difference in electrical pressure or potential. It is represented by 'E.' Its unit is Volt.

Potential difference (P.D)

This is the difference in electrical potential measured across two points of the circuit. Potential difference is always less than EMF. The supply voltage is called potential difference. It is represented by V.

Voltage

It is the electric potential between two lines or phase and neutral. Its unit is volt. Voltmeter is used to measure voltage and it is connected parallel between the supply terminals.

Volt

It is defined as when a current of 1 ampere flows through a resistance of 1 ohm, it is said to have potential difference of 1 volt.

Current

It is the flow of electrons in any conductor is called current. It is represented by 'I' and its unit is Ampere. Ammeter is used to measure the current by connecting series with the circuit.

Ampere

When 6.24×10^{18} electrons flow in one second across any cross section of any conductor, the current in it is one ampere.(or) If the potential difference across the two ends of a conductor is 1 volt and the resistance of conductor is 1 ohm then the current through is 1 ampere.

Resistance

It is the property of a substance to oppose to the flow of electric current through it, is called resistance. Symbol: R, Unit : Ohm (Ω), Ohm meter is used to measure the resistance.

Ohm

If the potential difference across the two ends of conductor is 1 volt and the current through it is 1 ampere, then the resistance of the conductor is 1 Ohm.

Laws of resistance

The resistance offered by conductor depends on the following factors.

The resistance of the conductor

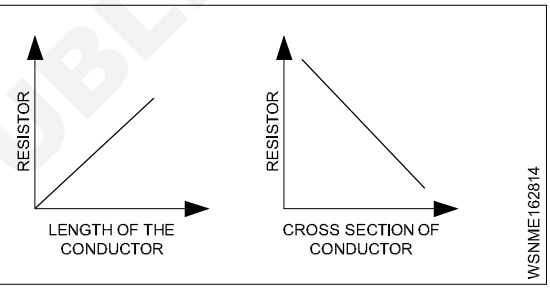

Fig 4

1 is directly proportional to the length of the conductor ($R \alpha L$)

2 Varies inversely proportional to its cross sectional area of the conductor $\left(R \ \alpha \ \frac{1}{A}\right)$

3 Depends on the material with which it is made.

4 depends on the temperature of the conductor

$$R \ \alpha \ L \ ; \ R \ \alpha \ \frac{1}{A}; \quad R \ \alpha \ \frac{L}{A}; \ R = \rho \frac{L}{A}$$

Specific resistance

The specific resistance of a material is the resistance offered to a current it passed between the opposite faces of the unit cube of the material. Specific resistance is measured in Ohm - m or micro ohm - cm.

Each material has its own specific resistance or resistivity.

E.g. : Copper - 1.72 μΩ cm, Silver - 1.64 μΩ cm, Eureka - 38.5 μΩ cm, Iron - 9.8 μΩ cm,

Aluminium - 2.8 μΩ cm, Nickel - 7.8 μΩ cm.

$R = \frac{\rho l}{A}$ ohm cm

R = Resistance in ohms

l = Length of the conductor in cm

ρ = Specific Resistance in ohm cm (symbol pronounced as rho)

A = Area of cross - section in cm^2

© NIMI NOT TO BE REPUBLISHED

Electric Power

In mechanical terms we defined power as the rate of doing work. The unit of power is Watt. In an electrical circuit also the unit of electrical power is 1 Watt. In mechanical terms 1 Watt is the work done by a force of 1 N to move the body through 1 metre in one second. In an electrical circuit, the electromotive force overcomes the resistance and does work. The rate of doing work depends upon the current flowing in the circuit in amperes. When an e.m.f of one volt causes a current of 1 ampere to flow the power is 1 Watt.

Hence Power = Voltage x Current

P= V x I

Power in Watts = Voltage in Volts x Current in Amperes

Electric work, energy

Electrical work or energy is the product of electrical power and time

Work in Watt seconds = Power in Watts x time in sec

W = P x t

Since 1 joule represents 1 Watt x 1 sec, which is very small, larger units such as 1 Watt hour and 1 kilowatt hour are used.

1 W.h = 3600 Watt sec.

1 Kwh = 1000 Wh = 3600000 Watt sec

FPS System

1 HP = 746 watts

= 0.746 K.W

Metric System

1 HP = 735.6 watts

= 0.7356 K.W

Note: The charge for electric consumption is the energy cost per Kwh and it varies according to the country and states.

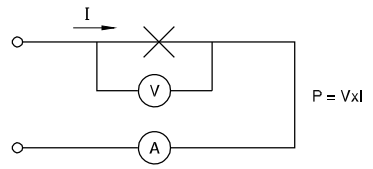

Fig 1

V - Voltage (Volts) V

i - Current Intensity (Amperes) A

P - Power (Watts, Kilowatts) W, kW

W - Work, Energy (Watt hour, Kilowatt hour) wh, Kwh

t - time (hours) h

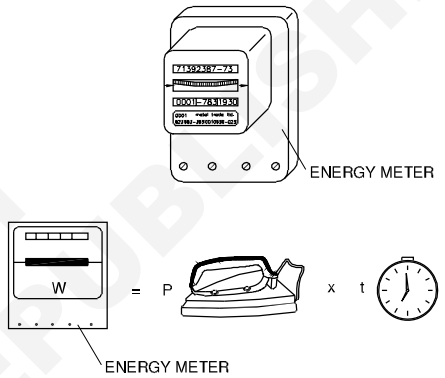

Fig 2

Table of analogies between mechanical and electrical quantities

Mechanical quantity	Unit	Electrical quantity	Unit
Force 'F'	N	Voltage 'V'	V
Velocity $v = \frac{\text{Displacement}}{\text{Time}}$	m/s	Current *I*	A
Time *t*	seconds	Time *t*	seconds
Power $P = F \times v$	N $\frac{m}{sec}$	Power $P = V \times i$	$W = V \times A$
Energy = $F \times v \times t$	j = Nm	Energy $W = V \times i \times t$	$j = W \times s$

$$W = VI = I^2R = \frac{V^2}{R}$$

$$R = \frac{V}{I} = \frac{V^2}{W} = \frac{W}{I^2}$$

$$V = IR = \frac{W}{I} = \sqrt{WR}$$

$$I = \frac{V}{R} = \frac{W}{V} = \sqrt{\frac{W}{R}}$$

NOT TO BE REPUBLISHED © NIMI

Trigonometry - Measurement of angles

Introduction:

Trigonometry is the branch of mathematics which deals with the study of measurement and relationship of the three sides and three angles of a triangle.

Units:

Measurement of Angles

There are three systems of measuring the angle:

(i) Sexagesimal System

This is called British System. In this system, one right angle is divided into 90 equal parts which are called degrees.Each part is divided into 60 parts which are called minutes.Each minute is divided into 60 parts which are called seconds.The parts so divided respectively are called:

One degree (1°), one minute (1') and one second (1")

It means 1 right angle = 90° (90 degrees)

1 degree (1°) = 60' (60 minutes)

1 minute (1') = 60" (60 seconds)

In Trigonometry, mostly this system is used.

(ii) Centesimal System

This is called French System. In this system, the right angle is divided into 100 equal parts which are called grades. Each grade is divided into 100 minutes and each minute is divided into 100 seconds.

Parts so divided are respectively called:

One grade (1 g), one minute (1'), one second (1").

It means 1 right angle = 100 grades (100g)

1 grade (1 g) = 100 minutes (100')

1 minute (1') = 100 seconds (100")

90° = 100g (because each is a right angle)

This system is easier than Sexagesimal System. But to use this system many other systems will have to be devised that is why this system is not used.

(iii) Circular System

In this system, the unit of measuring angles is radian. It is that angle which is formed at the centre and is formed of an arc of length equal to radius in a circle.

There is one constant ratio between the circumference and dia of a circle. This is represented by π .

$$\frac{\text{Circumference}}{\text{Diameter}} = \text{constant point} = \pi$$

Circumference $= \pi \times$ dia

$= 2\pi r$ (where r is radius of the circle)

$$\pi = \frac{22}{7}$$

Circumference makes an angle ($2\pi r$) = 360°

Radius of the circle makes an angle (r) = 1 Radian

$$\text{ie : } \frac{C}{r} = \frac{360^\circ}{1\text{Radian}}$$

$$\frac{2\pi r}{r} = \frac{360^\circ}{1\text{Radian}}$$

$$2\pi = \frac{360^\circ}{1\text{Radian}}$$

$$2\pi \text{ Radian} = 360^\circ$$

$$\pi \text{ Radian} = 180^\circ$$

$$1 \text{ Radian} = \frac{180^\circ}{\pi}$$

$$1^\circ = \frac{\pi}{180^\circ} \text{ Radian}$$

Examples

1 Convert 45°36'20" into degree and decimal of degree.

60 seconds = 1 minute

$$20 \text{ seconds} = \frac{20}{60} = 0.333'$$

60 minutes = 1 degree

$$36.333 \text{ minutes} = \frac{36.333}{60} = 0.606^\circ$$

$45^0 36'20" = 45.606°$

2 Convert 24.59° into degree, minute and second

1 degree = 60 minutes

0.59 degree = 0.59 x 60 = 35.4'

1 minute = 60 seconds

0.4 minute = 60 sec x 0.4

= 24"

Therefore 24.59° = $24^0 35'24"$

3 Change $50^0 37'30"$ into degrees

By changing angle degrees into decimals

$$30" = \frac{30}{60} = 0.50'$$

37'30" = 37.5'

$$37.5' = \frac{37.5}{60} = 0.625^0$$

$50^0 37'30" = 50.625^0$

© NIMI NOT TO BE REPUBLISHED

4 Convert $23^0 25' 32''$ into radians

We know $1^0 = 60' = 3600''$

Therefore $23^0 25' 32''$

$$= \left(23 + \frac{25}{60} + \frac{32}{3600}\right) degrees$$

$$= \frac{82800 + 1500 + 32}{3600}$$

$$= \frac{84332}{3600}$$

But $180^0 = \pi$ radians

Therefore 23.4255 degrees

$$= \frac{23.4255}{180} \pi \text{ radians}$$

$$= \frac{23.4255}{180} \times \frac{22}{7} \text{ radians}$$

= 0.4089 radians

5 Convert $87^0 19' 57''$ into Radian.

$$19'57'' = 19' + \frac{57''}{60}$$

$$= 19' + 0.95'$$

$$= 19.95'$$

$$87°19.95' = 87° + \frac{19.95'}{60}$$

$$= 87° + 0.332° = 87.33°$$

$$1° = \frac{\pi}{180} \text{ radian}$$

$$87.33° = \frac{\pi}{180} \times 87.33 \text{ radian}$$

$$= 1.524 \text{ radian}$$

6 Convert $67°11'43''$ into Radian

$$11'43'' = 11' + \frac{43''}{60}$$

$$= 11' + 0.716'$$

$$= 11.72'$$

$$67°11.72' = 67° + \frac{11.72'}{60}$$

$$= 67° + 0.195°$$

$$= 67.2°$$

$$1° = \frac{\pi}{180} \text{ radian}$$

$$67.2° = \frac{\pi}{180} \times 67.2 \text{ radian}$$

$$= 1.173 \text{ radian}$$

7 Convert $\frac{4}{7}\pi$ radian into degrees

$$1 \text{ radian} = \frac{180}{\pi} \text{ degree}$$

$$\frac{4}{7}\pi \text{ radian} = \frac{180}{\pi} \times \frac{4}{7}\pi \text{ degree}$$

$$= 102.9 \text{ degree}$$

$$= 102^0\ 0.9 \times 60'$$

$$= 102^0 54'$$

8 Convert 0.8357 radian into degrees

$$1 \text{ radian} = \frac{180}{\pi} \text{ degree}$$

$$0.8357 \text{ radian} = \frac{180}{\pi} \times 0.8357 \text{ degree}$$

$$= 47.88^0$$

$$= 47^0\ 0.88 \times 60'$$

$$= 47^0 52.80'$$

$$= 47^0 52'0.8 \times 60''$$

$$= 47^0 52'48''$$

9 Convert 2.752 radian into degrees

$$1 \text{ Radian} = \frac{180}{\pi} \text{ degree}$$

$$2.7520 \text{ radian} = \frac{180}{\pi} \times 2.752 \text{ degree}$$

$$= 157.7^0$$

$$= 157.7^0 \times 60'$$

$$= 157^0 42'$$

10 Convent $\frac{3}{5}\pi$ radian into degrees

$$1 \text{ Radian} = \frac{180}{\pi} \text{ degree}$$

$$\frac{3}{5}\pi \text{ radian} = \frac{180}{\pi} \times \frac{3}{5}\pi \text{ degree}$$

$$= 108^0$$

Assignment

Convert into Degree

1 12 Radian

Convert into Radians

2 78°

3 $47^0 20'$

4 $52^0 36' 45''$

5 $25^0 38''$

Convert into degree, minute and seconds

6 46.723^o

7 68.625^o

8 0.1269 Radian

9 2.625 Radians

10 3/5 Radian

© NIMI NOT TO BE REPUBLISHED

Trigonometry - Trigonometrical ratios

Dependency

The sides of a triangle bear constant ratios for a given definite value of the angle. That is, increase or decrease in the length of the sides will not affect the ratio between them unless the angle is changed. These ratios are trigonometrical ratios. For the given values of the angle a value of the ratios $\frac{BC}{AB}, \frac{AC}{AB}, \frac{BC}{AC}, \frac{AB}{BC}, \frac{AB}{AC}$ and $\frac{AC}{BC}$ do not change even when the sides AB, BC, AC are increased to AB', BC' and AC' or decreased to AB", BC" and AC".

For the angle

AC is the hypotenuse

AB is the adjacent side

BC is the opposite side.

The ratios

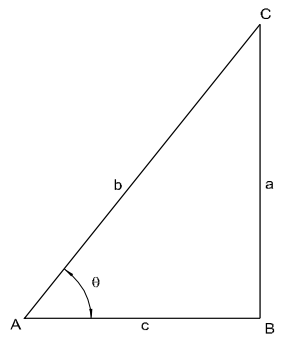

Fig 1

The six ratios between the sides have precise definitions.

$$\text{Sine } \theta = \frac{BC}{AC} = \frac{\text{Opposite side}}{\text{Hypotenuse}} = \text{Sin } \theta$$

$$\text{Cosine } \theta = \frac{AB}{AC} = \frac{\text{Adjacent side}}{\text{Hypotenuse}} = \text{Cos } \theta$$

$$\text{Tangent } \theta = \frac{BC}{AB} = \frac{\text{Opposite side}}{\text{Adjacent side}} = \text{Tan } \theta$$

$$\text{Cosecant } \theta = \frac{AC}{BC} = \frac{\text{Hypotenuse}}{\text{Opposite side}} = \text{Cosec } \theta$$

$$\text{Secant } \theta = \frac{AC}{AB} = \frac{\text{Hypotenuse}}{\text{Adjacent side}} = \text{Sec } \theta$$

$$\text{Cotangent } \theta = \frac{AB}{BC} = \frac{\text{Adjacent side}}{\text{Opposite side}} = \text{Cot } \theta$$

Relationship between the ratios

$$\text{Cosec } \theta = \frac{AC}{BC} = \frac{1}{\frac{BC}{AC}} = \frac{1}{\sin \theta}$$

$$\sec \theta = \frac{AC}{AB} = \frac{1}{\frac{AB}{AC}} = \frac{1}{\cos \theta}$$

$$\cot \theta = \frac{AB}{BC} = \frac{1}{\frac{BC}{AB}} = \frac{1}{\tan\theta}$$

$$\sin \theta = \frac{\text{sideBC}}{\text{sideAC}} = \frac{a}{b}$$

$$\cos \theta = \frac{\text{side AB}}{\text{sideAC}} = \frac{c}{b}$$

$$\frac{\sin \theta}{\cos \theta} = \frac{\frac{a}{b}}{\frac{c}{b}} = \frac{a}{b} \times \frac{b}{c} = \frac{a}{c}$$

$$= \frac{\text{side BC}}{\text{side AB}} = \tan \theta$$

$$\sin \theta = \frac{1}{\text{cosec } \theta} \text{ or cosec } \theta = \frac{1}{\sin \theta} \text{ or } \sin\theta.\text{cosec } \theta = 1$$

$$\cos\theta = \frac{1}{\sec \theta} \text{ or } \sec \theta = \frac{1}{\cos \theta} \text{ or } \cos \theta . \sec\theta = 1$$

$$\tan \theta = \frac{1}{\cot \theta} \text{ or } \cot \theta = \frac{1}{\tan \theta} \text{ or } \cot \theta . \tan \theta = 1$$

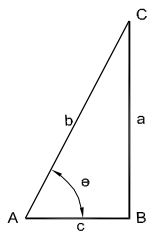

Fig 2

By pythogoras theorem we have, $AC^2 = AB^2 + BC^2$

Dividing both sides of the equation by AC^2, we have

$$\frac{AC^2}{AC^2} = \frac{AB^2}{AC^2} + \frac{BC^2}{AC^2}$$

$$= \left[\frac{AB}{AC}\right]^2 + \left[\frac{BC}{AC}\right]^2$$

$$1 = (\cos \theta)^2 + (\sin \theta)^2$$

$$\sin^2\theta + \cos^2\theta = 1$$

Sine, Cosine, Tangent, Cosec, Sec and Cotangent are the six trigonometrical ratios

$$\tan \theta = \frac{\text{Sin } \theta}{\text{Cos } \theta} \text{ and } \sin^2\theta + \cos^2\theta = 1$$

© NIMI NOT TO BE REPUBLISHED

$$\sin^2\theta + \cos^2\theta = 1$$

It can be transformed as

$$\sin^2\theta = 1 - \cos^2\theta$$

$$\sin\theta = \sqrt{1-\cos^2\theta}$$

$$\text{or } \cos^2\theta = 1 - \sin^2\theta$$

$$\cos\theta = \sqrt{1-\sin^2\theta}$$

$$\tan\theta = \frac{\sin\theta}{\cos\theta} = \frac{\sqrt{1-\cos^2\theta}}{\cos\theta}$$

$$\tan\theta = \frac{\sin\theta}{\sqrt{1-\sin^2\theta}}$$

We know $\sin^2\theta + \cos^2\theta = 1$

Dividing both sides by $\cos^2\theta$.

$$\frac{\sin^2\theta}{\cos^2\theta} + \frac{\cos^2\theta}{\cos^2\theta} = \frac{1}{\cos^2\theta}$$

$$\text{or } 1 + \tan^2\theta = \sec^2\theta$$

Using the same equation

$$\sin^2\theta + \cos^2\theta = 1.$$

Dividing both sides by $\sin^2 q$,

$$\frac{\text{Sin}^2\theta}{\text{Sin}^2\theta} + \frac{\text{Cos}^2\theta}{\text{Sin}^2\theta} = \frac{1}{\text{Sin}^2\theta}$$

$$1 + \frac{\cos^2\theta}{\sin^2\theta} = \frac{1}{\sin^2\theta}$$

$$1 + \cot^2 q = \text{cosec}^2 q$$

$$1 + \tan^2 q = \sec^2 q$$

Trigonometrical Tables

Ratio	0°	30°	45°	60°	90°
$\sin\theta$	0	$\frac{1}{2}$	$\frac{1}{\sqrt{2}}$	$\frac{\sqrt{3}}{2}$	1
$\cos\theta$	1	$\frac{\sqrt{3}}{2}$	$\frac{1}{\sqrt{2}}$	$\frac{1}{2}$	0
$\tan\theta$	0	$\frac{1}{\sqrt{3}}$	1	$\sqrt{3}$	∞

When q increases,

Sine value increases;

Cosine value decreases;

Tangent value increases to more than 1 when the angle is more than 45° (tan60° = 1.732)

Sine of an angle =	**Cosine of its complementary angle**
Cosine of an angle =	**Sine of its complementary angle**

Examples

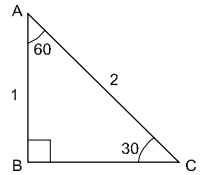

Fig 3

If $\sin 30^0 = \frac{1}{2}$ find the value of $\sin 60^0$

By applying pythagores theorem

WSNME173013

$BC^2 = AC^2 - AB^2$

$BC^2 = 2^2 - 1^2$

$= 4 - 1$

$= 3$

$BC = \sqrt{3}$

$\sin 60^0 = \frac{\sqrt{3}}{2}$

$\text{Cos}\theta = \frac{3}{5}$ Find the other trigonometrical ratios

By applying pythagores theorem

$AB^2 = AC^2 - BC^2$

$= 5^2 - 3^2 \quad = 25 - 9$

$= 16$

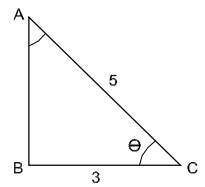

Fig 4

WSNME173014

$AB = \sqrt{16} = 4$

Now $\sin\theta = \frac{4}{5}$

$\tan\theta = \frac{4}{3}$

$\text{Cosec}\ \theta = \frac{5}{4}$

$\sec\theta = \frac{5}{3}$

$\cot\theta = \frac{3}{4}$

© NIMI NOT TO BE REPUBLISHED

Signs of trigonometrical functions for angles more than 90^0

Ratio	90 - θ	90 + θ	180 - θ	180 + θ	270 - θ	270 + θ	360 - θ	- θ
sin	cos	cos	sin	- sin	- cos	- cos	- sin	- sin
cos	sin	- sin	- cos	- cos	- sin	sin	cos	cos
tan	cot	- cot	- tan	tan	cot	- cot	- tan	- tan
cosec	sec	sec	cosec	- cosec	- sec	- sec	- cosec	- cosec
sec	cosec	- cosec	- sec	- sec	- cosec	cosec	sec	sec
cot	tan	- tan	- cot	cot	tan	- tan	- cot	- cot

Simplify :

cot θ + tan (180+θ) + tan(90-θ) + (tan 360 - θ)

= cot θ + tan θ - cot θ - tan θ

= 0

Simplify :

$$\frac{\cos(90+\theta)\sec(-\theta)\tan(180-\theta)}{\sec(360-\theta)\sin(180+\theta)\cos(90-\theta)}$$

$$= \frac{(-\sin\theta)\times(\sec\theta)\times(-\tan\theta)}{(\sec\theta)\times(-\sin\theta)\times(-\sin\theta)}$$

$$= \frac{\tan\theta}{\sin\theta} = \frac{1}{\cos\theta} = \sec\theta$$

simplify:

$$\frac{\cos(90^\circ+\theta)\sec(-\theta)\tan(180^\circ-\theta)}{\sec(360^\circ-\theta)\sin(180^\circ+\theta)\cot(90^\circ-\theta)}$$

cos (90^0 + θ) = - sin θ

sec (- θ) = sec θ

tan (180^0 - θ) = - tan θ

sec (360^0 - θ) = sec θ

sin (180^0 + θ) = - sin θ

cot (90^0 + θ) = - tan θ

$$\frac{\cos(90^\circ+\theta)\sec(-\theta)\tan(180^\circ-\theta)}{\sec(360^\circ-\theta)\sin(180^\circ+\theta)\cot(90^\circ-\theta)}$$

$$= \frac{(-\sin\theta)(\sec\theta)(\tan\theta)}{(\sec\theta)(-\sin\theta)(-\tan\theta)}$$

= 1

Simplify:

Cot θ + tan (180^0 + θ) + tan (90^0 + θ) + tan (360^0 - θ)

tan (180^0 - θ) = tan θ

tan (90^0 + θ) = - cot θ

tan (360^0 - θ) = - tan θ

cot θ + tan (180^0 + θ) + tan (90^0 + θ) + tan (360^0 - θ)

cot θ + tan θ - cot θ - tan θ = 0

Assignment

1 Given sin 30^0 = 1/2, find the value of tan 60^0

2 If cos θ = 4/5, find the other radios

3 If sin A = 3/5, find cos θ, tan θ & sec θ

4 If tan θ = 24/7, find sin θ and cos θ

5 Find the value of cos θ and tan θ, if sin θ = 1/2

6 If cos θ = 5/13, find the value of tan θ

7 If sin θ = 1/2, find the value of $\sin^2\theta - \cos^2\theta$

8 What is the value of

$$\frac{\sin^2 30^\circ}{\cos^2 45^\circ} + \frac{\tan 45^\circ}{\sec 60^\circ} - \frac{\sin 60^\circ}{\cot 45^\circ} - \frac{\cos 30^\circ}{\sin 90^\circ}$$

Simplify :

1 tan (90 + A) + (tan 180 + A) tan (90 + A)

2 $$\frac{\cos(90+\theta)\cdot\sec(-\theta)\cdot\tan(180-\theta)}{\sec(360+\theta)\cdot\sin(180+\theta)\cdot\cot(90+\theta)}$$

© NIMI NOT TO BE REPUBLISHED

Trigonometry - Trigonometrical tables

Use of trigonometrical tables (Ref: Sin, Cos & Tan Table)

	Minutes from 0 to 4						Mean difference				
Deg.	0'	6'	12'	18'	24'	54'	1'	2'	3'	4'	5'
0				.				.			
1				.				.			
2				.				.			
3				.				.			
.				.				.			
.				.				.			
.				.				.			
26	..	..	..	x	..	..	..	5			
.											
.											
.											
89											

Sine value for 26°– 20'

Refer to Natural sine table.

Degrees column go up to 26° down

Minutes column 18' horizontal and under this note the value which is given as 0.4431.

Under mean difference for 2' in the same horizontal line 5 is given. Add this to the extreme right number noted for 26°– 18'.

Sine 26° – 20' = 0.4431 + .0005 = 0.4436

Cosine value for 43° – 41'

Referring to the Natural cosines table for 43° –36' it is given as 0.7242 and the mean difference for 5' minutes is given as 10.

cos 43°– 41' = value for cos 43°.36 '
– the value given for
mean difference of 5 ' = 0.7242 – 0.0010
= 0.7232

When reading sine value add the mean difference value. When reading cosine value subtract the mean difference value.

Arrangement

Values of trigonometrical ratios can be taken from mathematical tables.

The left hand vertical column consists of degrees.

The top horizontal column is arranged in minutes in steps of 6' from 0' to 54'. In the extreme right horizontal columns the mean differences are written in minutes from 1' to 5' in steps of 1' to account for angles with minutes between the interval of 6'.

- **The values of cosine, cosecant and cotangent decrease when the value of the angle increases.**
- **For sine, secant and tangent, the value increases when the angle increases.**
- **The value of sine and cosine will never be more than 1.**
- **The value of secant and cosecant will never be less than 1.**
- **The value of Tan and Cot ranges from 0 to ∞.**

EXAMPLE

From the tables obtain the cosine of 45° 20 '.

cos 45° 18 ' = 0.7108

mean difference for 2 ' = 0.0004

cos 45° 20 ' = 0.7104

— — — — — — —

SINE TABLE

1 Sin 25^0 = 0.4226

2 Sin 17^0 5'

sin 17° = 0.2924
Difference 5' = 14
sin 17° 5' = 0.2938 Ans

3 **sin 17° 45' 13"**

sin 17° 46' = 0.3051
sin17° 45' = 0.3048
Difference 1' = 0.0003

© NIMI NOT TO BE REPUBLISHED

$$1'(\text{or})\,60'' = 0.0003$$

$$13'' = \frac{0.0003}{60} \times 13$$

$$= \frac{0.0039}{60}$$

$$= \frac{0.00039}{6}$$

$$= 0.000065$$

$$\sin 17^0\,45' = 0.3048$$

$$13'' = 0.000065$$

$$\sin 17^0\,45'13'' = 0.304865 \quad \text{Ans.}$$

4 sin82° 14'18"

$$\sin 82^\circ\ 15' = 0.9908$$

$$\sin 82^\circ\ 14' = 0.9908$$

$$\text{Difference } 1' = 0$$

$$1'(\text{or})\,60'' = 0$$

$$\sin 18'' = 0$$

$$\sin 82^\circ\,14' = 0.9908$$

$$18'' = 0.0000$$

$$\sin 82^\circ 41'18'' = 0.9908 \quad \text{Ans.}$$

Finding the corresponding angles when sine values are given:

1. Sin θ = 0.9925

θ = 83⁰

2. Sin θ = 0.8791

0.8788 = Sin 61⁰ 30'

0.0003 = 2'

0.8791 = Sin 61⁰ 32'

3. sin θ = 0.68015

0.6794 = sin 42⁰ 48'

0.0006 = 3'

0.6800 = sin 42⁰ 51'

0.6803 = sin 42⁰ 52'

Difference 0.0003 = 1' (or) 60"

$$0.00015 = \frac{60}{0.0003} \times 0.00015$$

$$= \frac{60 \times 15}{30}$$

$$= 30''$$

0.6800 = sin 42⁰ 51'

0.00015 = 30"

0.68015 = sin 42⁰ 51'30"

θ = 42⁰ 51'30"

Calculations involving tapers

D - Big diameter of the taper

d - small diameter of the taper

C - Taper Ratio - 1:x

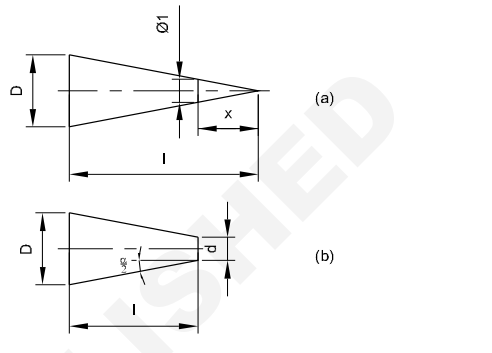

Fig 1

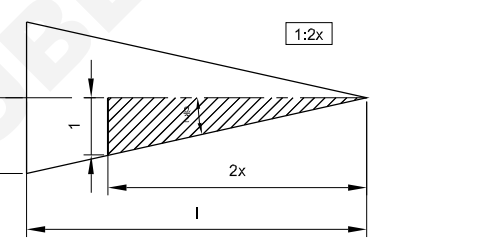

Fig 2

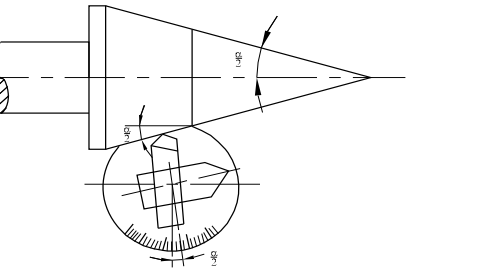

Fig 3

$\frac{C}{2}$ Ratio of inclination - 1:2 **x**

l - length of taper

a - included angle of taper

$\frac{\alpha}{2}$ - setting angle

Taper ratio = Ratio of inclination (for wedges).

Taper ratio

The ratio between the difference in diameter to the length of the taper is known as taper ratio. *D* is the difference in larger diameter shown in the sketch as the small diameter of taper is 0. Taper ratio is *D : l* . In the sectioned portion the difference in diameter is 1 and the length of taper is shown as *x* .

© NIMI NOT TO BE REPUBLISHED

C = D: d = 1 : x as per Fig 1 (a), C = $\frac{D-d}{l}$ as per Fig 1 (b)

Ratio of inclination

Taking half of the taper, $\frac{D}{2}$ is the difference in diameter for a taper length of l, if d = 0.

$\therefore \frac{C}{2} = \frac{D}{2l}$ if the small diameter is 0

or $\frac{C}{2} = \frac{D-d}{2l}$

1 Ratio of inclination = $\frac{1}{2}$ of the taper ratio.

Setting angle

One of the methods of turning taper is by swivelling the compound slide to an angle known as setting angle and feeding the tool at an angle to the axis of work.

$$\tan\frac{\alpha}{2} = \frac{C}{2} = \frac{D-d}{2l}$$

$$\tan\frac{\alpha}{2} = \frac{\text{taper ratio}}{2}$$

$$= \frac{\text{difference in diameter}}{2 \times \text{taper length}}$$

NOTE: $\frac{\alpha}{2}$ is the setting angle which is equal to half of the included angle of the taper.

Taper Ratio $C = 1 : x$ or $D : l$ or $(D - d) : l$

Ratio of inclination $\frac{C}{2} = 1 : 2x = \frac{D}{2} : l$ or $\left(\frac{D-d}{2}\right) : l$

Setting angle determination is by the formula

$$\tan\frac{\alpha}{2} = \frac{D-d}{2l} = \frac{C}{2}$$

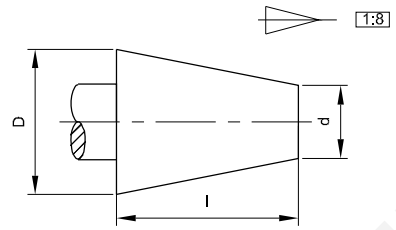

Fig 4

EXAMPLE

A pivot in the form of a frustum of a cone has a taper ratio 1:8. If the small diameter is 30 mm and length of taper is 80 mm, find its large diameter.

C = 1:8 = $\frac{1}{8}$

$\therefore \frac{D-d}{l} = \frac{1}{8}$

$\therefore D - d = \frac{1}{8} = \frac{80}{8} = 10\,mm.$

D – 30 mm = 10 mm

D = 10 mm + 30 mm = 40 mm

Large diameter D = 40 mm

— — — — — — —

Cos Table

1 Cos 38°

Cos 38° = 0.7880

2 Cos 83°12'

Cos 83°12' = 0.1184

3 Cos 26°40'

Cos 26°36' = 0.8942

4' = 5 (-)

Cos 26°40' = 0.8937

---

4 Cos 31°20'

Cos 31°18' = 0.8545

2' = 3 (-)

Cos 31°20' = 0.8542

Find the corresponding angles when cos values are given:

1 Cos θ = 0.5150

θ = 59°

2 Cos θ = 0.0192

θ = 88°54'

3 Cos θ = 0.9682

0.9686 = cos 14°24'

(-) 4 = 5'

0.9682 = cos 14° 29'

θ = 14° 29'

© NIMI NOT TO BE REPUBLISHED

4 Cos θ = 0.8476

0.8480 = cos 32° 0'

(-) 0.0003 = 2'

0.8477 = cos 32° 2'

0.8475 = cos 32° 3'

0.0002 = 1' (or) 60"

$$0.0001 = \frac{60}{0.0002} \times 0.0001$$

$$= \frac{60}{2} \times 1$$

= 30"

0.8477 = Cos 32° 2'

(-) 0.0001 = 30" (+)

0.8476 = Cos 32° 2' 30"

---

tan Table

1 tan 35° 37'

tan 35° 36' = 0.7159

1' = 0.0004

---

tan 35° 37' = 0.7163

---

2 tan 50° 5'

Tan 50° 0' = 1.1918

5' = 0.0036

Tan 50° 5' = 1.1954

Find the corresponding angles when tan values are given

1 tan θ = 0.3972

0.3959 = tan 21° 36'

0.0013 = 4'

0.3972 = tan 21° 40'

---

2 tan θ = 1.0065

1.0035 = tan 45° 6'

0.0030 = 5'

1.0065 = tan 45° 11'

Problems Related with Trigonometrical tables

1 A 250 mm Sine bar is used to measure an angle. If the difference in height is 5 cm, find the angle.

$$Sin\,\theta = \frac{\text{Opp.side}}{\text{Hyp.}} = \frac{h}{l}$$

$$= \frac{5\text{ cm}}{250\text{ mm}}$$

$$= \frac{50\text{ mm}}{250\text{ mm}}$$

= 0.2000

θ = 11° 32'

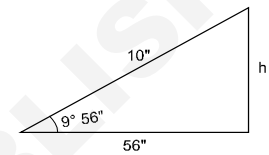

Fig 5

2 Find the height of the slip gauge if a Sine bar with plugs of 10" centre is set up to inspect a taper having an included angle of 9° 56".

$$Sin\,\theta = \frac{\text{Opp.side}}{\text{Hyp.}} = \frac{h}{l}$$

$$\text{Sin } 9°56" = \frac{h}{10}$$

∴ h = 10 x sin 9°56"

WSNME173115

Sin 9° 0" = 0.1564

Sin 9° 1" = 0.1567

1' (or) 60" = 0.0003

$$56" = \frac{0.0003}{60} \times 56$$

$$= \frac{0.0168}{60}$$

$$= \frac{0.00168}{6}$$

= 0.00028

sin9° 0' 00" = 0.1564

56" = 0.00028

---

sin9° 0' 56" = 0.15668

---

h = 10 x sin9° 56"

= 10 x 0.15668

= 1.5668 cm

Height of slip gauge = 1.5668"

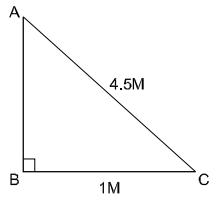

Fig 6

3 Find the angle which the ladder makes with the ground if the foot of a 4.5 m long ladder is placed at 1 m away from the wall.

In Right angled D

$$\text{Cos C} = \frac{BC}{AC}$$

© NIMI NOT TO BE REPUBLISHED

$$\cos\theta = \frac{1\ m}{4.5\ m} = 0.2222$$

Cos = 0.2222

0.2233 = cos 77° 6'

(-) 0.0011 = 4' (+)

0.2222 = cos 77° 10'

θ = 77° 10'

WSNME173116

Assignment

I Find the values of the given angles

1 Sin 65°
2 Sin 42° 23'
3 Sin 66° 35' 32"
4 Sin 7° 15' 41"
5 Sin 27° 27"
6 Cos 26° 40'
7 Cos 47° 39'
8 Cos 79° 31' 53"
9 Tan 28° 45'
10 Tan 67° 27' 36"

II Find corresponding angles for given values

1 Sin θ = 0.3062
2 Sin θ = 0.6002
3 Sin θ = 0.22453
4 Sin θ = 0.04802
5 Cos θ = 0.6446
6 Cos θ = 0.8926
7 Cos θ = 0.11773
8 Cos θ = 0.21646
9 Tan θ = 0.3411
10 Tan θ = 2.3868

III

1 Calculate its base. if the slant height of a cone is 12.25 cm and the vertex angle is 110^0.

2 A ladder 2.5 m long makes an angle of 60^0 with the ground. Find the height of the wall where the ladder touches the wall.

3 A sine bar of 200 mm is to be set at an angle of $15^0 15'3''$. Select the slip gauge block to built up the required height.

4 In a right angled triangle ABC, ∠C = 90°, If AB = 50 mm and ∠B = 75°, Find the remaining sides.

5 Calculate the required length of the bar for this point if a centre point having an included angle of 60° is to be turned at the end of a 50 mm dia bar.

© NIMI NOT TO BE REPUBLISHED

Natural Sines

°	0' 0.0°	6' 0.1°	12' 0.2°	18' 0.3°	24' 0.4°	30' 0.5°	36' 0.6°	42' 0.7°	48' 0.8°	54' 0.9°	1'	2'	3'	4'	5'
0	0.0000	0.0017	0.0035	0.0052	0.0070	0.0087	0.0105	0.0122	0.0140	0.0157	3	6	9	12	15
1	0.0175	0.0192	0.0209	0.0227	0.0244	0.0262	0.0279	0.0297	0.0314	0.0332	3	6	9	12	15
2	0.0349	0.0366	0.0384	0.0401	0.0419	0.0436	0.0454	0.0471	0.0488	0.0506	3	6	9	12	15
3	0.0523	0.0541	0.0558	0.0576	0.0593	0.0610	0.0628	0.0645	0.0663	0.0680	3	6	9	12	15
4	0.0698	0.0715	0.0732	0.0750	0.0767	0.0785	0.0802	0.0819	0.0837	0.0854	3	6	9	12	14
5	0.0872	0.0899	0.0906	0.0924	0.0941	0.0958	0.0976	0.0993	0.1011	0.1028	3	6	9	12	14
6	0.1045	0.1063	0.1080	0.1097	0.1115	0.1132	0.1149	0.1167	0.1184	0.1201	3	6	9	12	14
7	0.1219	0.1236	0.1253	0.1271	0.1288	0.1305	0.1323	0.1340	0.1357	0.1374	3	6	9	12	14
8	0.1392	0.1409	0.1426	0.1444	0.1461	0.1478	0.1495	0.1513	0.1530	0.1547	3	6	9	11	14
9	0.1564	0.1582	0.1599	0.1616	0.1633	0.1650	0.1668	0.1685	0.1702	0.1719	3	6	9	11	14
10	0.1736	0.1754	0.1771	0.1788	0.1805	0.1822	0.1840	0.1857	0.1874	0.1891	3	6	9	11	14
11	0.1908	0.1925	0.1942	0.1959	0.1977	0.1994	0.2011	0.2028	0.2045	0.2062	3	6	9	12	14
12	0.2079	0.2096	0.2113	0.2130	0.2147	0.2164	0.2181	0.2198	0.2215	0.2232	3	6	9	11	14
13	0.2250	0.2267	0.2284	0.2300	0.2317	0.2334	0.2351	0.2368	0.2385	0.2402	3	6	8	11	14
14	0.2419	0.2436	0.2453	0.2470	0.2487	0.2504	0.2521	0.2538	0.2554	0.2571	3	6	8	11	14
15	0.2558	0.2605	0.2622	0.2639	0.2656	0.2672	0.2689	0.2706	0.2723	0.2740	3	6	8	11	14
16	0.2756	0.2773	0.2790	0.2807	0.2823	0.2840	0.2857	0.2874	0.2890	0.2907	3	6	8	11	14
17	0.2924	0.2940	0.2957	0.2974	0.2990	0.3007	0.3024	0.3040	0.3057	0.3074	3	6	8	11	14
18	0.3090	0.3107	0.3123	0.3140	0.3156	0.3173	0.3190	0.3206	0.3223	0.3239	3	6	8	11	14
19	0.3256	0.3272	0.3289	0.3305	0.3322	0.3338	0.3355	0.3371	0.3387	0.3404	3	5	8	11	14
20	0.3420	0.3437	0.3453	0.3469	0.3486	0.3502	0.3518	0.3535	0.3551	0.3567	3	5	8	11	14
21	0.3584	0.3600	0.3616	0.3633	0.3649	0.3665	0.3681	0.3697	0.3714	0.3730	3	5	8	11	14
22	0.3746	0.3762	0.3778	0.3795	0.3811	0.3827	0.3843	0.3859	0.3875	0.3891	3	5	8	11	13
23	0.3907	0.3923	0.3939	0.3955	0.3971	0.3987	0.4003	0.4019	0.4035	0.4051	3	5	8	11	13
24	0.4067	0.4083	0.4099	0.4115	0.4131	0.4147	0.4163	0.4179	0.4195	0.4210	3	5	8	11	13
25	0.4226	0.4242	0.4258	0.4274	0.4289	0.4305	0.4321	0.4337	0.4352	0.4368	3	5	8	11	13
26	0.4384	0.4399	0.4415	0.4431	0.4446	0.4462	0.4478	0.4493	0.4509	0.4524	3	5	8	10	13
27	0.4540	0.4555	0.4571	0.4586	0.4602	0.4617	0.4633	0.4648	0.4664	0.4679	3	5	8	10	13
28	0.4695	0.4710	0.4726	0.4741	0.4756	0.4772	0.4787	0.4802	0.4818	0.4833	3	5	8	10	13
29	0.4848	0.4863	0.4879	0.4894	0.4909	0.4924	0.4939	0.4955	0.4970	0.4985	3	5	8	10	13
30	0.500	0.5015	0.5030	0.5045	0.5060	0.5075	0.5090	0.5105	0.5120	0.5135	3	5	8	10	13
31	0.5150	0.5165	0.5180	0.5195	0.5210	0.5225	0.5240	0.5255	0.5270	0.5284	2	5	7	10	12
32	0.5299	0.5314	0.5329	0.5344	0.5358	0.5373	0.5388	0.5402	0.5417	0.5432	2	5	7	10	12
33	0.5446	0.5461	0.5476	0.5490	0.5505	0.5519	0.5534	0.5548	0.5563	0.5577	2	5	7	10	12
34	0.5592	0.5606	0.5621	0.5635	0.5650	0.5664	0.5678	0.5693	0.5707	0.5721	2	5	7	10	12
35	0.5736	0.5750	0.5764	0.5779	0.5793	0.5807	0.5821	0.5835	0.5850	0.5864	2	5	7	9	12
36	0.5878	0.5892	0.5906	0.5920	0.5934	0.5948	0.5962	0.5976	0.5990	0.6004	2	5	7	9	12
37	0.6018	0.6032	0.6046	0.6060	0.6074	0.6088	0.6101	0.6115	0.6129	0.6143	2	5	7	9	12
38	0.6157	0.6170	0.6184	0.6198	0.6211	0.6225	0.6239	0.6252	0.6266	0.6280	2	5	7	9	11
39	0.6293	0.6307	0.6320	0.6334	0.6347	0.6361	0.6374	0.6388	0.6401	0.6414	2	4	7	9	11
40	0.6428	0.6441	0.6455	0.6468	0.6481	0.6494	0.6508	0.6521	0.6534	0.6547	2	4	7	9	11
41	0.6561	0.6574	0.6587	0.6600	0.6613	0.6626	0.6639	0.6652	0.6665	0.6678	2	4	7	9	11
42	0.6691	0.6704	0.6717	0.6730	0.6743	0.6756	0.6769	0.6782	0.6794	0.6807	2	4	6	9	11
43	0.6820	0.6833	0.6845	0.6858	0.6871	0.6884	0.6896	0.6909	0,6921	0.6934	2	4	6	8	11
44	0.6947	0.6959	0.6972	0.6984	0.6997	0.7009	0.7022	0.7034	0.7046	0.7059	2	4	6	8	10
45	0.7071	0.7083	0.7096	0.7108	0.7120	0.7133	0.7145	0.7157	0.7169	0.7181	2	4	6	8	10
46	0.7193	0.7206	0.7218	0.7230	0.7242	0.7254	0.7266	0.7278	0.7290	0.7302	2	4	6	8	10
47	0.7314	0.7325	0.7337	0.7349	0.7361	0.7373	0.7385	0.7396	0.7408	0.7420	2	4	6	8	10
48	0.7431	0.7443	0.7455	0.7466	0.7478	0.7490	0.7501	0.7513	0.7524	0.7536	2	4	6	8	10
49	0.7547	0.7558	0.7570	0.7581	0.7593	0.7604	0.7615	0.7627	0.7638	0.7649	2	4	6	8	9
50	0.7660	0.7672	0.7683	0.7694	0.7705	0.7716	0.7727	0.7738	0.7749	0.7760	2	4	6	7	9
51	0.7771	0.7782	0.7793	0.7804	0.7815	0.7826	0.7837	0.7848	0.7859	0.7869	2	4	5	7	9
52	0.7880	0.7891	0.7902	0.7912	0.7923	0.7934	0.7944	0.7955	0.7965	0.7976	2	4	5	7	9
53	0.7986	0.7997	0.8007	0.8018	0.8028	0.8039	0.8049	0.8059	0.8070	0.8080	2	3	5	7	9
54	0.8090	0.8100	0.8111	0.8121	0.8131	0.8141	0.8151	0.8161	0.8171	0.8181	2	3	5	7	8
55	0.8192	0.8202	0.8211	0.8221	0.8231	0.8241	0.8251	0.8261	0.8271	0.8281	2	3	5	7	8
56	0.8290	0.8300	0.8310	0.8320	0.8329	0.8339	0.8348	0.8358	0.8368	0.8377	2	3	5	6	8
57	0.8387	0.8396	0.8406	0.8415	0.8425	0.8434	0.8443	0.8453	0.8462	0.8471	2	3	5	6	8
58	0.8480	0.8490	0.8499	0.8508	0.8517	0.8526	0.8536	0.8545	0.8554	0.8563	2	3	5	6	8
59	0.8572	0.8581	0.8590	0.8599	0.8607	0.8616	0.8625	0.8634	0.8643	0.8652	1	3	4	6	7

© NIMI NOT TO BE REPUBLISHED

Natural Sines

°	0' 0.0°	6' 0.1°	12' 0.2°	18' 0.3°	24' 0.4°	30' 0.5°	36' 0.6°	42' 0.7°	48' 0.8°	54' 0.9°	1'	2'	3'	4'	5'
60	0.8660	0.8669	0.8678	0.8686	0.8695	0.8704	0.8712	0.8721	0.8729	0.8738	1	3	4	6	7
61	0.8746	0.8755	0.8763	0.8771	0.8780	0.8788	0.8796	0.8805	0.8813	0.8821	1	3	4	6	7
62	0.8829	0.8838	0.8846	0.8854	0.8862	0.8870	0.8878	0.8886	0.8894	0.8902	1	3	4	5	7
63	0.8910	0.8918	0.8926	0.8934	0.8942	0.8949	0.8957	0.8965	0.8973	0.8980	1	3	4	5	6
64	0.8988	0.8996	0.9003	0.9011	0.9018	0.9026	0.9033	0.9041	0.9048	0.9056	1	3	4	5	6
65	0.9063	0.9070	0.9078	0.9085	0.9092	0.9100	0.9107	0.9114	0.9121	0.9128	1	2	4	5	6
66	0.9135	0.9143	0.9150	0.9157	0.9164	0.9171	0.9178	0.9184	0.9191	0.9198	1	2	3	5	6
67	0.9205	0.9212	0.9219	0.9225	0.9232	0.9239	0.9245	0.9252	0.9259	0.9265	1	2	3	4	6
68	0.9272	0.9278	0.9285	0.9291	0.9298	0.9304	0.9311	0.9317	0.9323	0.9330	1	2	3	4	5
69	0.9336	0.9342	0.9348	0.9354	0.9361	0.9367	0.9373	0.9379	0.9385	0.9391	1	2	3	4	5
70	0.9397	0.9403	0.9409	0.9415	0.9421	0.9426	0.9432	0.9438	0.9444	0.9449	1	2	3	4	5
71	0.9455	0.9461	0.9466	0.9472	0.9478	0.9483	0.9489	0.9494	0.9500	0.9505	1	2	3	4	5
72	0.9511	0.9516	0.9521	0.9527	0.9532	0.9537	0.9542	0.9548	0.9553	0.9558	1	2	3	3	4
73	0.9563	0.9568	0.9573	0.9578	0.9583	0.9588	0.9593	0.9598	0.9603	0.9608	1	2	2	3	4
74	0.9613	0.9617	0.9622	0.9627	0.9632	0.9636	0.9641	0.9646	0.9650	0.9655	1	2	2	3	4
75	0.9659	0.9664	0.9668	0.9673	0.9677	0.9681	0.9686	0.9690	0.9694	0.9699	1	1	2	3	4
76	0.9703	0.9707	0.9711	0.9715	0.9720	0.9724	0.9728	0.9732	0.9736	0.9740	1	1	2	3	3
77	0.9744	0.9748	0.9751	0.9755	0.9759	0.9763	0.9767	0.9770	0.9774	0.9778	1	1	2	2	3
78	0.9781	0.9785	0.9789	0.9792	0.9796	0.9799	0.9803	0.9806	0.9810	0.9813	1	1	2	2	3
79	0.9816	0.9820	0.9823	0.9826	0.9829	0.9833	0.9836	0.9839	0.9842	0.9845	1	1	2	2	3
80	0.9848	0.9851	0.9854	0.9857	0.9860	0.9863	0.9866	0.9869	0.9871	0.9874	0	1	1	2	2
81	0.9877	0.9880	0.9882	0.9885	0.9888	0.9890	0.9893	0.9895	0.9898	0.9900	0	1	1	2	2
82	0.9903	0.9905	0.9907	0.9910	0.9912	0.9914	0.9917	0.9919	0.9921	0.9923	0	1	1	1	2
83	0.9925	0.9928	0.9930	0.9932	0.9934	0.9936	0.9938	0.9940	0.9942	0.9943	0	1	1	1	2
84	0.9945	0.9947	0.9949	0.9951	0.9952	0.9954	0.9956	0.9957	0.9959	0.9960	0	1	1	1	1
85	0.9962	0.9963	0.9965	0.9966	0.9968	0.9969	0.9971	0.9972	0.9973	0.9974	0	0	1	1	1
86	0.9976	0.9977	0.9978	0.9979	0.9980	0.9981	0.9982	0.9983	0.9984	0.9985	0	0	1	1	1
87	0.9986	0.9987	0.9988	0.9989	0.9990	0.9990	0.9991	0.9992	0.9993	0.9993	0	0	0	1	1
88	0.9994	0.9995	0.9995	0.9996	0.9996	0.9997	0.9997	0.9997	0.9998	0.9998	0	0	0	0	0
89	0.9998	0.9999	0.9999	0.9999	0.9999	1.0000	1.0000	1.0000	1.0000	1.0000	0	0	0	0	0
90	1.0000														

Fig 1

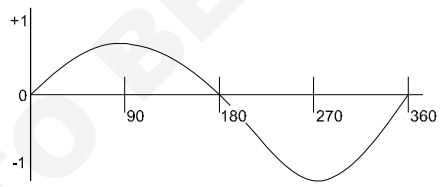

SINE CURVE

WSNME173121

Quadrant	Angle	sinA =	Examples
First	0 to 90°	sin A	sin 34°38' = 0.5683
Second	90° to 180°	sin(180° – A)	sin 145°22' = sin(180° – 145° 22') = sin 34°38' = 0.5683
Third	180° to 270°	–sin(A – 180°)	sin 214°38' = –sin(214°38' – 180°) = –sin34°38' = –0.5683
Fourth	270° to 360°	–sin(360° – A)	sin 325°22' = –sin(360° – 325°22') = – sin 34°38' = –0.5683

© NIMI NOT TO BE REPUBLISHED

Natural Cosines

Numbers in different columns to be subtracted**, not added**

°	0' 0.0°	6' 0.1°	12' 0.2°	18' 0.3°	24' 0.4°	30' 0.5°	36' 0.6°	42' 0.7°	48' 0.8°	54' 0.9°	1'	2'	3'	4'	5'
0	1.0000	1.0000	1.0000	1.0000	1.0000	1.0000	0.9999	0.9999	0.9999	0.9999	0	0	0	0	0
1	0.9998	0.9998	0.9998	0.9997	0.9997	0.9997	0.9996	0.9996	0.9995	0.9995	0	0	0	0	0
2	0.9994	0.9993	0.9993	0.9992	0.9991	0.9990	0.9990	0.9989	0.9988	0.9987	0	0	0	1	1
3	0.9986	0.9985	0.9984	0.9983	0.9982	0.9981	0.9980	0.9979	0.9978	0.9977	0	0	1	1	1
4	0.9976	0.9974	0.9973	0.9972	0.9971	0.9969	0.9968	0.9966	0.9965	0.9963	0	0	1	1	1
5	0.9962	0.9960	0.9959	0.9957	0.9956	0.9954	0.9952	0.9951	0.9949	0.9947	0	1	1	1	1
6	0.9945	0.9943	0.9942	0.9940	0.9938	0.9936	0.9934	0.9932	0.9930	0.9928	0	1	1	1	2
7	0.9925	0.9923	0.9921	0.9919	0.9917	0.9914	0.9912	0.9910	0.9907	0.9905	0	1	1	1	2
8	0.9903	0.9900	0.9898	0.9895	0.9893	0.9890	0.9888	0.9885	0.9882	0.9880	0	1	1	2	2
9	0.9877	0.9874	0.9871	0.9869	0.9866	0.9863	0.9860	0.9857	0.9854	0.9851	0	1	1	2	2
10	0.9848	0.9845	0.9842	0.9839	0.9836	0.9833	0.9829	0.9826	0.9823	0.9820	1	1	2	2	3
11	0.9816	0.9813	0.9810	0.9806	0.9803	0.9799	0.9796	0.9792	0.9789	0.9785	1	1	2	2	3
12	0.9781	0.9778	0.9774	0.9770	0.9767	0.9763	0.9759	0.9755	0.9751	0.9748	1	1	2	2	3
13	0.9744	0.9740	0.9736	0.9732	0.9728	0.9724	0.9720	0.9715	0.9711	0.9707	1	1	2	3	3
14	0.9703	0.9699	0.9694	0.9690	0.9686	0.9681	0.9677	0.9673	0.9668	0.9664	1	1	2	3	4
15	0.9659	0.9655	0.9650	0.9646	0.9641	0.9636	0.9632	0.9627	0.9622	0.9617	1	2	2	3	4
16	0.9613	0.9608	0.9603	0.9598	0.9593	0.9588	0.9583	0.9578	0.9573	0.9568	1	2	2	3	4
17	0.9563	0.9558	0.9553	0.9548	0.9542	0.9537	0.9532	0.9527	0.9521	0.9516	1	2	3	3	4
18	0.9511	0.9505	0.9500	0.9494	0.9489	0.9483	0.9478	0.9472	0.9466	0.9461	1	2	3	4	5
19	0.9455	0.9449	0.9444	0.9438	0.9432	0.9426	0.9421	0.9415	0.9409	0.9403	1	2	3	4	5
20	0.9397	0.9391	0.9385	0.9379	0.9373	0.9367	0.9361	0.9354	0.9348	0.9342	1	2	3	4	5
21	0.9336	0.9330	0.9323	0.9317	0.9311	0.9304	0.9298	0.9291	0.9285	0.9278	1	2	3	4	5
22	0.9272	0.9625	0.9259	0.9252	0.9245	0.9239	0.9232	0.9225	0.9219	0.9212	1	2	3	4	6
23	0.9205	0.9198	0.9191	0.9184	0.9178	0.9171	0.9164	0.9157	0.9150	0.9143	1	2	3	5	6
24	0.9135	0.9128	0.9121	0.9114	0.9107	0.9100	0.9092	0.9085	0.9078	0.9070	1	2	4	5	6
25	0.9063	0.9056	0.9048	0.9041	0.9033	0.9026	0.9018	0.9011	0.9003	0.8996	1	3	4	5	6
26	0.8988	0.8980	0.8973	0.8965	0.8957	0.8949	0.8942	0.8934	0.8926	0.8918	1	3	4	5	6
27	0.8910	0.8902	0.8894	0.8886	0.8878	0.8870	0.8862	0.8854	0.8846	0.8838	1	3	4	5	7
28	0.8829	0.8821	0.8813	0.8805	0.8796	0.8788	0.8780	0.8771	0.8763	0.8755	1	3	4	6	7
29	0.8746	0.8738	0.8729	0.8721	0.8712	0.8704	0.8695	0.8686	0.8678	0.8669	1	3	4	6	7
30	0.8660	0.8652	0.8643	0.8634	0.8625	0.8616	0.8607	0.8599	0.8590	0.8581	1	3	4	6	7
31	0.8572	0.8563	0.8554	0.8545	0.8536	0.8526	0.8517	0.8508	0.8499	0.8490	2	3	5	6	8
32	0.8480	0.8471	0.8462	0.8453	0.8443	0.8434	0.8425	0.8415	0.8406	0.8396	2	3	5	6	8
33	0.8387	0.8377	0.8368	0.8358	0.8348	0.8339	0.8329	0.8320	0.8310	0.8300	2	3	5	6	8
34	0.8290	0.8281	0.8271	0.8261	0.8251	0.8241	0.8231	0.8221	0.8211	0.8202	2	3	5	7	8
35	0.8192	0.8181	0.8171	0.8161	0.8151	0.8141	0.8131	0.8121	0.8111	0.8100	2	3	5	7	8
36	0.8090	0.8080	0.8070	0.8059	0.8049	0.8039	0.8028	0.8018	0.8007	0.7997	2	3	5	7	9
37	0.7986	0.7976	0.7965	0.7955	0.7944	0.7934	0.7923	0.7912	0.7902	0.7891	2	4	5	7	9
38	0.7880	0.7869	0.7859	0.7848	0.7837	0.7826	0.7815	0.7804	0.7793	0.7782	2	4	5	7	9
39	0.7771	0.7760	0.7749	0.7738	0.7727	0.7716	0.7705	0.7694	0.7683	0.7672	2	4	6	7	9
40	0.7660	0.7649	0.7638	0.7627	0.7615	0.7604	0.7593	0.7581	0.7570	0.7559	2	4	6	8	9
41	0.7547	0.7536	0.7524	0.7513	0.7501	0.7490	0.7478	0.7466	0.7455	0.7443	2	4	6	8	10
42	0.7431	0.7420	0.7408	0.7396	0.7385	0.7373	0.7361	0.7349	0.7337	0.7325	2	4	6	8	10
43	0.7314	0.7302	0.7290	0.7278	0.7266	0.7254	0.7242	0.7230	0.7218	0.7206	2	4	6	8	10
44	0.7193	0.7181	0.7169	0.7157	0.7145	0.7133	0.7120	0.7108	0.7096	0.7083	2	4	6	8	10
45	0.7071	0.7059	0.7046	0,7034	0.7022	0.7009	0.6997	0.6984	0.6972	0.6959	2	4	6	8	10
46	0.6947	0.6934	0.6921	0.6909	0.6896	0.6884	0.6871	0.6858	0.6845	0.6833	2	4	6	8	11
47	0.6820	0.6807	0.6794	0.6782	0.6769	0.6756	0.6743	0.6730	0.6717	0.6704	2	4	6	9	11
48	0.6691	0.6678	0.6665	0.6652	0.6639	0.6626	0.6613	0.6600	0.6587	0.6574	2	4	7	9	11
49	0.6561	0.6547	0.6534	0.6521	0.6508	0.6494	0.6481	0.6468	0.6455	0.6441	2	4	7	9	11
50	0.6428	0.6414	0.6401	0.6388	0.6374	0.6361	0.6347	0.6334	0.6320	0.6307	2	4	7	9	11
51	0.6293	0.6280	0.6266	0.6252	0.6239	0.6255	0.6211	0.6198	0.6184	0.6170	2	5	7	9	11
52	0.6157	0.6143	0.6129	0.6115	0.6101	0.6088	0.6404	0.6060	0.6046	0.6032	2	5	7	9	12
53	0.6018	0.6004	0.5990	0.5976	0.5962	0.5948	0.5934	0.5920	0.5906	0.5892	2	5	7	9	12
54	0.5878	0.5864	0.5850	0.5835	0.5821	0.5807	0.5793	0.5779	0.5764	0.5750	2	5	7	9	12
55	0.5736	0.5721	0.5707	0.5693	0.5678	0.5664	0.5650	0.5635	0.5621	0.5606	2	5	7	10	12
56	0.5592	0.5577	0.5563	0.5548	0.5534	0.5519	0.5505	0.5490	0.5476	0.5461	2	5	7	10	12
57	0.5446	0.5432	0.5417	0.5402	0.5388	0.5373	0.5358	0.5344	0.5329	0.5314	2	5	7	10	12
58	0.5299	0.5284	0.5270	0.5255	0.5240	0.5225	0.5210	0.5195	0.5180	0.5165	2	5	7	10	12
59	0.5150	0.5135	0.5120	0.5105	0.5090	0.5075	0.5060	0.5045	0.5030	0.5015	3	5	8	10	13

© NIMI NOT TO BE REPUBLISHED

Natural Cosines

Numbers in different columns to be subtracted**, not added**

°	0' 0.0°	6' 0.1°	12' 0.2°	18' 0.3°	24' 0.4°	30' 0.5°	36' 0.6°	42' 0.7°	48' 0.8°	54' 0.9°	1'	2'	3'	4'	5'
60	0.5000	0.4985	0.4970	0.4955	0.4939	0.4924	0.4909	0.4894	0.4879	0.4863	3	5	8	10	13
61	0.4848	0.4833	0.4818	0.4802	0.4787	0.4772	0.4756	0.4741	0.4726	0.4710	3	5	8	10	13
62	0.4695	0.4679	0.4664	0.4648	0.4633	0.4617	0.4602	0.4586	0.4571	0.4555	3	5	8	10	13
63	0.4540	0.4524	0.4509	0.4493	0.4478	0.4462	0.4446	0.4431	0.4415	0.4399	3	5	8	10	13
64	0.4384	0.4368	0.4352	0.4337	0.4321	0.4305	0.4289	0.4274	0.4258	0.4242	3	5	8	11	13
65	0.4226	0.4210	0.4195	0.4179	0.4163	0.4147	0.4131	0.4115	0.4099	0.4083	3	5	8	11	13
66	0.4067	0.4051	0.4035	0.4019	0.4003	0.3987	0.3971	0.3955	0.3939	0.3923	3	5	8	11	13
67	0.3907	0.3891	0.3875	0.3859	0.3843	0.3827	0.3811	0.3795	0.3778	0.3762	3	5	8	11	13
68	0.3746	0.3730	0.3714	0.3697	0.3681	0.3665	0.3649	0.3633	0.3616	0.3600	3	5	8	11	14
69	0.3584	0.3567	0.3551	0.3535	0.3518	0.3502	0.3486	0.3469	0.3453	0.3437	3	5	8	11	14
70	0.3420	0.3404	0.3387	0.3371	0.3355	0.3338	0.3322	0.3305	0.3289	0.3272	3	5	8	11	14
71	0.3256	0.3239	0.3223	0.3206	0.3190	0.3173	0.3156	0.3140	0.3123	0.3107	3	6	8	11	14
72	0.3090	0.3074	0.3057	0.3040	0.3024	0.3007	0.2990	0.2974	0.2957	0.2940	3	6	8	11	14
73	0.2924	0.2907	0.2890	0.2874	0.2857	0.2840	0.2823	0.2807	0.2790	0.2773	3	6	8	11	14
74	0.2756	0.2740	0.2723	0.2706	0.2689	0.2672	0.2656	0.2639	0.2622	0.2605	3	6	8	11	14
75	0.2588	0.2571	0.2554	0.2538	0.2521	0.2504	0.2487	0.2470	0.2453	0.2436	3	6	8	11	14
76	0.2419	0.2402	0.2385	0.2368	0.2351	0.2334	0.2317	0.2300	0.2284	0.2267	3	6	8	11	14
77	0.2250	0.2233	0.2215	0.2198	0.2181	0.2164	0.2147	0.2130	0.2113	0.2096	3	6	9	11	14
78	0.2079	0.2062	0.2045	0.2028	0.2011	0.1994	0.1977	0.1959	0.1942	0.1925	3	6	9	11	14
79	0.1908	0.1891	0.1874	0.1857	0.1840	0.1822	0.1805	0.1788	0.1771	0.1754	3	6	9	11	14
80	0.1736	0.1719	0.1702	0.1685	0.1668	0.1650	0.1633	0.1616	0.1599	0.1582	3	6	9	11	14
81	0.1564	0.1547	0.1530	0.1513	0.1495	0.1478	0.1461	0.1444	0.1426	0.1409	3	6	9	11	14
82	0.1392	0.1374	0.1357	0.1340	0.1323	0.1305	0.1288	0.1271	0.1253	0.1236	3	6	9	12	14
83	0.1219	0.1201	0.1184	0.1167	0.1149	0.1132	0.1115	0.1097	0.1080	0.1063	3	6	9	12	14
84	0.1045	0.1028	0.1011	0.0993	0.0976	0.0958	0.0941	0.0924	0.0906	0.0889	3	6	9	12	14
85	0.0872	0.0854	0.0837	0.0819	0.0802	0.0785	0.0767	0.0750	0.0732	0.0715	3	6	9	12	14
86	0.0698	0.0680	0.0663	0.0645	0.0628	0.0610	0.0593	0.0576	0.0558	0.0541	3	6	9	12	15
87	0.0523	0.0506	0.0488	0.0471	0.0454	0.0436	0.0419	0.0401	0.0384	0.0366	3	6	9	12	15
88	0.0349	0.0332	0.0314	0.0297	0.0279	0.0262	0.0244	0.0227	0.0209	0.0192	3	6	9	12	15
89	0.0175	0.0157	0.0140	0.0122	0.0105	0.0087	0.0070	0.0052	0.0035	0.0017	3	6	9	12	15
90	0.0000														

Fig 2

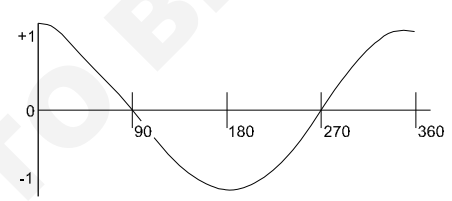

COSINE CURVE

WSNME173122

Quadrant	Angle	cos A =	Examples
First	0 to 90°	cos A	cos 33°26' = 0.8345
Second	90° to 180°	–cos(180° – A)	sin 146°34' = –cos(180° – 146o 34') = –cos 33o26' = –0.8345
Third	180° to 270°	cos(A – 180°)	cos 213°26' = –cos(213°26' – 180°) = –cos 33°26' = –0.8345
Fourth	270° to 360°	cos(360° – A)	cos 326°34' = cos(360° – 326°34') = cos 33°26' = 0.8345

NOT TO BE REPUBLISHED ©

Natural Tangents

°	0' 0.0°	6' 0.1°	12' 0.2°	18' 0.3°	24' 0.4°	30' 0.5°	36' 0.6°	42' 0.7°	48' 0.8°	54' 0.9°	1'	2'	3'	4'	5'
0	0.0000	0.0017	0.0035	0.0052	0.0070	0.0087	0.0105	0.0122	0.0140	0.0157	3	6	9	12	15
1	0.0175	0.0192	0.0209	0.0227	0.0244	0.0262	0.0279	0.0297	0.0314	0.0332	3	6	9	12	15
2	0.0349	0.0367	0.0384	0.0402	0.0419	0.0437	0.0454	0.0472	0.0489	0.0507	3	6	9	12	15
3	0.0524	0.0542	0.0559	0.0577	0.0594	0.0612	0.0629	0.0647	0.0664	0.0682	3	6	9	12	15
4	0.0699	0.0717	0.0734	0.0752	0.0769	0.0787	0.0805	0.0822	0.0840	0.0857	3	6	9	12	15
5	0.0875	0.0892	0.0910	0.0928	0.0945	0.0963	0.0981	0.0998	0.1016	0.1033	3	6	9	12	15
6	0.1051	0.1069	0.1086	0.1104	0.1122	0.1139	0.1157	0.1175	0.1192	0.1210	3	6	9	12	15
7	0.1228	0.1246	0.1263	0.1281	0.1299	0.1317	0.1334	0.1352	0.1370	0.1388	3	6	9	12	15
8	0.1405	0.1423	0.1441	0.1459	0.1477	0.1495	0.1512	0.1530	0.1548	0.1566	3	6	9	12	15
9	0.1584	0.1602	0.1620	0.1638	0.1655	0.1673	0.1691	0.1709	0.1727	0.1745	3	6	9	12	15
10	0.1763	0.1781	0.1799	0.1817	0.1835	0.1853	0.1871	0.1890	0.1908	0.1926	3	6	9	12	15
11	0.1944	0.1962	0.1980	0.1998	0.2016	0.2035	0.2053	0.2071	0.2089	0.2107	3	6	9	12	15
12	0.2126	0.2144	0.2162	0.2180	0.2199	0.2217	0.2235	0.2254	0.2272	0.2290	3	6	9	12	15
13	0.2309	0.2327	0.2345	0.2364	0.2382	0.2401	0.2419	0.2438	0.2456	0.2475	3	6	9	12	15
14	0.2493	0.2512	0.2530	0.2549	0.2568	0.2586	0.2605	0.2623	0.2642	0.2661	3	6	9	12	16
15	0.2679	0.2698	0.2717	0.2736	0.2754	0.2773	0.2792	0.2811	0.2830	0.2849	3	6	9	13	16
16	0.2867	0.2886	0.2905	0.2924	0.2943	0.2962	0.2981	0.3000	0.3019	0.3038	3	6	9	13	16
17	0.3057	0.3076	0.3096	0.3115	0.3134	0.3153	0.3172	0.3191	0.3211	0.3230	3	6	10	13	16
18	0.3249	0.3269	0.3288	0.3307	0.3327	0.3346	0.3365	0.3385	0.3404	0.3424	3	6	10	13	16
19	0.3443	0.3463	0.3482	0.3502	0.3522	0.3541	0.3561	0.3581	0.3600	0.3620	3	7	10	13	16
20	0.3640	0.3659	0.3679	0.3699	0.3719	0.3739	0.3759	0.3779	0.3799	0.3819	3	7	10	13	17
21	0.3839	0.3859	0.3879	0.3899	0.3919	0.3939	0.3959	0.3979	0.4000	0.4020	3	7	10	13	17
22	0.4040	0.4061	0.4081	0.4101	0.4122	0.4142	0.4163	0.4183	0.4204	0.4224	3	7	10	14	17
23	0.4245	0.4265	0.4286	0.4307	0.4327	0.4348	0.4369	0.4390	0.4411	0.4431	3	7	10	14	17
24	0.4452	0.4473	0.4494	0.4515	0.4536	0.4557	0.4578	0.4599	0.4621	0.4642	4	7	11	14	18
25	0.4663	0.4684	0.4706	0.4727	0.4748	0.4770	0.4791	0.4813	0.4834	0.4856	4	7	11	14	18
26	0.4877	0.4899	0.4921	0.4942	0.4964	0.4986	0.5008	0.5029	0.5051	0.5073	4	7	11	15	18
27	0.5095	0.5117	0.5139	0.5161	0.5184	0.5206	0.5228	0.5250	0.5272	0.5295	4	7	11	15	18
28	0.5317	0.5340	0.5362	0.5384	0.5407	0.5430	0.5452	0.5475	0.5498	0.5520	4	8	11	15	19
29	0.5543	0.5566	0.5589	0.5612	0.5635	0.5658	0.5681	0.5704	0.5727	0.5750	4	8	12	15	19
30	0.5774	0.5797	0.5820	0.5844	0.5867	0.5890	0.5914	0.5938	0.5961	0.5985	4	8	12	16	20
31	0.6009	0.6032	0.6056	0.6080	0.6104	0.6128	0.6152	0.6176	0.6200	0.6224	4	8	12	16	20
32	0.6249	0.6273	0.6297	0.6322	0.6346	0.6371	0.6395	0.6420	0.6445	0.6469	4	8	12	16	20
33	0.6494	0.6519	0.6544	0.6569	0.6594	0.6619	0.6644	0.6669	0.6694	0.6720	4	8	13	17	21
34	0.6745	0.6771	0.6796	0.6822	0.6847	0.6873	0.6899	0.6924	0.6950	0.6976	4	9	13	17	21
35	0.7002	0.7028	0.7054	0.7080	0.7107	0.7133	0.7159	0.7186	0.7212	0.7239	4	9	13	17	22
36	0.7265	0.7292	0.7319	0.7346	0.7373	0.7400	0.7427	0.7454	0.7481	0.7508	5	9	14	18	23
37	0.7536	0.7563	0.7590	0.7618	0.7646	0.7673	0.7701	0.7729	0.7757	0.7785	5	9	14	18	23
38	0.7813	0.7841	0.7869	0.7898	0.7926	0.7954	0.7983	0.8012	0.8040	0.8069	5	9	14	19	24
39	0.8098	0.8127	0.8156	0.8185	0.8214	0.8243	0.8273	0.8302	0.8332	0.8361	5	10	15	20	24
40	0.8391	0.8421	0.8451	0.8481	0.8511	0.8541	0.8571	0.8601	0.8632	0.8662	5	10	15	20	25
41	0.8693	0.8724	0.8754	0.8785	0.8816	0.8847	0.8878	0.8910	0.8941	0.8972	5	10	16	21	26
42	0.9004	0.9036	0.9067	0.9099	0.9131	0.9163	0.9195	0.9228	0.9260	0.9293	5	11	16	21	27
43	0.9325	0.9358	0.9391	0.9424	0.9457	0.9490	0.9523	0.9556	0.9590	0.9623	6	11	17	22	28
44	0.9657	0.9691	0.9725	0.9759	0.9793	0.9827	0.9861	0.9896	0.9930	0.9965	6	11	17	23	28
45	1.0000	1.0035	1.0070	1.0105	1.0141	1.0176	1.0212	1.0247	1.0283	1.0319	6	12	18	24	30
46	1.0355	1.0392	1.0428	1.0464	1.0501	1.0538	1.0575	1.0612	1.0649	1.0686	6	12	18	25	31
47	1.0724	1.0761	1.0799	1.0837	1.0875	1.0913	1.0951	1.0990	1.1028	1.1067	6	13	19	25	32
48	1.1106	1.1145	1.1184	1.1224	1.1263	1.1303	1.1343	1.1383	1.1423	1.1463	7	13	20	27	33
49	1.1504	1.1544	1.1585	1.1626	1.1667	1.1708	1.1750	1.1792	1.1833	1.1875	7	14	21	28	34
50	1.1918	1.1960	1.2002	1.2045	1.2088	1.2131	1.2174	1.2218	1.2261	1.2305	7	14	22	29	36
51	1.2349	1.2393	1.2437	1.2482	1.2527	1.2572	1.2617	1.2662	1.2708	1.2753	8	15	23	30	38
52	1.2799	1.2846	1.2892	1.2938	1.2985	1.3032	1.3079	1.3127	1.3175	1.3222	8	16	24	31	39
53	1.3270	1.3319	1.3367	1.3416	1.3465	1.3514	1.3564	1.3613	1.3663	1.3713	8	16	25	33	41
54	1.3764	1.3814	1.3865	1.3916	1.3968	1.4019	1.4071	1.4124	1.4176	1.4229	9	17	26	34	43
55	1.4281	1.4335	1.4388	1.4442	1.4496	1.4550	1.4605	1.4659	1.4715	1.4770	9	18	27	36	45
56	1.4826	1.4882	1.4938	1.4994	1.5051	1.5108	1.5166	1.5224	1.5282	1.5340	10	19	29	38	48
57	1.5399	1.5458	1.5517	1.5577	1.5637	1.5697	1.5757	1.5818	1.5880	1.5941	10	20	30	40	50
58	1.6003	1.6066	1.6128	1.6191	1.6255	1.6319	1.6383	1.6447	1.6512	1.6577	11	21	32	43	53
59	1.6643	1.6709	1.6775	1.6842	1.6909	1.6977	1.7045	1.7113	1.7182	1.7251	11	23	34	45	56

© NIMI NOT TO BE REPUBLISHED

Natural Tangents

°	0' 0.0°	6' 0.1°	12' 0.2°	18' 0.3°	24' 0.4°	30' 0.5°	36' 0.6°	42' 0.7°	48' 0.8°	54' 0.9°	1'	2'	3'	4'	5'
60	1.7321	1.7391	1.7461	1.7532	1.7603	1.7675	1.7747	1.7820	1.7893	1.7966	12	24	36	48	60
61	1.8040	1.8115	1.8190	1.8265	1.8341	1.8418	1.8495	1.8572	1.8650	1.8728	13	26	38	51	64
62	1.8807	1.8887	1.8967	1.9047	1.9128	1.9210	1.9292	1.9375	1.9458	1.9542	14	27	41	55	68
63	1.9626	1.9711	1.9797	1.9883	1.9970	2.0057	2.0145	2.0233	2.0323	2.0413	15	29	44	58	73
64	2.0503	2.0594	2.0686	2.0778	2.0872	2.0965	2.1060	2.1155	2.1251	2.1348	16	31	47	63	78
65	2.1445	2.1543	2.1642	2.1742	2.1842	2.1943	2.2045	2.2148	2.2251	2.2355	17	34	51	68	85
66	2.2460	2.2566	2.2673	2.2781	2.2889	2.2998	2.3109	2.3220	2.3332	2.3445	18	37	55	73	92
67	2.3559	2.3673	2.3789	2.3906	2.4023	2.4142	2.4262	2.4383	2.4504	2.4627	20	40	60	79	99
68	2.4751	2.4876	2.5002	2.5129	2.5257	2.5386	2.5517	2.5649	2.5782	2.5916	22	43	65	87	108
69	2.6051	2.6187	2.6325	2.6464	2.6605	2.6746	2.6889	2.7034	2.7179	2.7326	24	47	71	95	119
70	2.7475	2.7625	2.7776	2.7929	2.8083	2.8239	2.8397	2.8556	2.8716	2.8878	26	52	78	104	131
71	2.9042	2.9208	2.9375	2.9544	2.9714	2.9887	3.0061	3.0237	3.0415	3.0595	29	58	87	116	145
72	3.0777	3.0961	3.1146	3.1334	3.1524	3.1716	3.1910	3.2106	3.2305	3.2506	32	64	96	129	161
73	3.2709	3.2914	3.3122	3.3332	3.3544	3.3759	3.3977	3.4197	3.4420	3.4646	36	72	108	144	180
74	3.4874	3.5105	3.5339	3.5576	3.5816	3.6059	3.6305	3.6554	3.6806	3.7062	41	81	122	163	204
75	3.7321	3.7583	3.7848	3.8118	3.8391	3.8667	3.8947	3.9232	3.9520	3.9812	46	93	139	186	232
76	4.0108	4.0408	4.0713	4.1022	4.1335	4.1653	4.1976	4.2303	4.2635	4.2972	53	107	160	213	267
77	4.3315	4.3662	4.4015	4.4374	4.4737	4.5107	4.5483	4.5864	4.6252	4.6646					
78	4.7046	4.7453	4.7867	4.8288	4.8716	4.9152	4.9594	5.0045	5.0504	5.0970					
79	5.1446	5.1929	5.2422	5.2924	5.3435	5.3955	5.4486	5.5026	5.5578	5.6140					
80	5.6713	5.7297	5.7894	5.8502	5.9124	5.9758	6.0405	6.1066	6.1742	6.2432					
81	6.3138	6.3859	6.4596	6.5350	6.6122	6.6912	6.7720	6.8548	6.9395	7.0264					
82	7.1154	7.2066	7.3002	6.3962	7.4947	7.5958	7.6996	7.8062	7.9158	8.0285					
83	8.1443	8.2636	8.3863	8.5126	8.6427	8.7769	8.9152	9.0579	9.2052	9.3572					
84	9.5144	9.677	9.845	10.02	10.20	10.39	10.58	10.78	10.99	11.20					
85	11.43	11.66	11.91	12.16	12.43	12.71	13.00	13.30	13.62	13.95					
86	14.30	14.67	15.06	15.46	15.89	16.35	16.83	17.34	17.89	18.46					
87	19.08	19.74	20.45	21.20	22.02	22.90	23.86	24.90	26.03	27.27					
88	28.64	30.14	31.82	33.69	35.80	38.19	40.92	44.07	47.74	52.08					
89	57.29	63.66	71.62	81.85	95.49	114.6	143.2	191.0	286.5	573.0					
90	×														

DIFFERENCES UNTRUSTWORTHY HERE

Fig 3

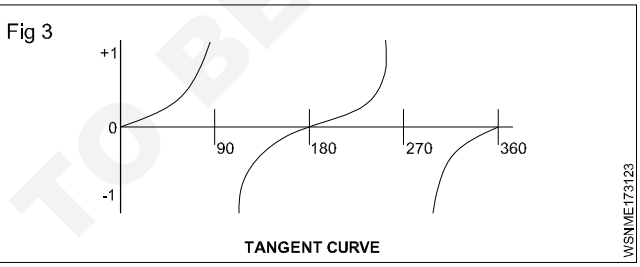

TANGENT CURVE

Quadrant	Angle	tan A =	Examples
First	0 to 90°	tan A	tan 56°17' = 1.4986
Second	90° to 180°	–tan(180° – A)	tan 123°43' = –tan(180° – 123° 43') = –tan 56°17' = –1.4986
Third	180° to 270°	tan(A – 180°)	tan 236°17' = tan(236°17' – 180°) = tan 56°17' = 1.4986
Fourth	270° to 360°	–tan(360° – A)	tan 303°43' = –tan(360° – 303°43') = – tan 56°17' = –1.4986

© NIMI NOT TO BE REPUBLISHED